Determina el área con bloques

Nombre:

Encuentra el área de cada sección sombreada. Cada bloque tiene 1 unidad cuadrada (u^2)

1)

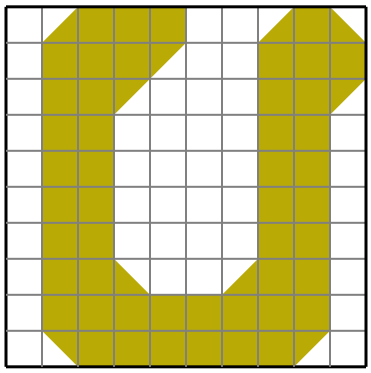

2)

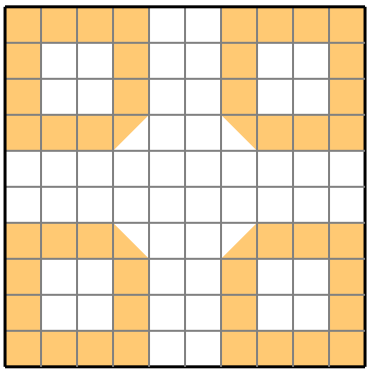

3)

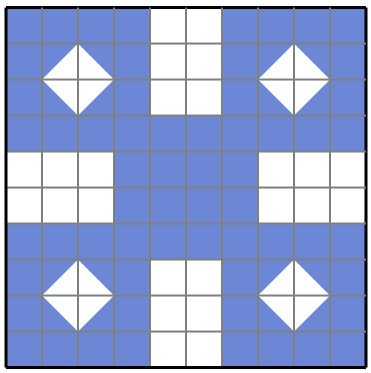

4)

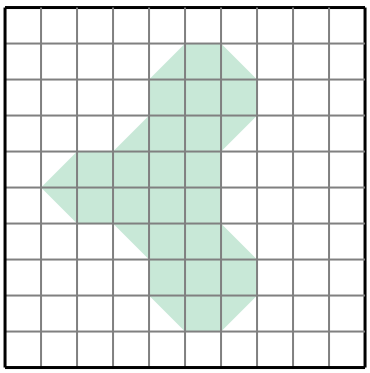

5)

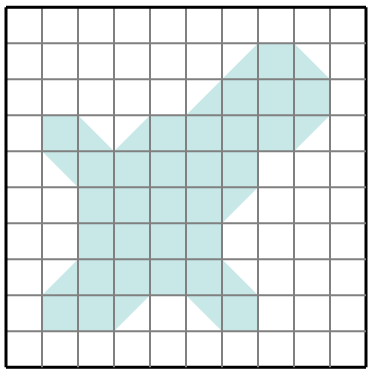

6)

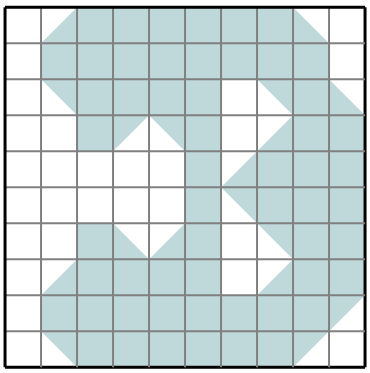

7)

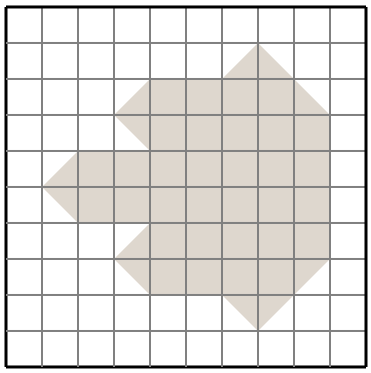

8)

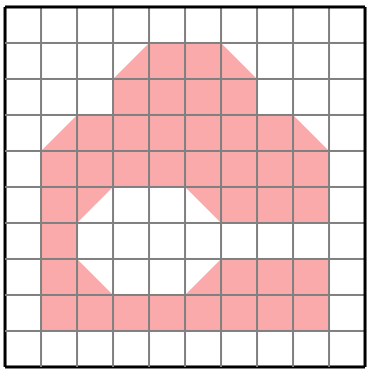

Respuestas

1. _____
2. _____
3. _____
4. _____
5. _____
6. _____
7. _____
8. _____

1-8	88	75	63	50	38	25	13	0

Nombre: **Clave De Respuestas**

Encuentra el área de cada sección sombreada. Cada bloque tiene 1 unidad cuadrada (u^2)

1)

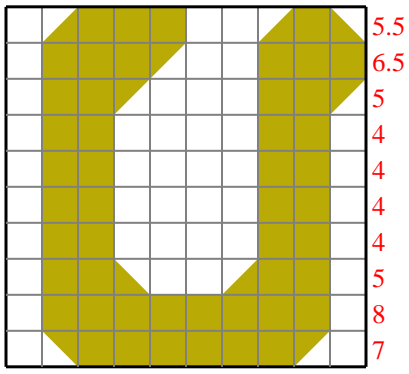

5.5
6.5
5
4
4
4
4
5
8
7

2)

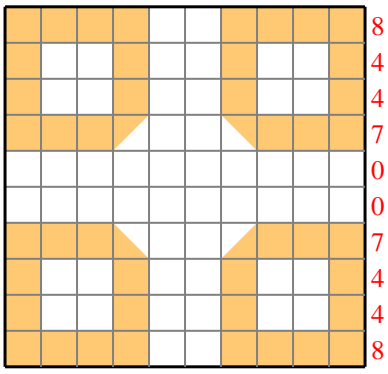

8
4
4
7
0
0
7
4
4
8

3)

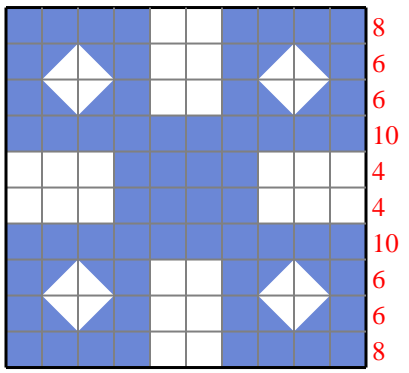

8
6
6
10
4
4
10
6
6
8

4)

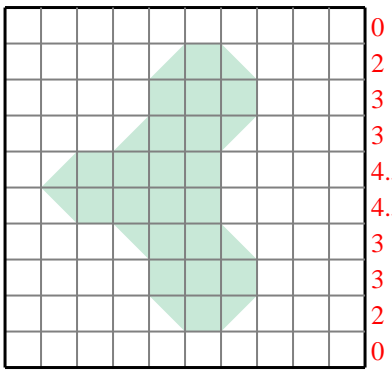

0
2
3
3
4.5
4.5
3
3
2
0

5)

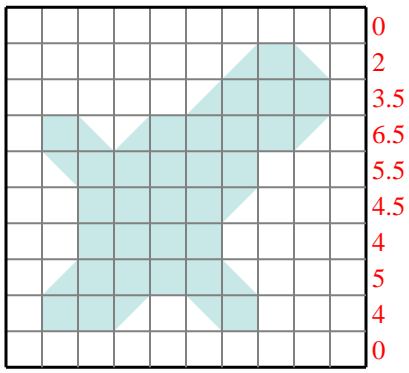

0
2
3.5
6.5
5.5
4.5
4
5
4
0

6)

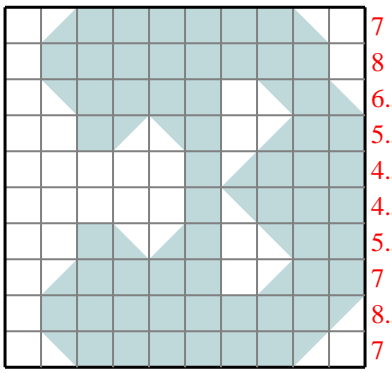

7
8
6.5
5.5
4.5
4.5
5.5
7
8.5
7

7)

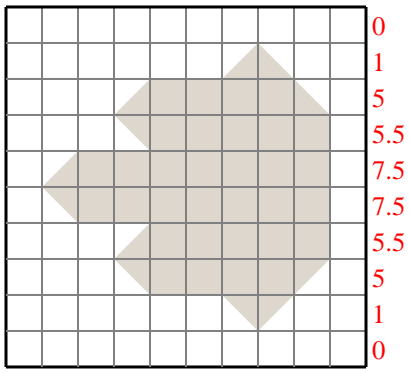

0
1
5
5.5
7.5
7.5
5.5
5
1
0

8)

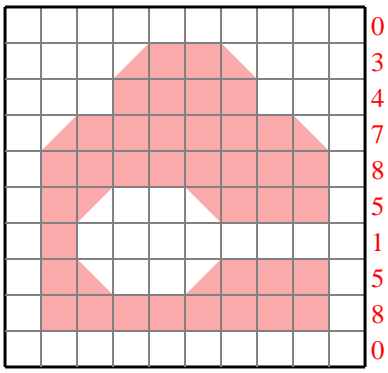

0
3
4
7
8
5
1
5
8
0

Respuestas

1. **53 u^2**
2. **46 u^2**
3. **68 u^2**
4. **25 u^2**
5. **35 u^2**
6. **64 u^2**
7. **38 u^2**
8. **41 u^2**

1-8	88	75	63	50	38	25	13	0