Dividiendo con una recta numérica Nombre:

Usa la recta numérica para resolver cada problema. El primero ya está marcado como ejemplo.

1)

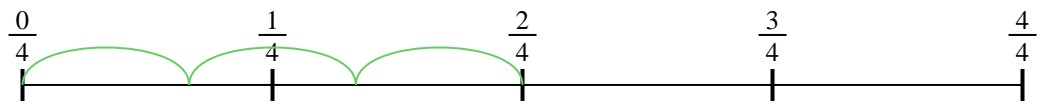

$^{2}/_{4} \div 3$

2)

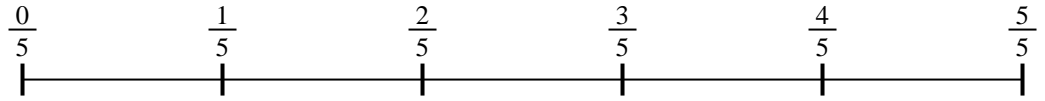

$^{4}/_{5} \div 3$

3)

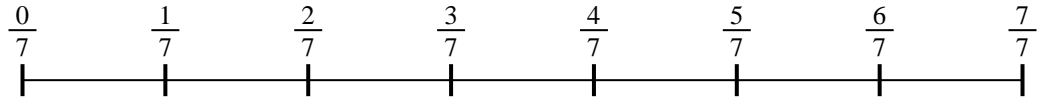

$^{5}/_{7} \div 4$

4)

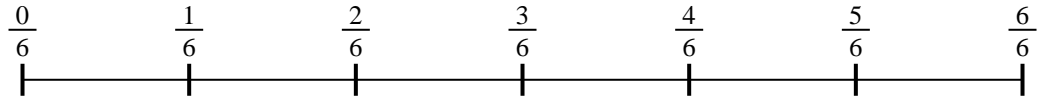

$^{3}/_{6} \div 6$

5)

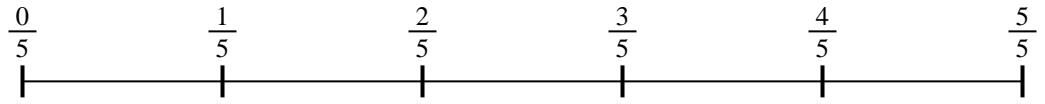

$^{4}/_{5} \div 5$

6)

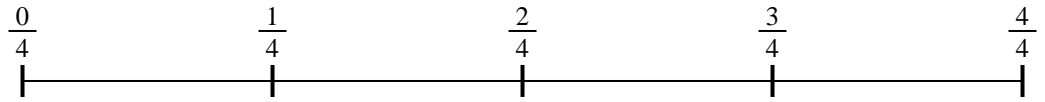

$^{3}/_{4} \div 5$

7)

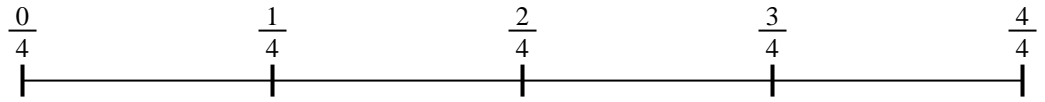

$^{3}/_{4} \div 2$

8)

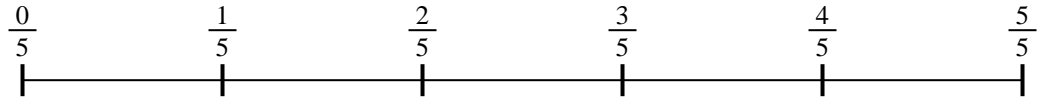

$^{4}/_{5} \div 4$

9)

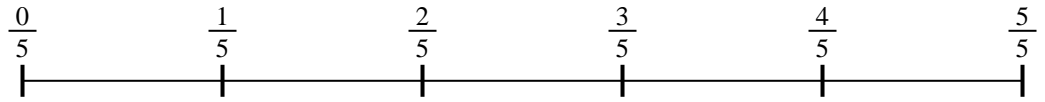

$^{3}/_{5} \div 4$

Respuestas

1. _____
2. _____
3. _____
4. _____
5. _____
6. _____
7. _____
8. _____
9. _____

1-9	89	78	67	56	44	33	22	11	0

Usa la recta numérica para resolver cada problema. El primero ya está marcado como ejemplo.

1)

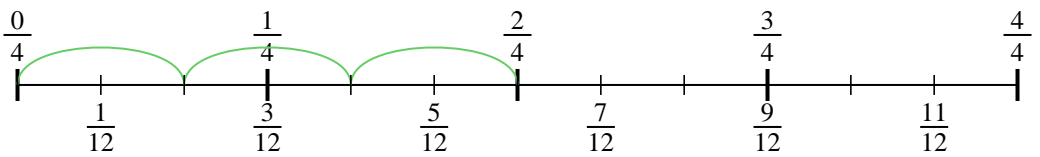

$\frac{2}{4} \div 3$

2)

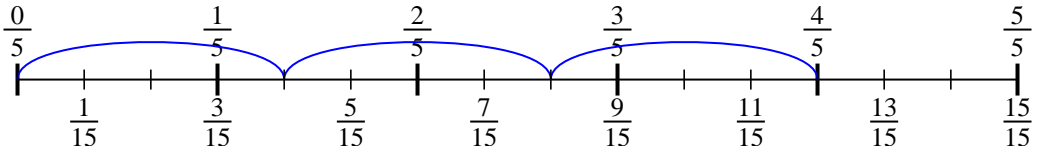

$\frac{4}{5} \div 3$

3)

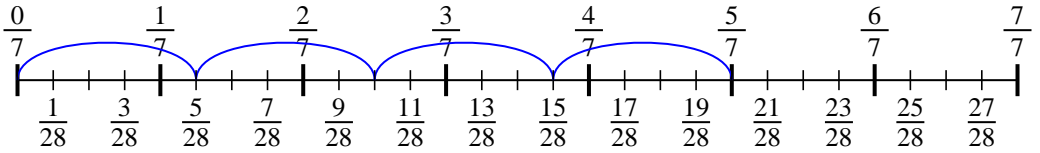

$\frac{5}{7} \div 4$

4)

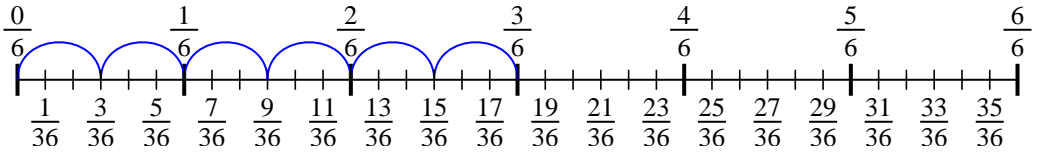

$\frac{3}{6} \div 6$

5)

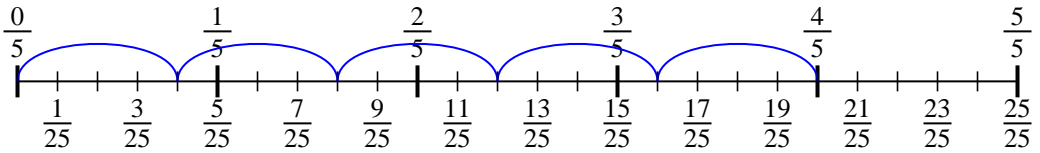

$\frac{4}{5} \div 5$

6)

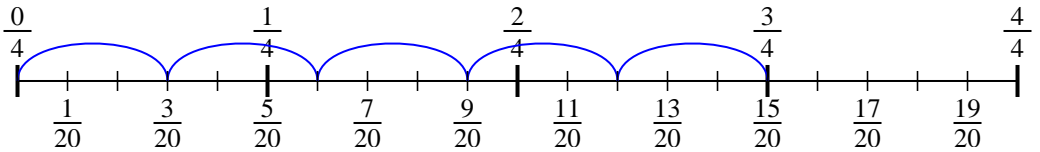

$\frac{3}{4} \div 5$

7)

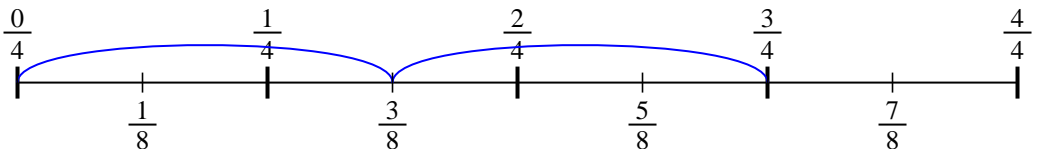

$\frac{3}{4} \div 2$

8)

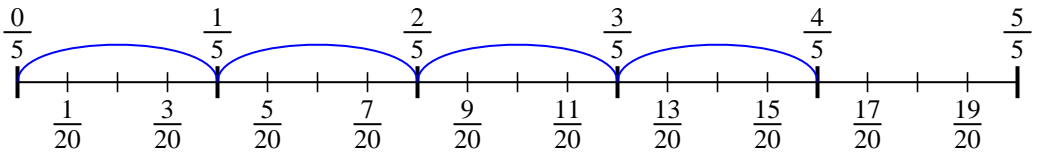

$\frac{4}{5} \div 4$

9)

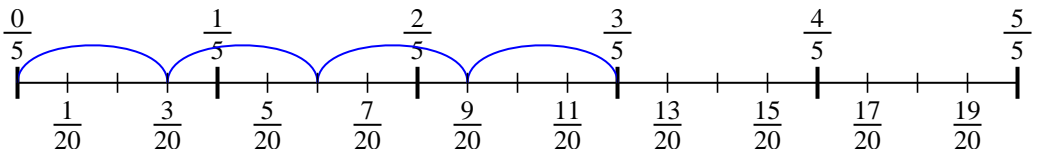

$\frac{3}{5} \div 4$

Respuestas

1. $\frac{2}{12}$
2. $\frac{4}{15}$
3. $\frac{5}{28}$
4. $\frac{3}{36}$
5. $\frac{4}{25}$
6. $\frac{3}{20}$
7. $\frac{3}{8}$
8. $\frac{4}{20}$
9. $\frac{3}{20}$

1-9	89	78	67	56	44	33	22	11	0

Dividiendo con una recta numérica Nombre:

Usa la recta numérica para resolver cada problema. El primero ya está marcado como ejemplo.

$^{3}/_{20}$	$^{3}/_{20}$	$^{3}/_{36}$	$^{4}/_{15}$
$^{4}/_{20}$	$^{3}/_{8}$	$^{2}/_{12}$	$^{4}/_{25}$
$^{5}/_{28}$			

1)

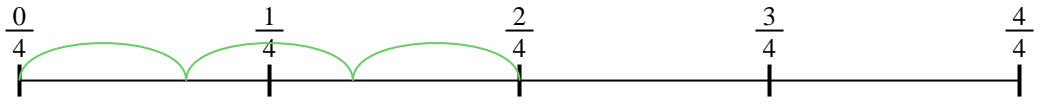

$^{2}/_{4} \div 3$

2)

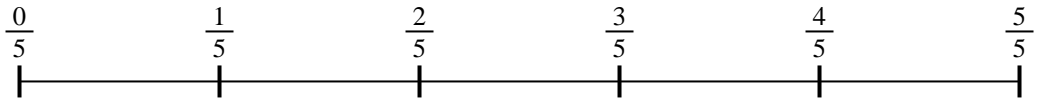

$^{4}/_{5} \div 3$

3)

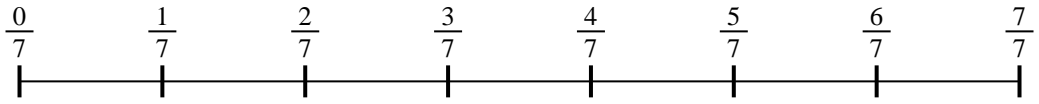

$^{5}/_{7} \div 4$

4)

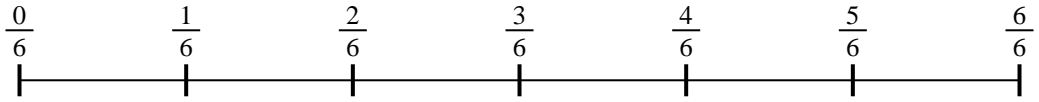

$^{3}/_{6} \div 6$

5)

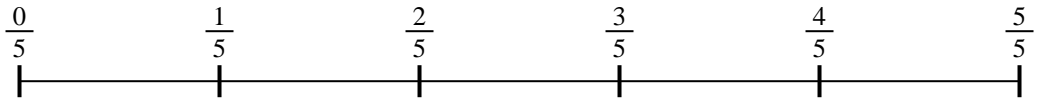

$^{4}/_{5} \div 5$

6)

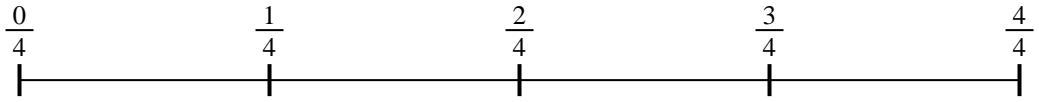

$^{3}/_{4} \div 5$

7)

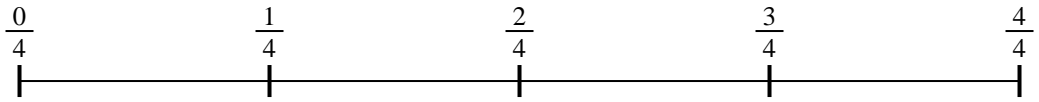

$^{3}/_{4} \div 2$

8)

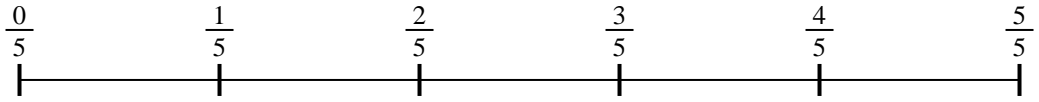

$^{4}/_{5} \div 4$

9)

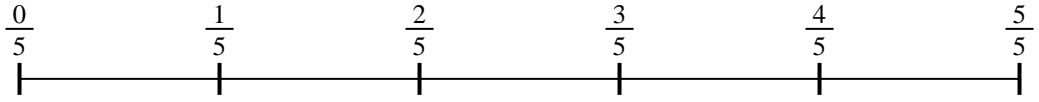

$^{3}/_{5} \div 4$

Respuestas

1. _____
2. _____
3. _____
4. _____
5. _____
6. _____
7. _____
8. _____
9. _____

1-9	89	78	67	56	44	33	22	11	0