Dividiendo con una recta numérica Nombre:

Usa la recta numérica para resolver cada problema. El primero ya está marcado como ejemplo.

1)

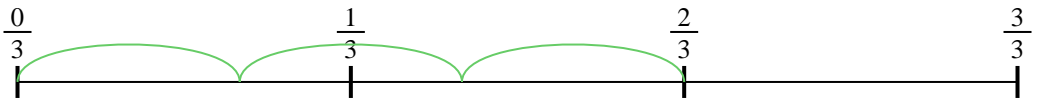

$\frac{2}{3} \div 3$

2)

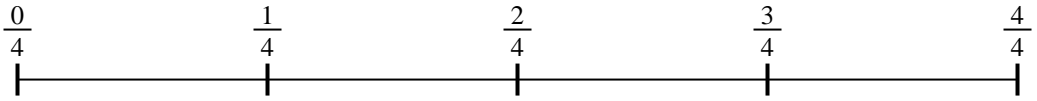

$\frac{3}{4} \div 2$

3)

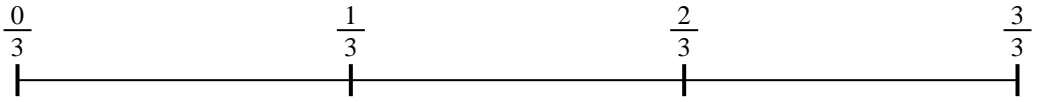

$\frac{2}{3} \div 5$

4)

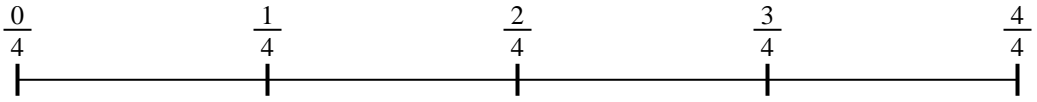

$\frac{3}{4} \div 6$

5)

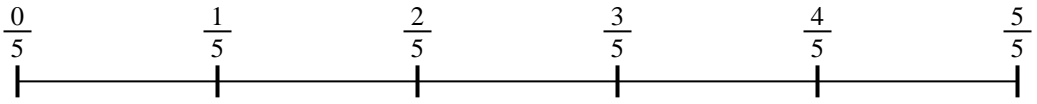

$\frac{4}{5} \div 3$

6)

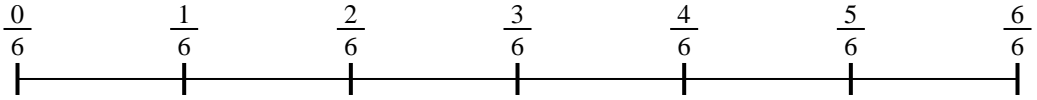

$\frac{4}{6} \div 2$

7)

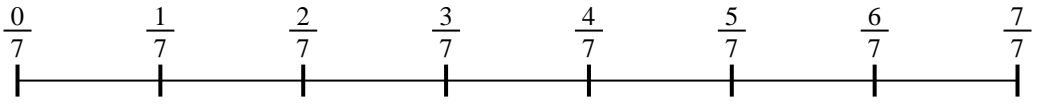

$\frac{3}{7} \div 4$

8)

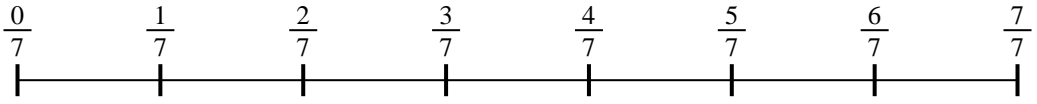

$\frac{6}{7} \div 3$

9)

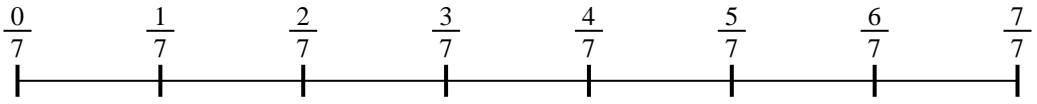

$\frac{3}{7} \div 5$

Respuestas

1. _____
2. _____
3. _____
4. _____
5. _____
6. _____
7. _____
8. _____
9. _____

1-9	89	78	67	56	44	33	22	11	0

Dividiendo con una recta numérica

Nombre: **Clave De Respuestas**

Usa la recta numérica para resolver cada problema. El primero ya está marcado como ejemplo.

1)

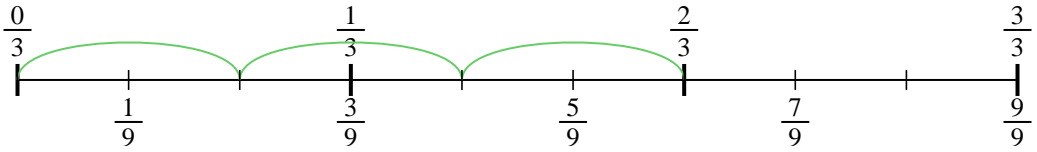

$\frac{2}{3} \div 3$

2)

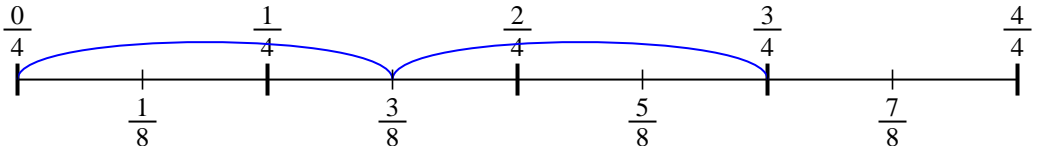

$\frac{3}{4} \div 2$

3)

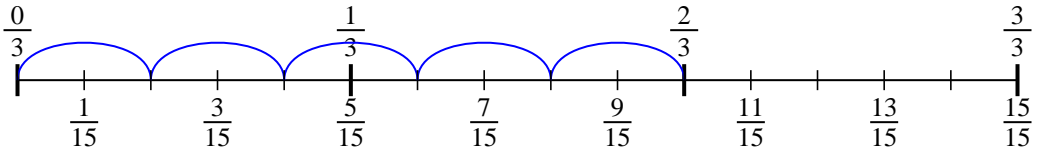

$\frac{2}{3} \div 5$

4)

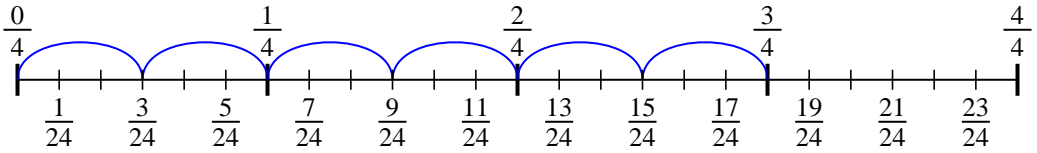

$\frac{3}{4} \div 6$

5)

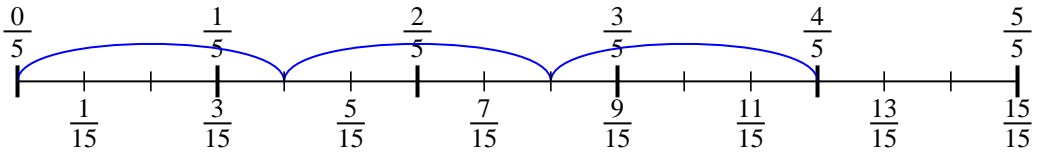

$\frac{4}{5} \div 3$

6)

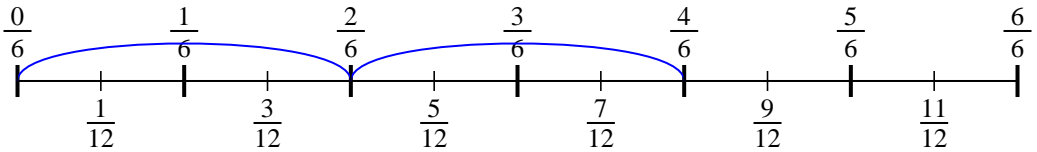

$\frac{4}{6} \div 2$

7)

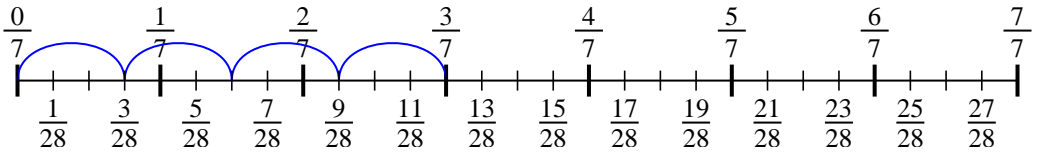

$\frac{3}{7} \div 4$

8)

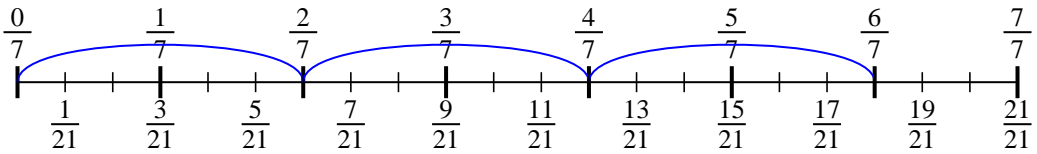

$\frac{6}{7} \div 3$

9)

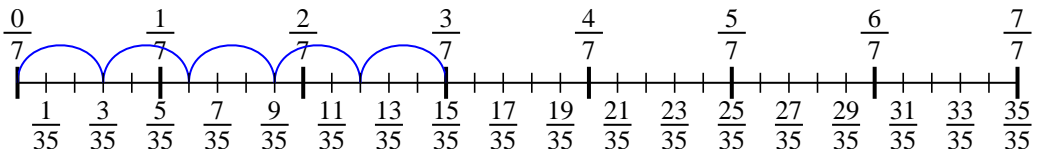

$\frac{3}{7} \div 5$

Respuestas

1. $\frac{2}{9}$
2. $\frac{3}{8}$
3. $\frac{2}{15}$
4. $\frac{3}{24}$
5. $\frac{4}{15}$
6. $\frac{4}{12}$
7. $\frac{3}{28}$
8. $\frac{6}{21}$
9. $\frac{3}{35}$

1-9	89	78	67	56	44	33	22	11	0

Dividiendo con una recta numérica Nombre:

Usa la recta numérica para resolver cada problema. El primero ya está marcado como ejemplo.

$^{3}/_{24}$	$^{2}/_{15}$	$^{3}/_{28}$	$^{2}/_{9}$
$^{6}/_{21}$	$^{4}/_{12}$	$^{3}/_{8}$	$^{3}/_{35}$
$^{4}/_{15}$			

1)

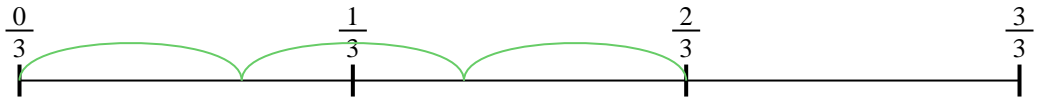

$^{2}/_{3} \div 3$

2)

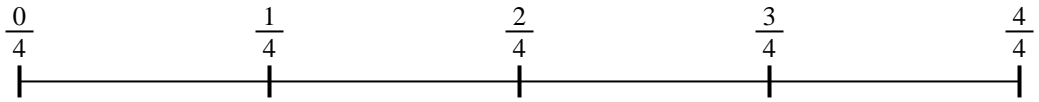

$^{3}/_{4} \div 2$

3)

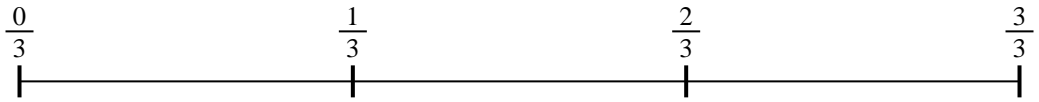

$^{2}/_{3} \div 5$

4)

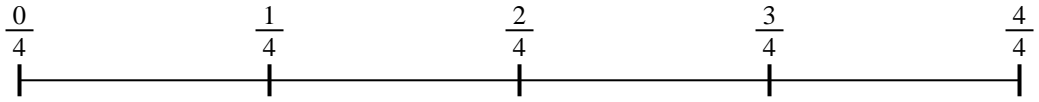

$^{3}/_{4} \div 6$

5)

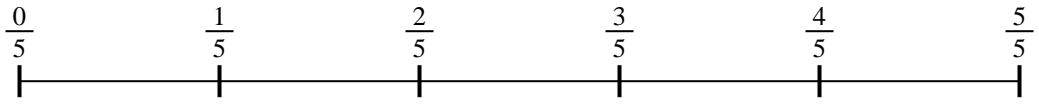

$^{4}/_{5} \div 3$

6)

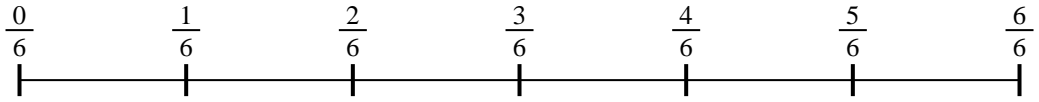

$^{4}/_{6} \div 2$

7)

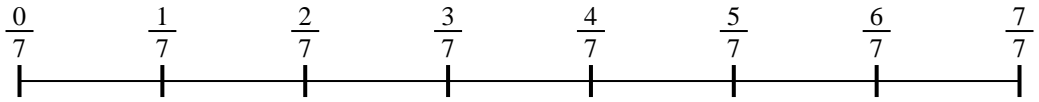

$^{3}/_{7} \div 4$

8)

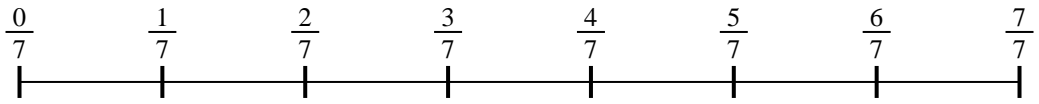

$^{6}/_{7} \div 3$

9)

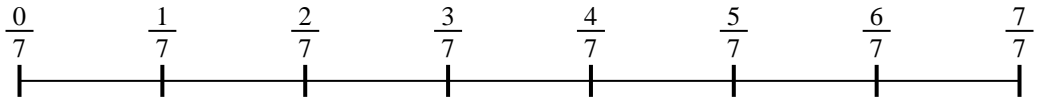

$^{3}/_{7} \div 5$

Respuestas

1. _____
2. _____
3. _____
4. _____
5. _____
6. _____
7. _____
8. _____
9. _____

1-9	89	78	67	56	44	33	22	11	0

Dividiendo con una recta numérica Nombre:

Usa la recta numérica para resolver cada problema. El primero ya está marcado como ejemplo.

1)

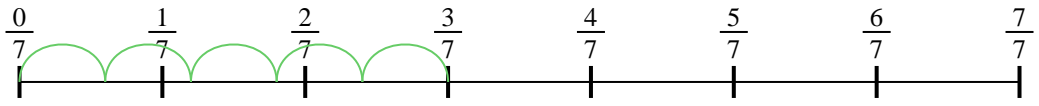

$^{3}/_{7} \div 5$

2)

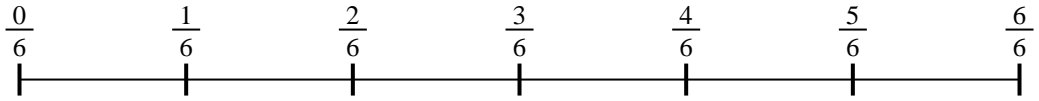

$^{2}/_{6} \div 3$

3)

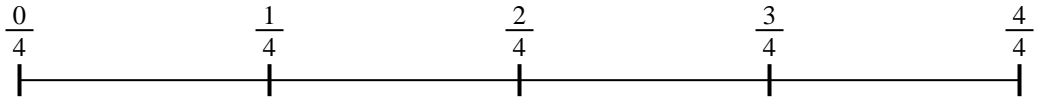

$^{2}/_{4} \div 4$

4)

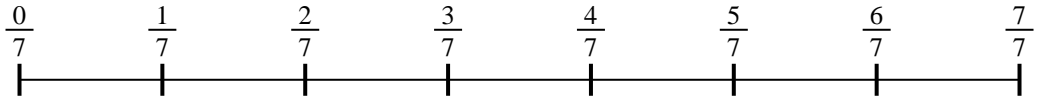

$^{2}/_{7} \div 5$

5)

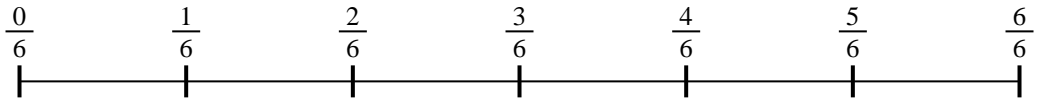

$^{4}/_{6} \div 5$

6)

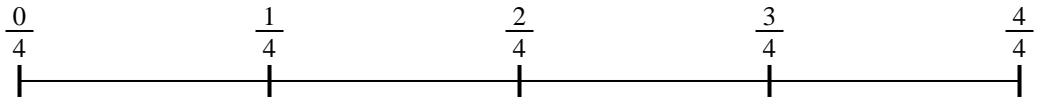

$^{2}/_{4} \div 6$

7)

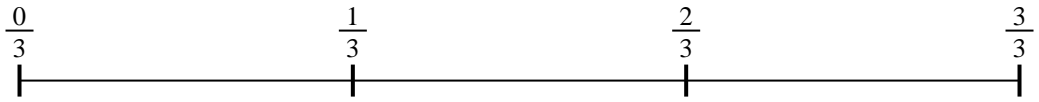

$^{2}/_{3} \div 2$

8)

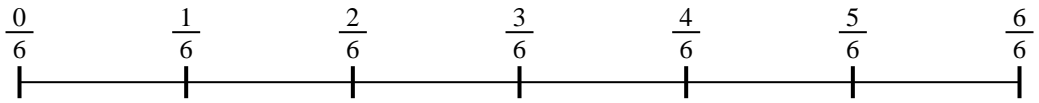

$^{5}/_{6} \div 6$

9)

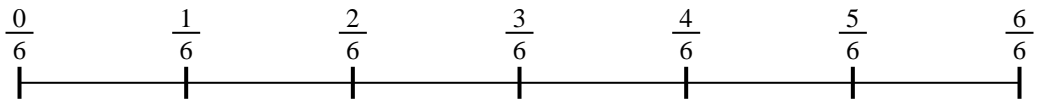

$^{4}/_{6} \div 6$

Respuestas

1. _____
2. _____
3. _____
4. _____
5. _____
6. _____
7. _____
8. _____
9. _____

1-9	89	78	67	56	44	33	22	11	0

Usa la recta numérica para resolver cada problema. El primero ya está marcado como ejemplo.

1)

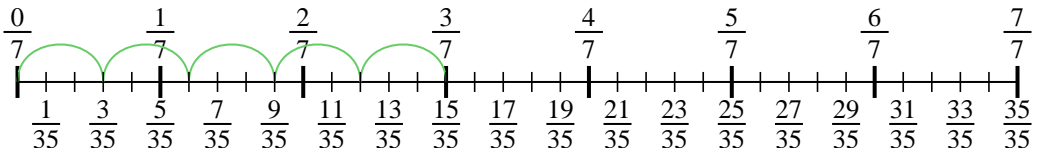

$\frac{3}{7} \div 5$

2)

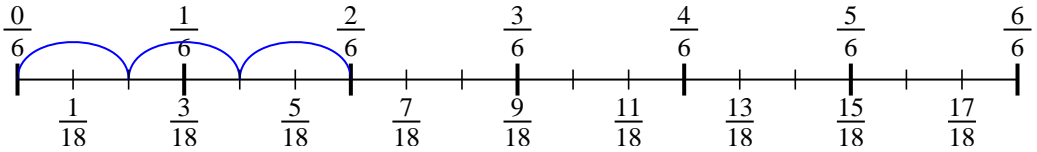

$\frac{2}{6} \div 3$

3)

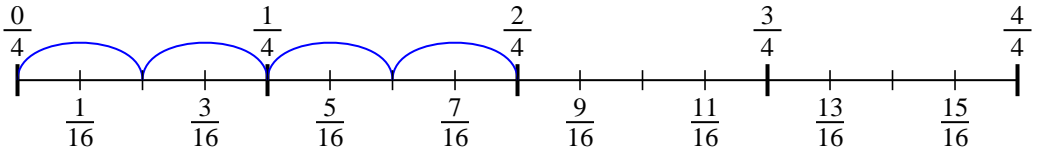

$\frac{2}{4} \div 4$

4)

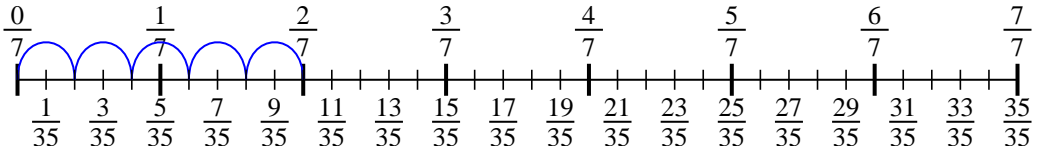

$\frac{2}{7} \div 5$

5)

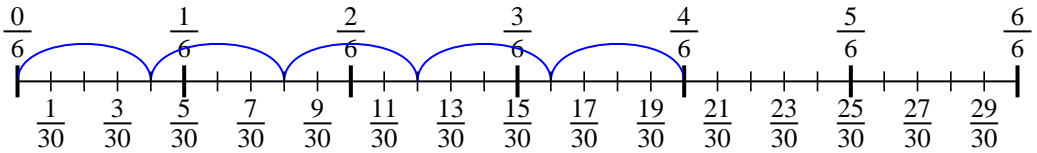

$\frac{4}{6} \div 5$

6)

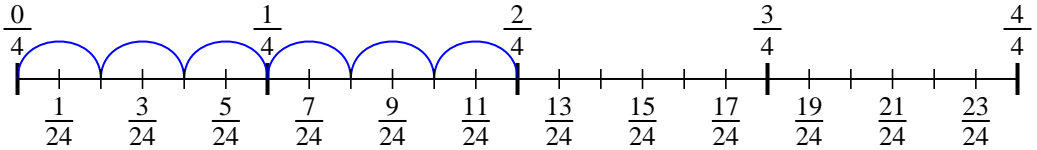

$\frac{2}{4} \div 6$

7)

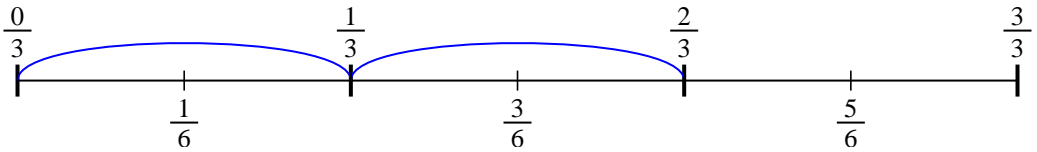

$\frac{2}{3} \div 2$

8)

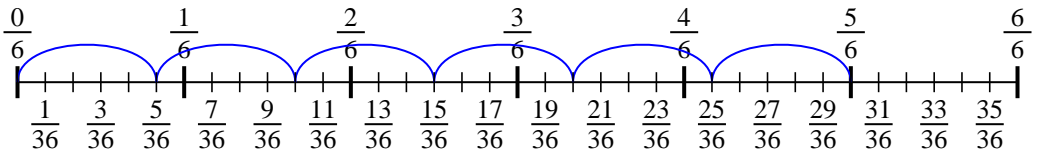

$\frac{5}{6} \div 6$

9)

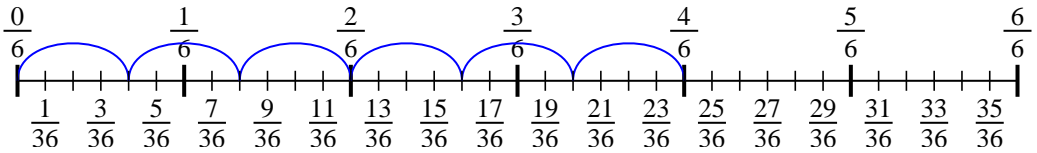

$\frac{4}{6} \div 6$

Respuestas

1. $\frac{3}{35}$
2. $\frac{2}{18}$
3. $\frac{2}{16}$
4. $\frac{2}{35}$
5. $\frac{4}{30}$
6. $\frac{2}{24}$
7. $\frac{2}{6}$
8. $\frac{5}{36}$
9. $\frac{4}{36}$

1-9	89	78	67	56	44	33	22	11	0

Dividiendo con una recta numérica Nombre:

Usa la recta numérica para resolver cada problema. El primero ya está marcado como ejemplo.

$^{2}/_{18}$	$^{2}/_{24}$	$^{5}/_{36}$	$^{2}/_{16}$
$^{4}/_{36}$	$^{3}/_{35}$	$^{2}/_{35}$	$^{4}/_{30}$
$^{2}/_{6}$			

1)

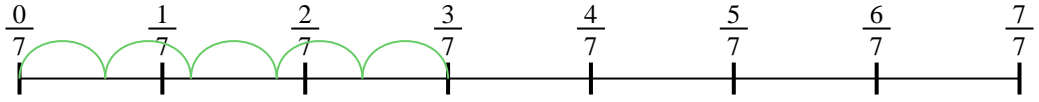

$^{3}/_{7} \div 5$

2)

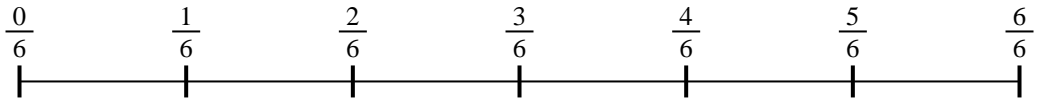

$^{2}/_{6} \div 3$

3)

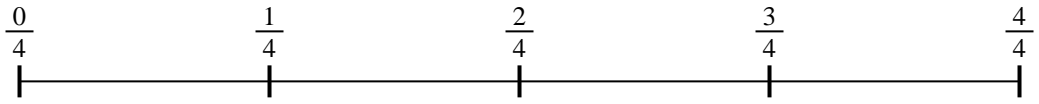

$^{2}/_{4} \div 4$

4)

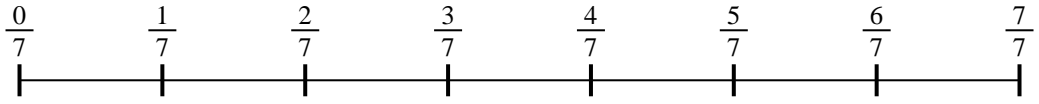

$^{2}/_{7} \div 5$

5)

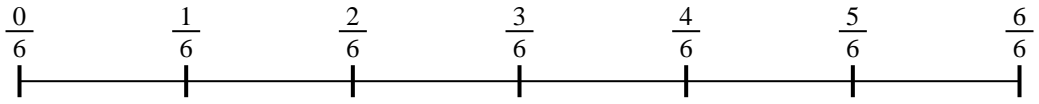

$^{4}/_{6} \div 5$

6)

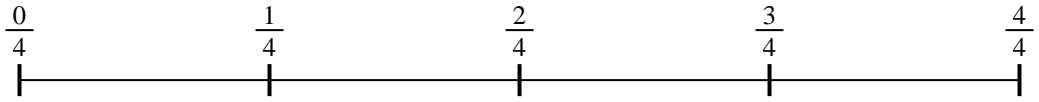

$^{2}/_{4} \div 6$

7)

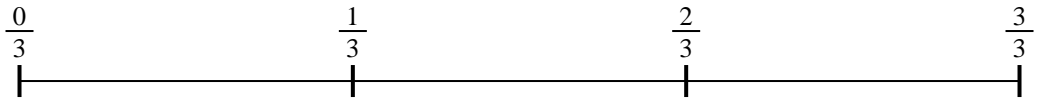

$^{2}/_{3} \div 2$

8)

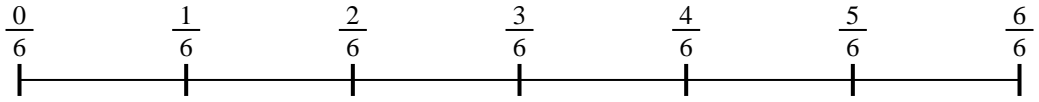

$^{5}/_{6} \div 6$

9)

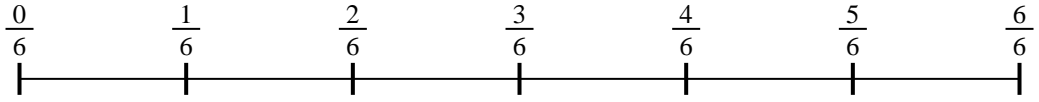

$^{4}/_{6} \div 6$

Respuestas

1. _____
2. _____
3. _____
4. _____
5. _____
6. _____
7. _____
8. _____
9. _____

1-9	89	78	67	56	44	33	22	11	0

Dividiendo con una recta numérica Nombre:

Usa la recta numérica para resolver cada problema. El primero ya está marcado como ejemplo.

1)

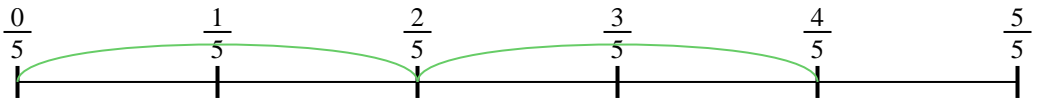

$\frac{4}{5} \div 2$

2)

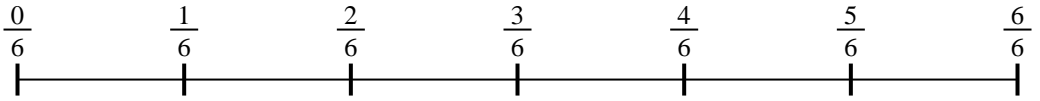

$\frac{5}{6} \div 2$

3)

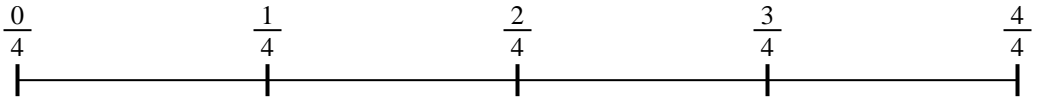

$\frac{3}{4} \div 4$

4)

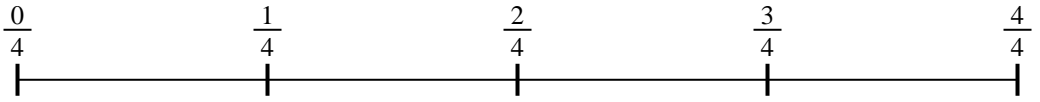

$\frac{3}{4} \div 3$

5)

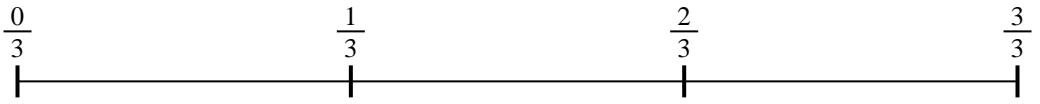

$\frac{2}{3} \div 3$

6)

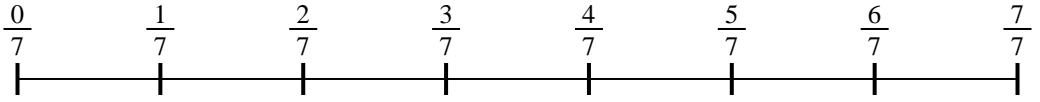

$\frac{6}{7} \div 6$

7)

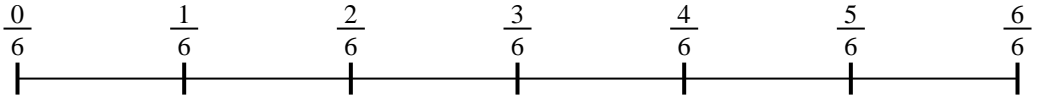

$\frac{4}{6} \div 3$

8)

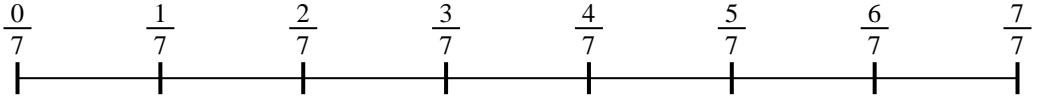

$\frac{6}{7} \div 2$

9)

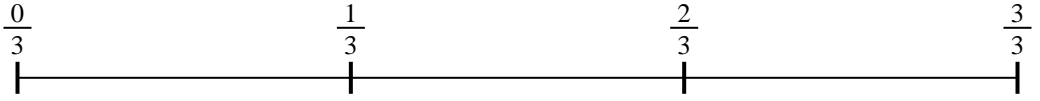

$\frac{2}{3} \div 5$

Respuestas

1. _____
2. _____
3. _____
4. _____
5. _____
6. _____
7. _____
8. _____
9. _____

1-9	89	78	67	56	44	33	22	11	0

Dividiendo con una recta numérica

Nombre: **Clave De Respuestas**

Usa la recta numérica para resolver cada problema. El primero ya está marcado como ejemplo.

1)

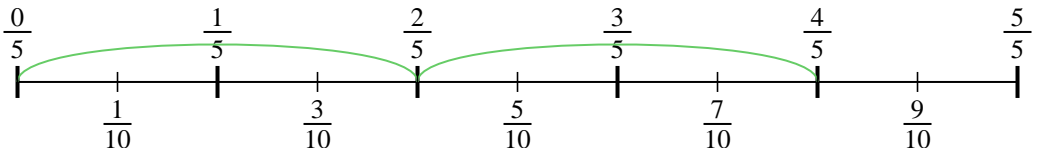

$\frac{4}{5} \div 2$

2)

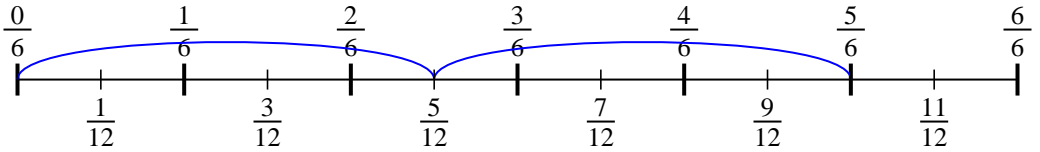

$\frac{5}{6} \div 2$

3)

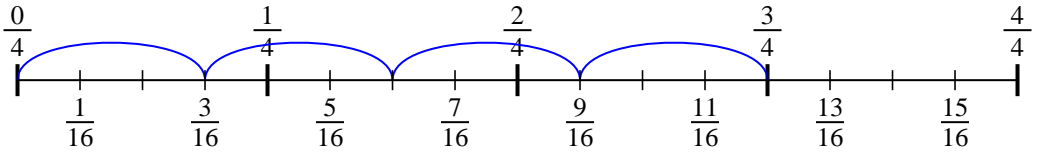

$\frac{3}{4} \div 4$

4)

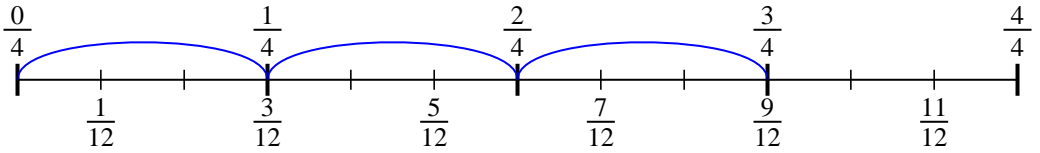

$\frac{3}{4} \div 3$

5)

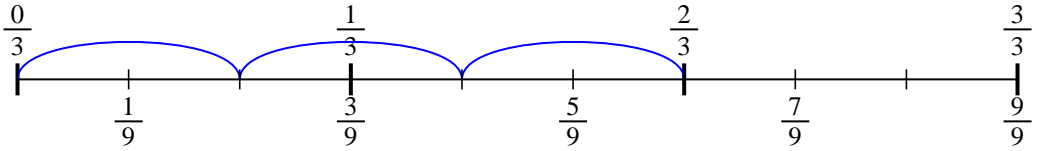

$\frac{2}{3} \div 3$

6)

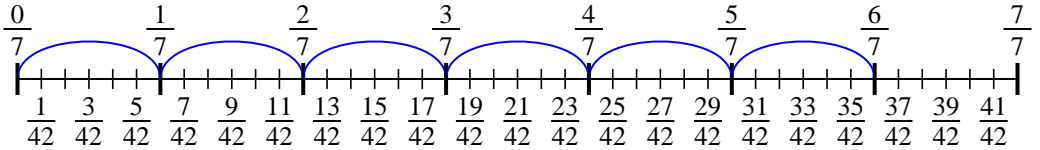

$\frac{6}{7} \div 6$

7)

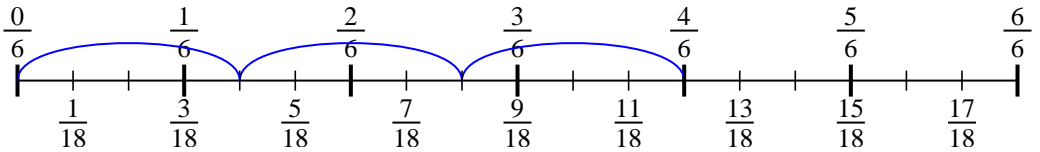

$\frac{4}{6} \div 3$

8)

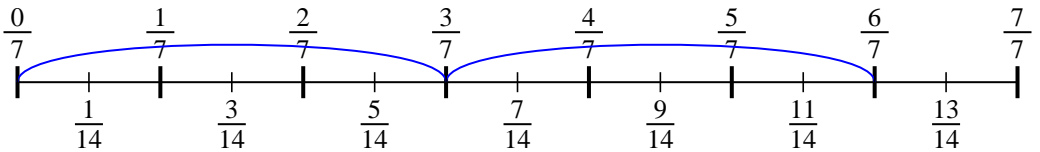

$\frac{6}{7} \div 2$

9)

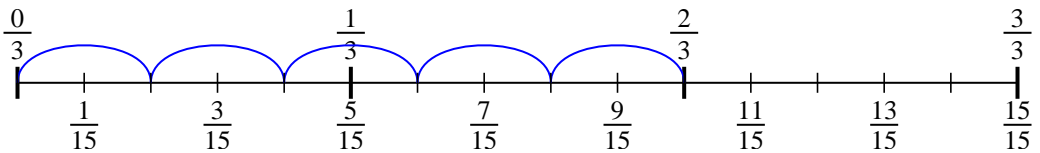

$\frac{2}{3} \div 5$

Respuestas

1. $\frac{4}{10}$
2. $\frac{5}{12}$
3. $\frac{3}{16}$
4. $\frac{3}{12}$
5. $\frac{2}{9}$
6. $\frac{6}{42}$
7. $\frac{4}{18}$
8. $\frac{6}{14}$
9. $\frac{2}{15}$

1-9	89	78	67	56	44	33	22	11	0

Dividiendo con una recta numérica Nombre:

Usa la recta numérica para resolver cada problema. El primero ya está marcado como ejemplo.

$^{6}/_{14}$	$^{4}/_{10}$	$^{3}/_{12}$	$^{2}/_{9}$
$^{2}/_{15}$	$^{6}/_{42}$	$^{4}/_{18}$	$^{3}/_{16}$
$^{5}/_{12}$			

1)

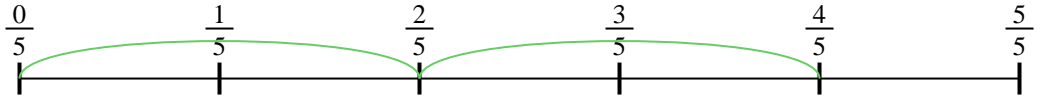

$^{4}/_{5} \div 2$

2)

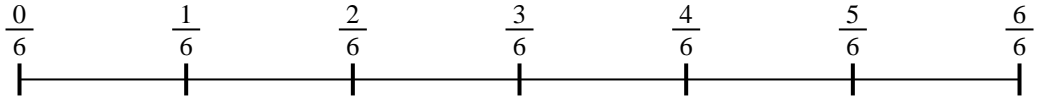

$^{5}/_{6} \div 2$

3)

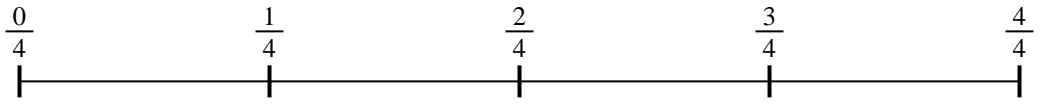

$^{3}/_{4} \div 4$

4)

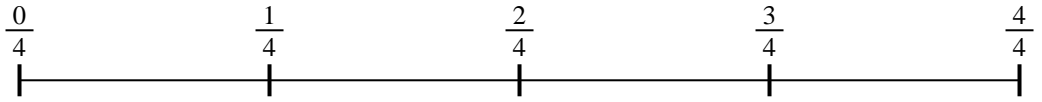

$^{3}/_{4} \div 3$

5)

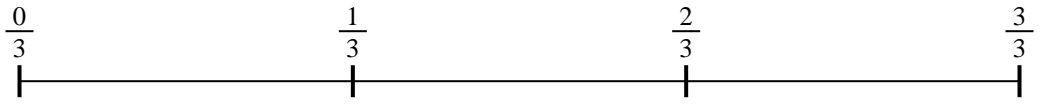

$^{2}/_{3} \div 3$

6)

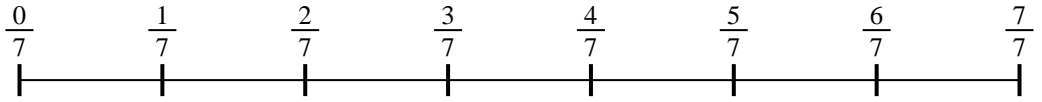

$^{6}/_{7} \div 6$

7)

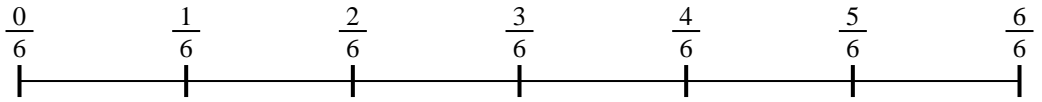

$^{4}/_{6} \div 3$

8)

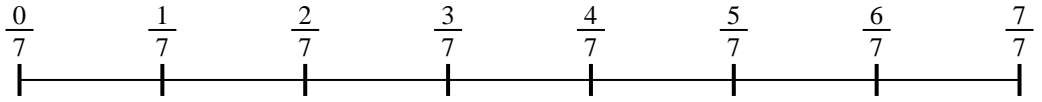

$^{6}/_{7} \div 2$

9)

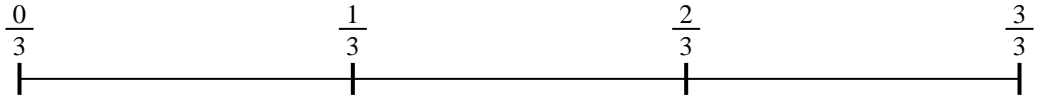

$^{2}/_{3} \div 5$

Respuestas

1. _____
2. _____
3. _____
4. _____
5. _____
6. _____
7. _____
8. _____
9. _____

1-9	89	78	67	56	44	33	22	11	0

Dividiendo con una recta numérica Nombre:

Usa la recta numérica para resolver cada problema. El primero ya está marcado como ejemplo.

1)

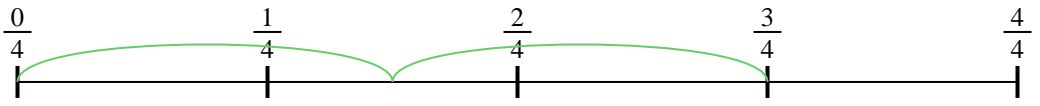

$\frac{3}{4} \div 2$

2)

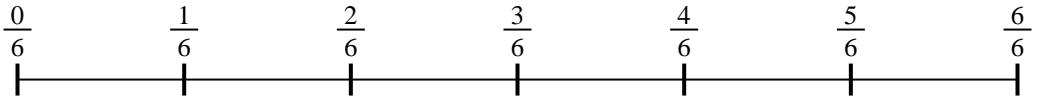

$\frac{3}{6} \div 5$

3)

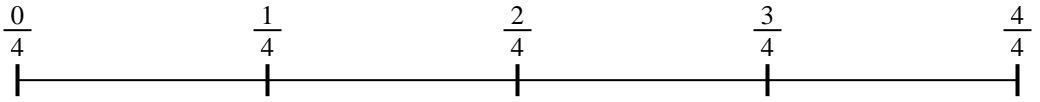

$\frac{2}{4} \div 3$

4)

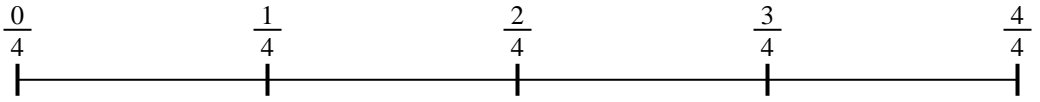

$\frac{2}{4} \div 6$

5)

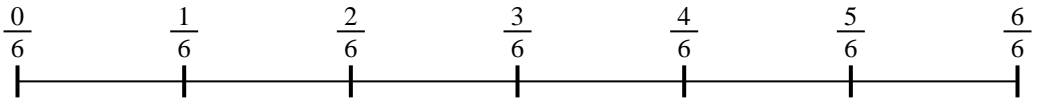

$\frac{4}{6} \div 4$

6)

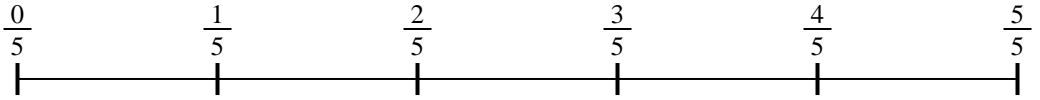

$\frac{2}{5} \div 4$

7)

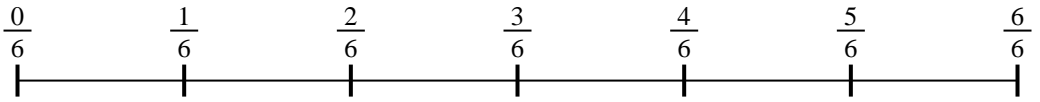

$\frac{3}{6} \div 4$

8)

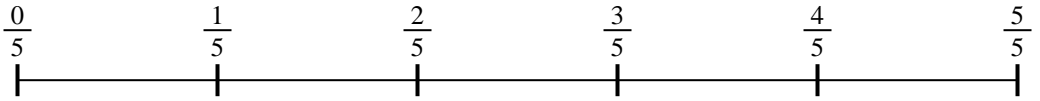

$\frac{3}{5} \div 6$

9)

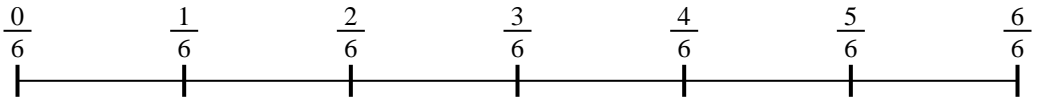

$\frac{3}{6} \div 3$

Respuestas

1. _____
2. _____
3. _____
4. _____
5. _____
6. _____
7. _____
8. _____
9. _____

1-9	89	78	67	56	44	33	22	11	0

Dividiendo con una recta numérica

Nombre: **Clave De Respuestas**

Usa la recta numérica para resolver cada problema. El primero ya está marcado como ejemplo.

1)

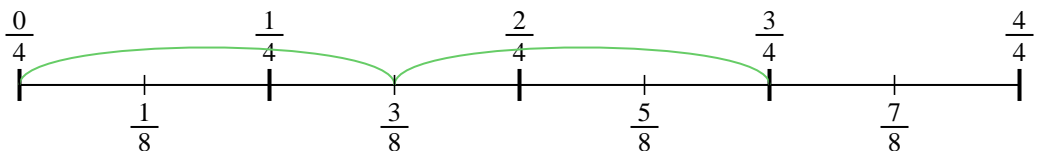

$\frac{3}{4} \div 2$

2)

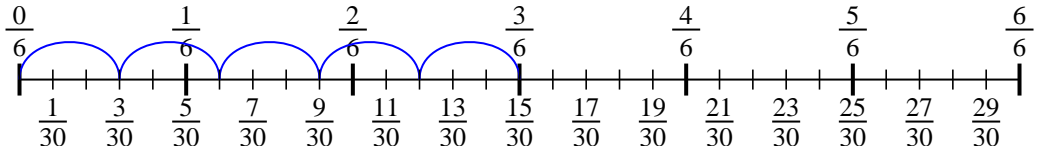

$\frac{3}{6} \div 5$

3)

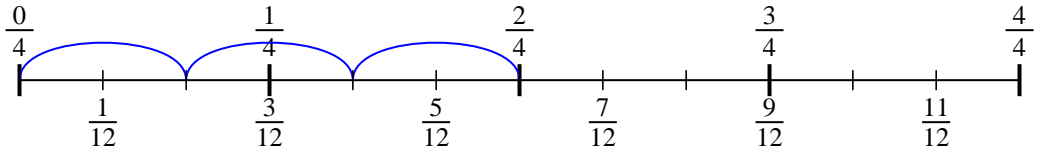

$\frac{2}{4} \div 3$

4)

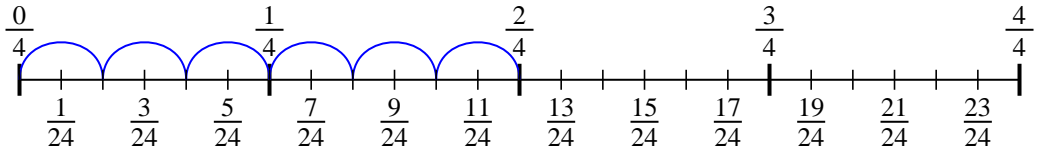

$\frac{2}{4} \div 6$

5)

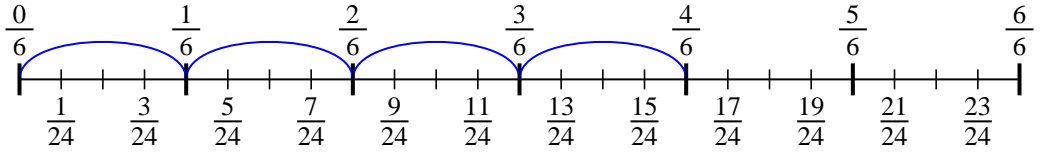

$\frac{4}{6} \div 4$

6)

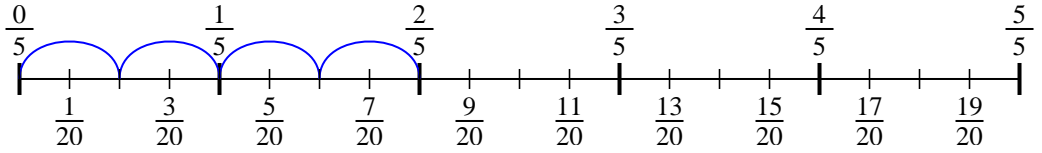

$\frac{2}{5} \div 4$

7)

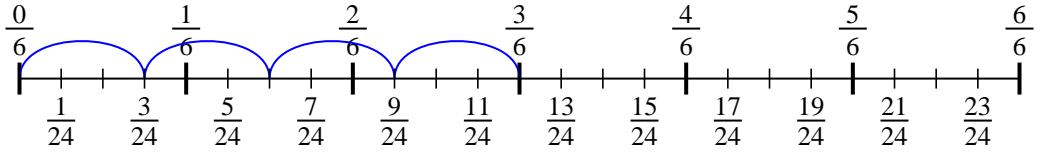

$\frac{3}{6} \div 4$

8)

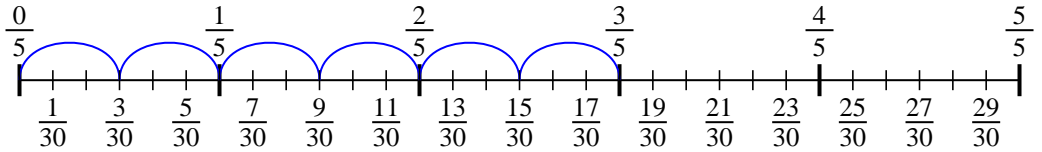

$\frac{3}{5} \div 6$

9)

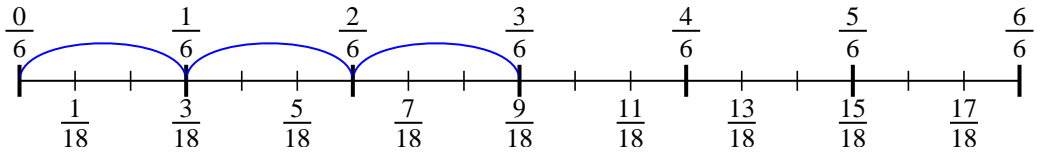

$\frac{3}{6} \div 3$

Respuestas

1. $\frac{3}{8}$
2. $\frac{3}{30}$
3. $\frac{2}{12}$
4. $\frac{2}{24}$
5. $\frac{4}{24}$
6. $\frac{2}{20}$
7. $\frac{3}{24}$
8. $\frac{3}{30}$
9. $\frac{3}{18}$

1-9	89	78	67	56	44	33	22	11	0

Dividiendo con una recta numérica Nombre:

Usa la recta numérica para resolver cada problema. El primero ya está marcado como ejemplo.

$^{3}/_{24}$	$^{3}/_{30}$	$^{2}/_{20}$	$^{3}/_{30}$
$^{4}/_{24}$	$^{2}/_{12}$	$^{3}/_{8}$	$^{2}/_{24}$
$^{3}/_{18}$			

Respuestas

1. _____
2. _____
3. _____
4. _____
5. _____
6. _____
7. _____
8. _____
9. _____

1)

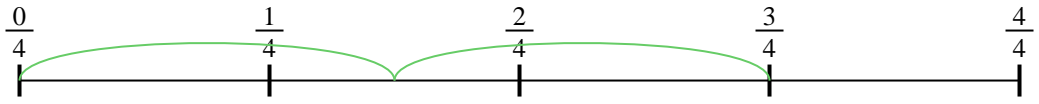

$^{3}/_{4} \div 2$

2)

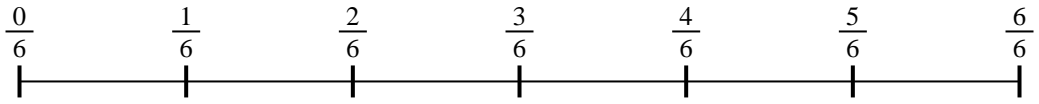

$^{3}/_{6} \div 5$

3)

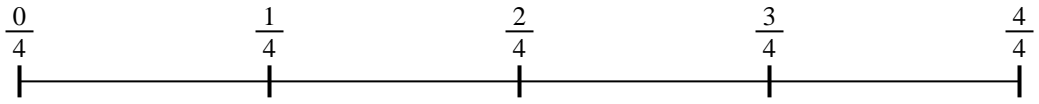

$^{2}/_{4} \div 3$

4)

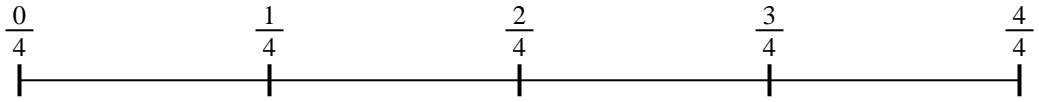

$^{2}/_{4} \div 6$

5)

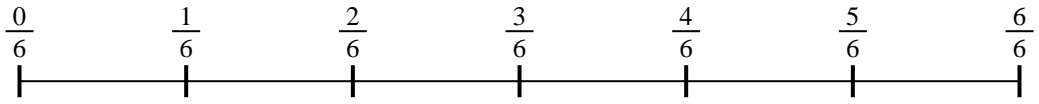

$^{4}/_{6} \div 4$

6)

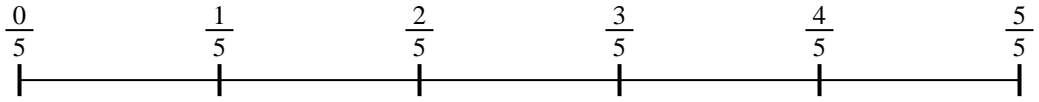

$^{2}/_{5} \div 4$

7)

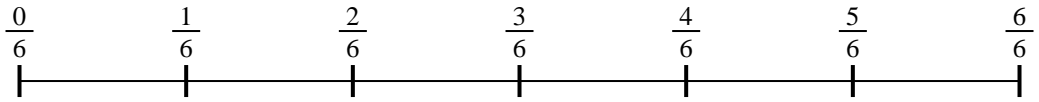

$^{3}/_{6} \div 4$

8)

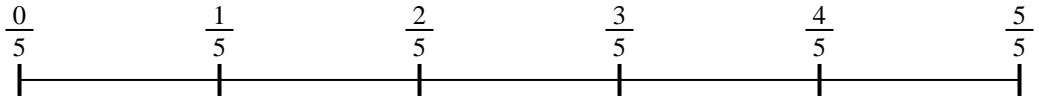

$^{3}/_{5} \div 6$

9)

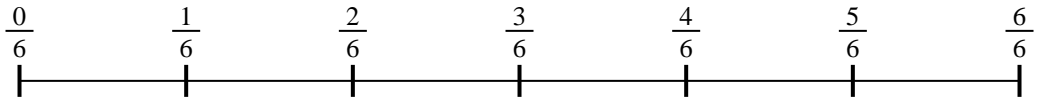

$^{3}/_{6} \div 3$

1-9	89	78	67	56	44	33	22	11	0

Dividiendo con una recta numérica Nombre:

Usa la recta numérica para resolver cada problema. El primero ya está marcado como ejemplo.

1)

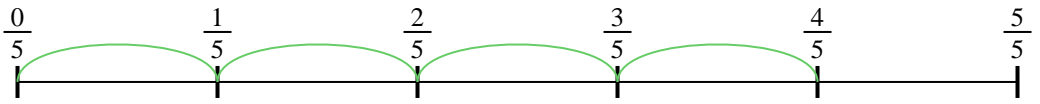

$\frac{4}{5} \div 4$

2)

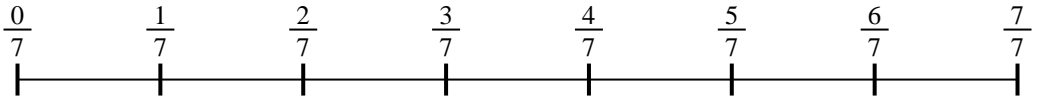

$\frac{3}{7} \div 2$

3)

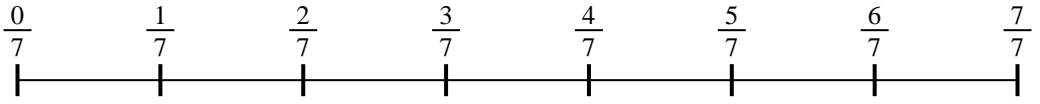

$\frac{2}{7} \div 6$

4)

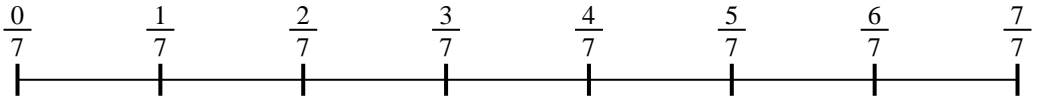

$\frac{5}{7} \div 2$

5)

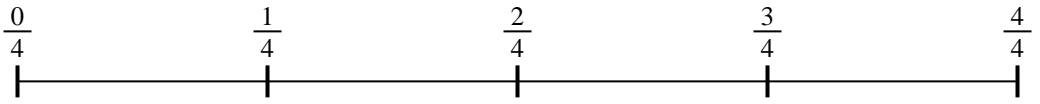

$\frac{2}{4} \div 4$

6)

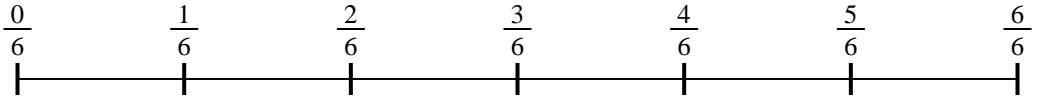

$\frac{4}{6} \div 6$

7)

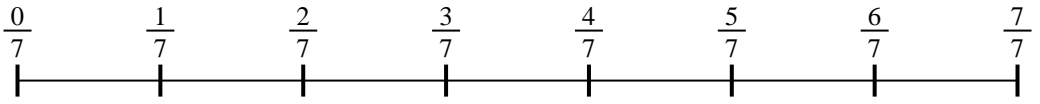

$\frac{2}{7} \div 2$

8)

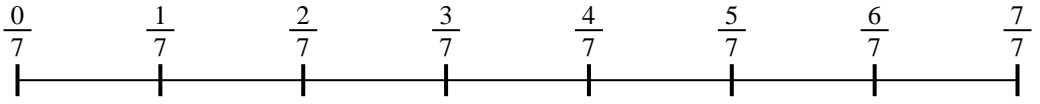

$\frac{2}{7} \div 3$

9)

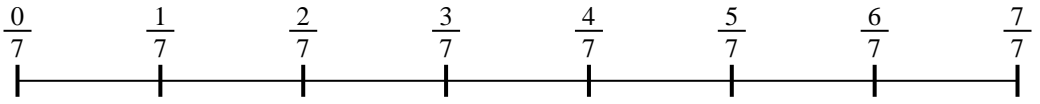

$\frac{6}{7} \div 6$

Respuestas

1. _____
2. _____
3. _____
4. _____
5. _____
6. _____
7. _____
8. _____
9. _____

1-9	89	78	67	56	44	33	22	11	0

Dividiendo con una recta numérica

Nombre: **Clave De Respuestas**

Usa la recta numérica para resolver cada problema. El primero ya está marcado como ejemplo.

1)

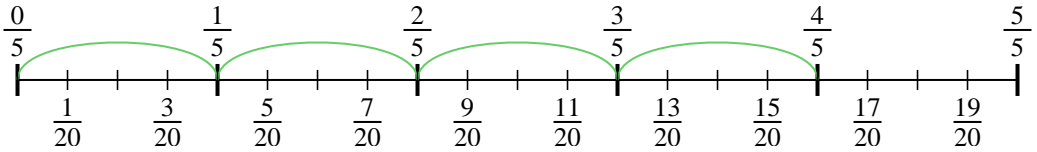

$\frac{4}{5} \div 4$

2)

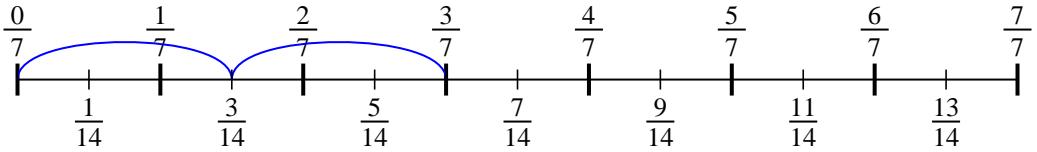

$\frac{3}{7} \div 2$

3)

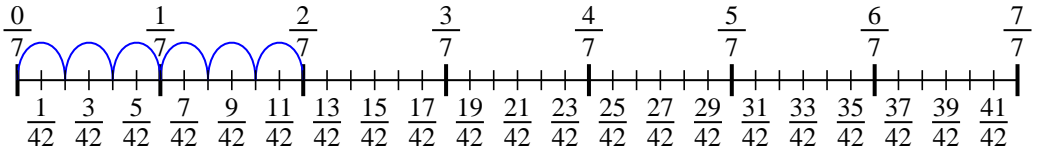

$\frac{2}{7} \div 6$

4)

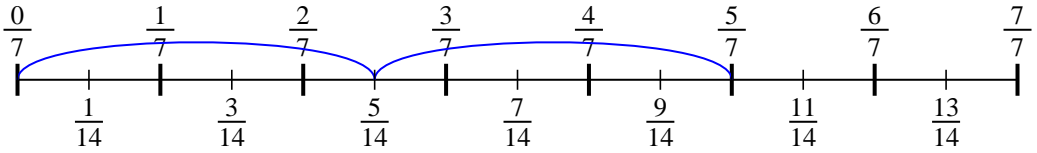

$\frac{5}{7} \div 2$

5)

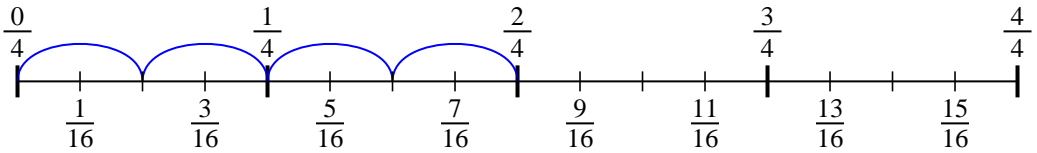

$\frac{2}{4} \div 4$

6)

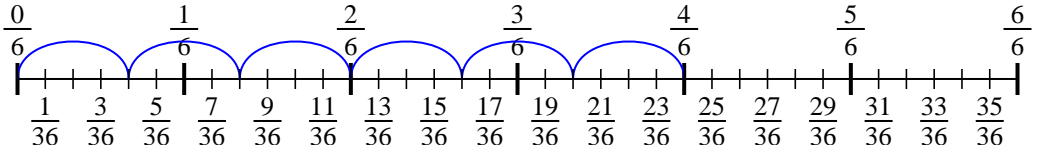

$\frac{4}{6} \div 6$

7)

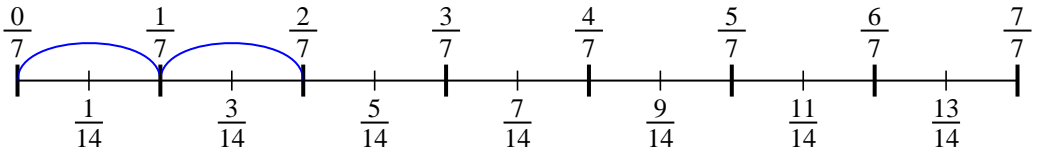

$\frac{2}{7} \div 2$

8)

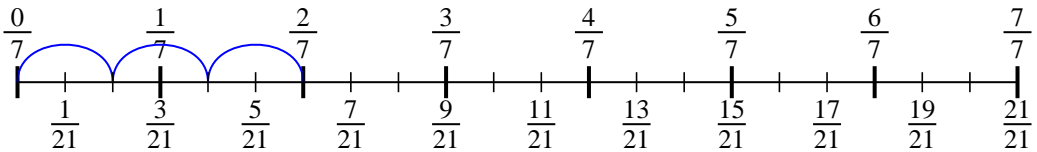

$\frac{2}{7} \div 3$

9)

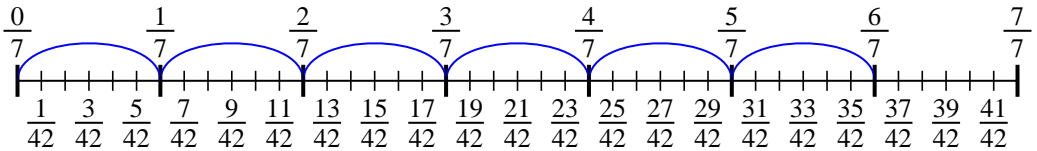

$\frac{6}{7} \div 6$

Respuestas

1. $\frac{4}{20}$
2. $\frac{3}{14}$
3. $\frac{2}{42}$
4. $\frac{5}{14}$
5. $\frac{2}{16}$
6. $\frac{4}{36}$
7. $\frac{2}{14}$
8. $\frac{2}{21}$
9. $\frac{6}{42}$

1-9	89	78	67	56	44	33	22	11	0

Dividiendo con una recta numérica Nombre:

Usa la recta numérica para resolver cada problema. El primero ya está marcado como ejemplo.

$^{2}/_{21}$	$^{4}/_{20}$	$^{3}/_{14}$	$^{4}/_{36}$
$^{2}/_{16}$	$^{6}/_{42}$	$^{2}/_{14}$	$^{5}/_{14}$
$^{2}/_{42}$			

1)

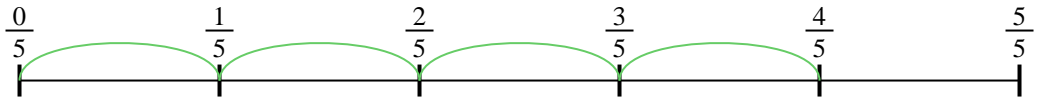

$^{4}/_{5} \div 4$

2)

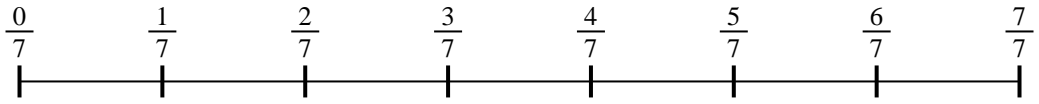

$^{3}/_{7} \div 2$

3)

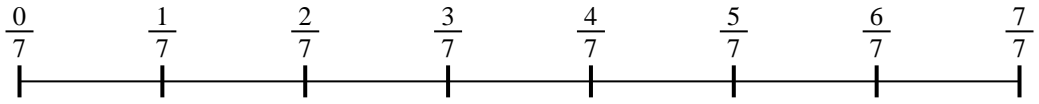

$^{2}/_{7} \div 6$

4)

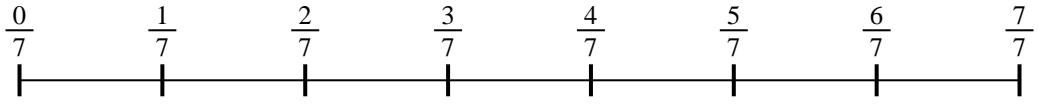

$^{5}/_{7} \div 2$

5)

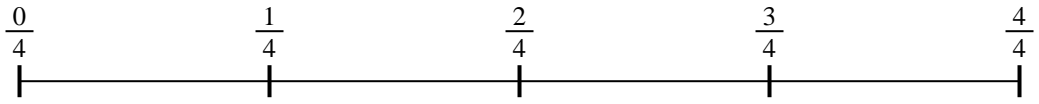

$^{2}/_{4} \div 4$

6)

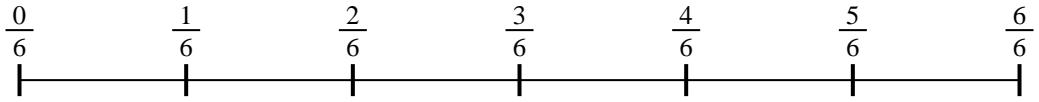

$^{4}/_{6} \div 6$

7)

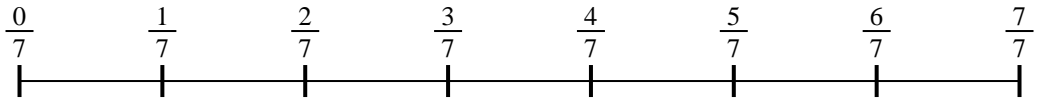

$^{2}/_{7} \div 2$

8)

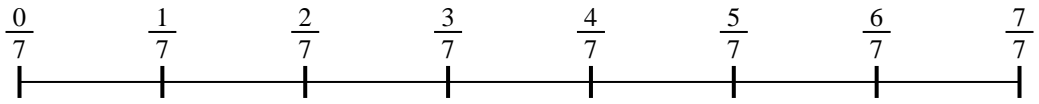

$^{2}/_{7} \div 3$

9)

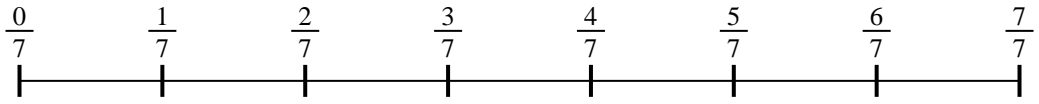

$^{6}/_{7} \div 6$

Respuestas

1. _____
2. _____
3. _____
4. _____
5. _____
6. _____
7. _____
8. _____
9. _____

1-9	89	78	67	56	44	33	22	11	0

Dividiendo con una recta numérica Nombre:

Usa la recta numérica para resolver cada problema. El primero ya está marcado como ejemplo.

1)

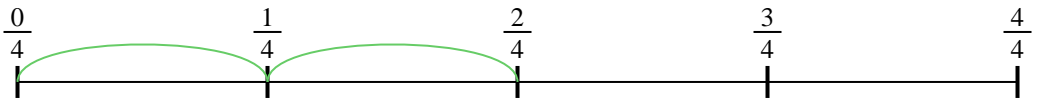

$^{2}/_{4} \div 2$

2)

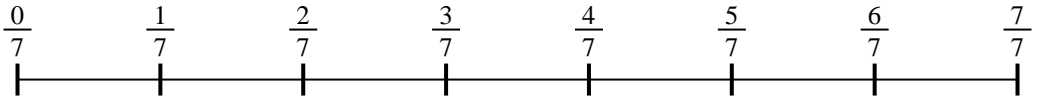

$^{6}/_{7} \div 2$

3)

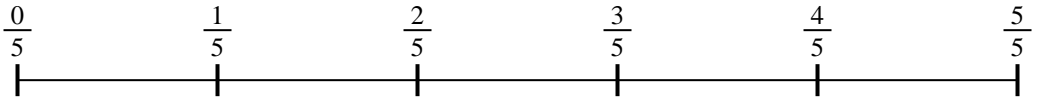

$^{2}/_{5} \div 3$

4)

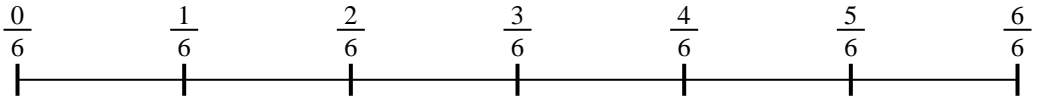

$^{5}/_{6} \div 2$

5)

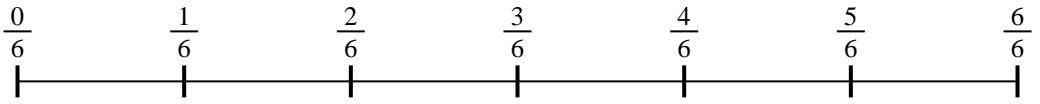

$^{3}/_{6} \div 3$

6)

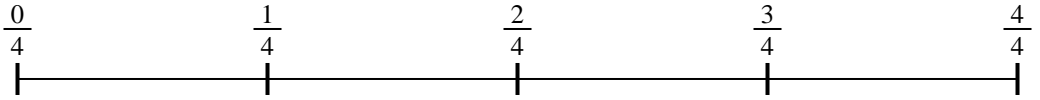

$^{3}/_{4} \div 4$

7)

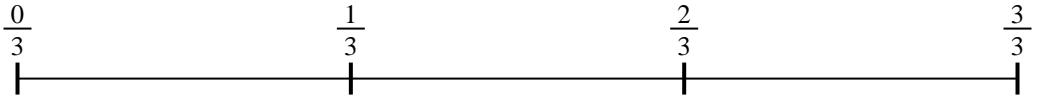

$^{2}/_{3} \div 4$

8)

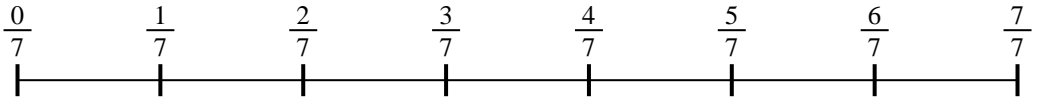

$^{2}/_{7} \div 5$

9)

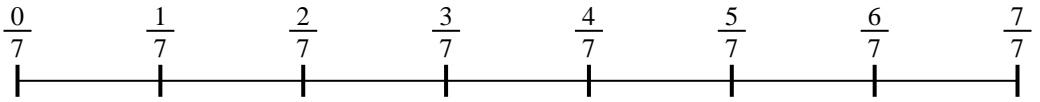

$^{3}/_{7} \div 2$

Respuestas

1. _____
2. _____
3. _____
4. _____
5. _____
6. _____
7. _____
8. _____
9. _____

1-9	89	78	67	56	44	33	22	11	0

Dividiendo con una recta numérica

Nombre: **Clave De Respuestas**

Usa la recta numérica para resolver cada problema. El primero ya está marcado como ejemplo.

1)

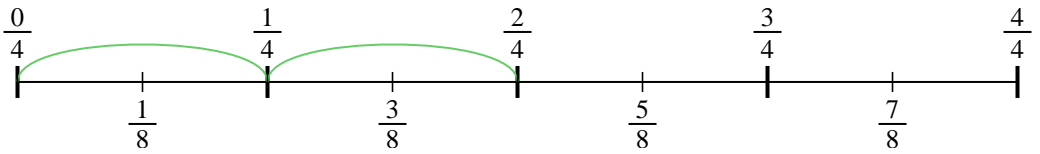

$\frac{2}{4} \div 2$

2)

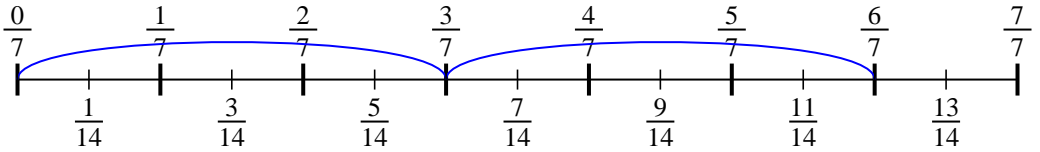

$\frac{6}{7} \div 2$

3)

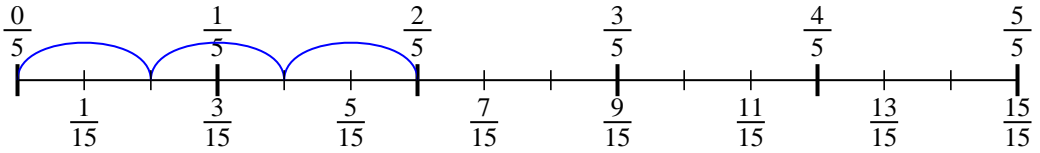

$\frac{2}{5} \div 3$

4)

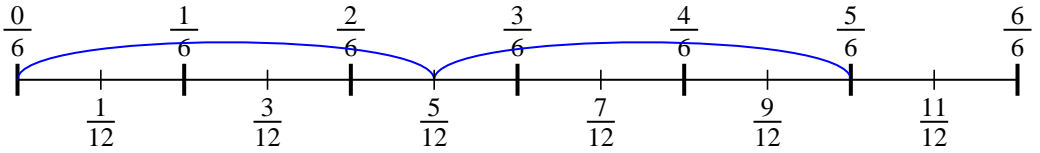

$\frac{5}{6} \div 2$

5)

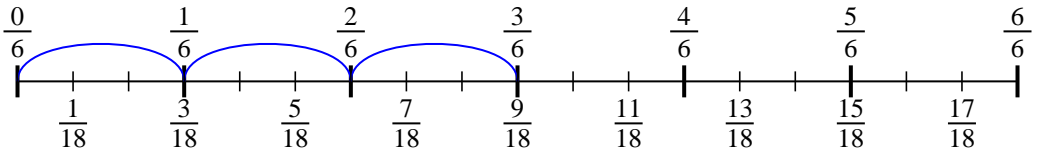

$\frac{3}{6} \div 3$

6)

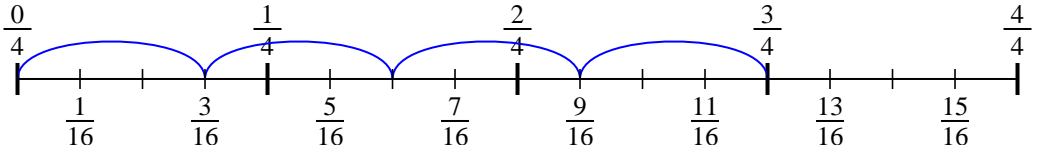

$\frac{3}{4} \div 4$

7)

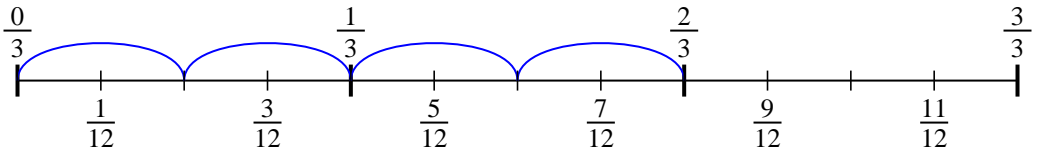

$\frac{2}{3} \div 4$

8)

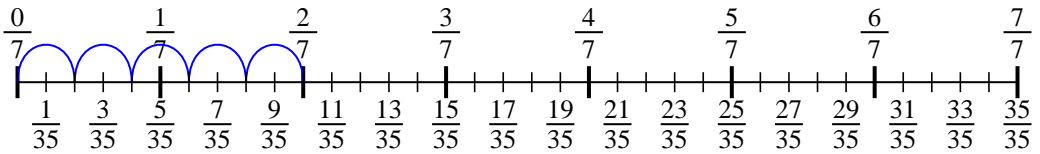

$\frac{2}{7} \div 5$

9)

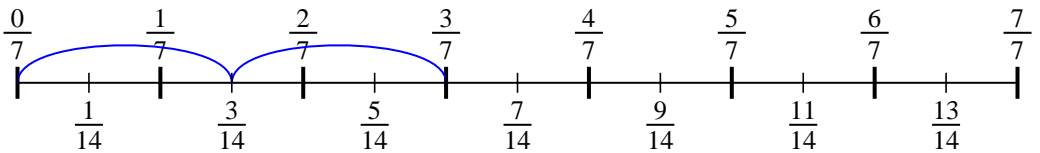

$\frac{3}{7} \div 2$

Respuestas

1. $\frac{2}{8}$
2. $\frac{6}{14}$
3. $\frac{2}{15}$
4. $\frac{5}{12}$
5. $\frac{3}{18}$
6. $\frac{3}{16}$
7. $\frac{2}{12}$
8. $\frac{2}{35}$
9. $\frac{3}{14}$

1-9	89	78	67	56	44	33	22	11	0

Dividiendo con una recta numérica Nombre:

Usa la recta numérica para resolver cada problema. El primero ya está marcado como ejemplo.

$^{2}/_{15}$	$^{2}/_{8}$	$^{2}/_{35}$	$^{5}/_{12}$
$^{2}/_{12}$	$^{3}/_{18}$	$^{6}/_{14}$	$^{3}/_{14}$
$^{3}/_{16}$			

1)

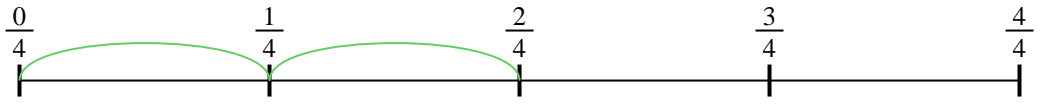

$^{2}/_{4} \div 2$

2)

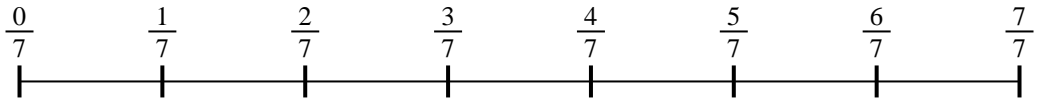

$^{6}/_{7} \div 2$

3)

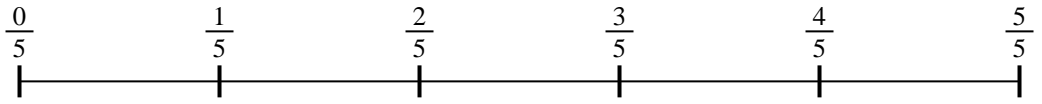

$^{2}/_{5} \div 3$

4)

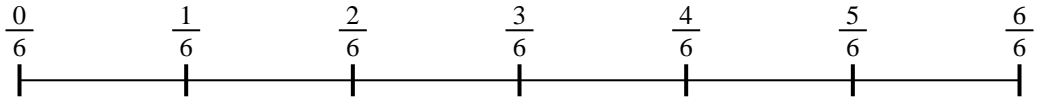

$^{5}/_{6} \div 2$

5)

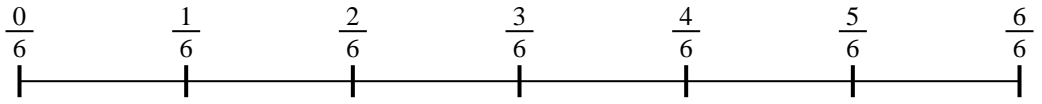

$^{3}/_{6} \div 3$

6)

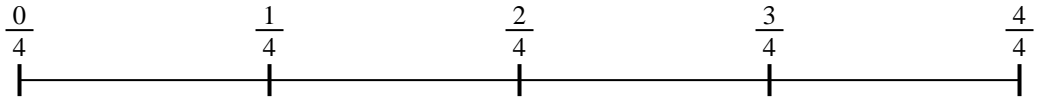

$^{3}/_{4} \div 4$

7)

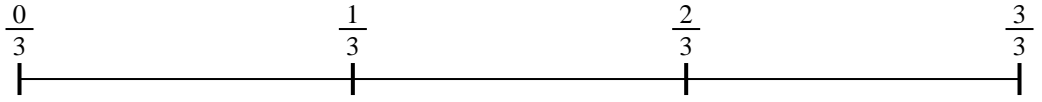

$^{2}/_{3} \div 4$

8)

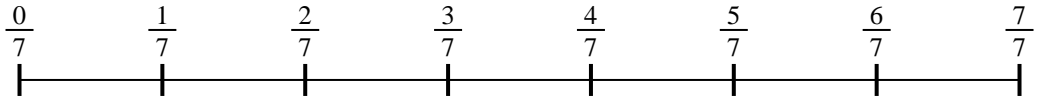

$^{2}/_{7} \div 5$

9)

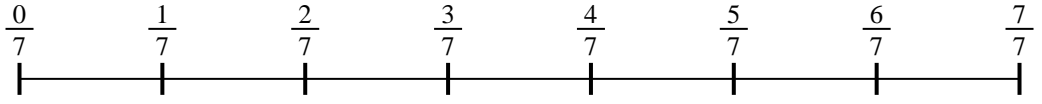

$^{3}/_{7} \div 2$

Respuestas

1. _____
2. _____
3. _____
4. _____
5. _____
6. _____
7. _____
8. _____
9. _____

1-9	89	78	67	56	44	33	22	11	0

Dividiendo con una recta numérica Nombre:

Usa la recta numérica para resolver cada problema. El primero ya está marcado como ejemplo.

1)

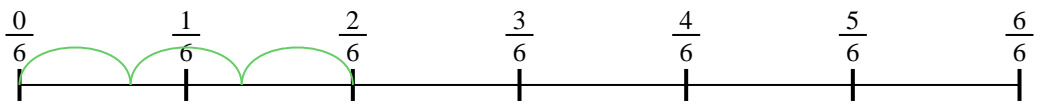

$^{2}/_{6} \div 3$

2)

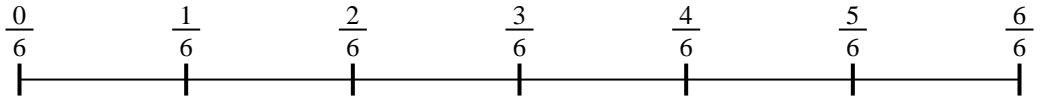

$^{2}/_{6} \div 6$

3)

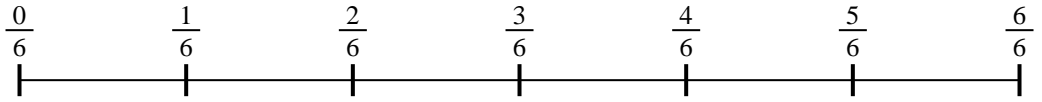

$^{3}/_{6} \div 2$

4)

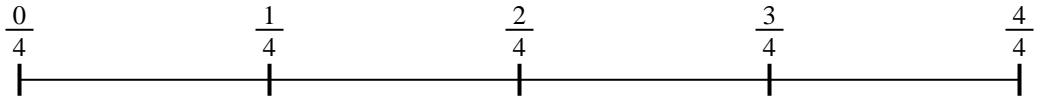

$^{2}/_{4} \div 2$

5)

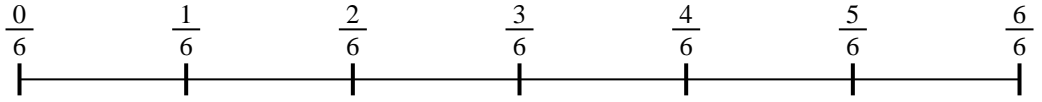

$^{4}/_{6} \div 5$

6)

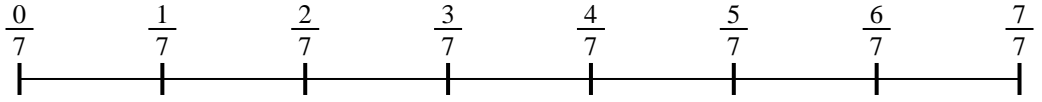

$^{6}/_{7} \div 5$

7)

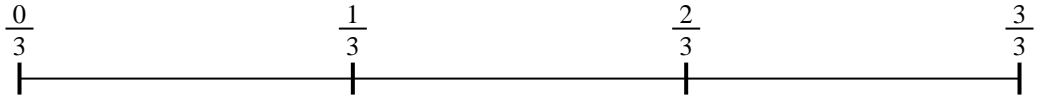

$^{2}/_{3} \div 4$

8)

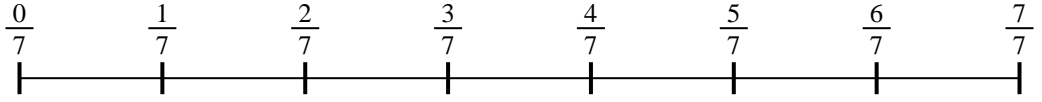

$^{5}/_{7} \div 5$

9)

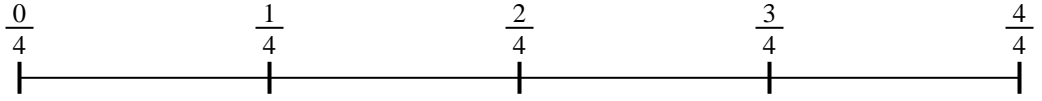

$^{3}/_{4} \div 3$

Respuestas

1. _____
2. _____
3. _____
4. _____
5. _____
6. _____
7. _____
8. _____
9. _____

1-9	89	78	67	56	44	33	22	11	0

Usa la recta numérica para resolver cada problema. El primero ya está marcado como ejemplo.

1)

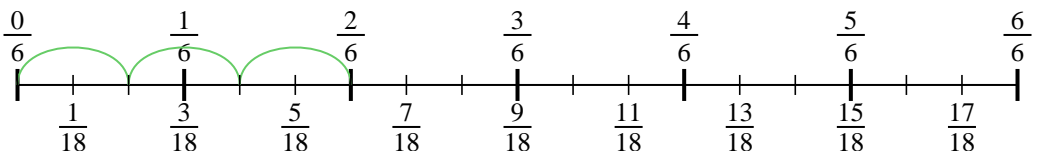

$\frac{2}{6} \div 3$

2)

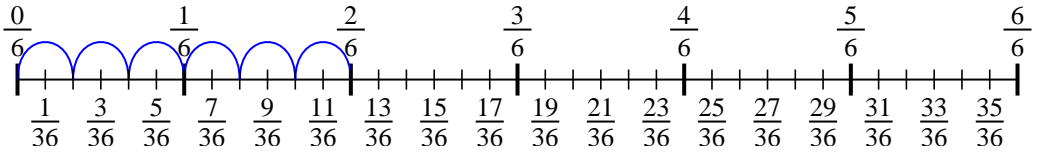

$\frac{2}{6} \div 6$

3)

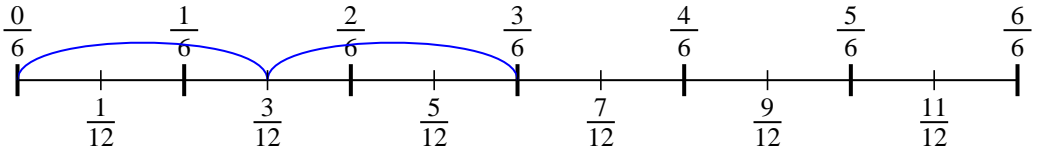

$\frac{3}{6} \div 2$

4)

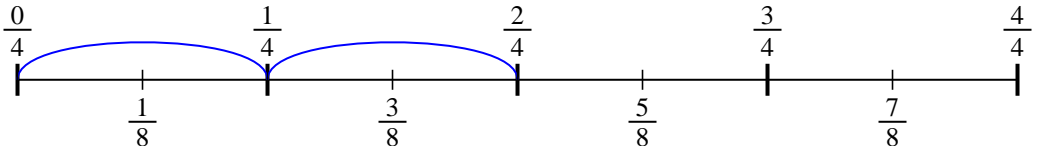

$\frac{2}{4} \div 2$

5)

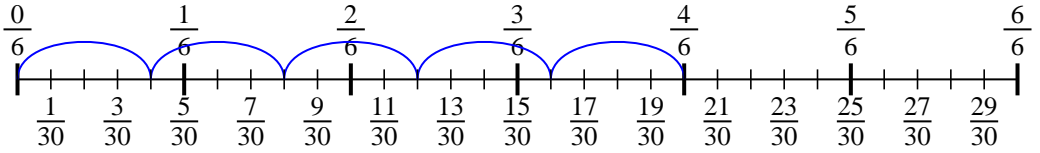

$\frac{4}{6} \div 5$

6)

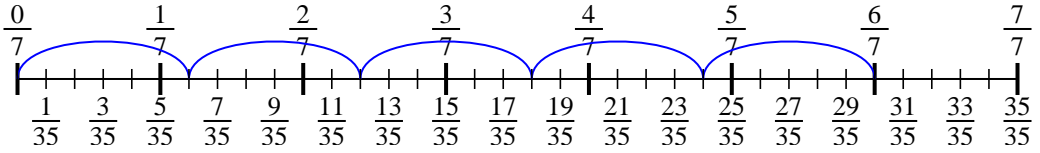

$\frac{6}{7} \div 5$

7)

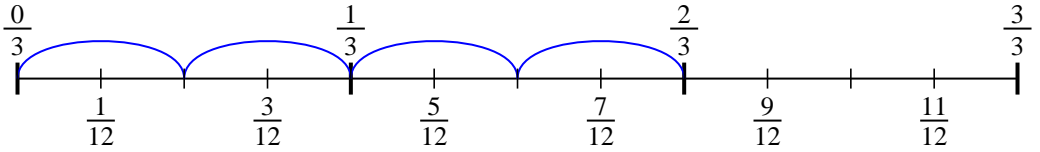

$\frac{2}{3} \div 4$

8)

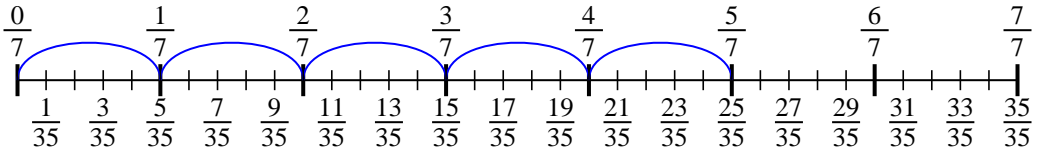

$\frac{5}{7} \div 5$

9)

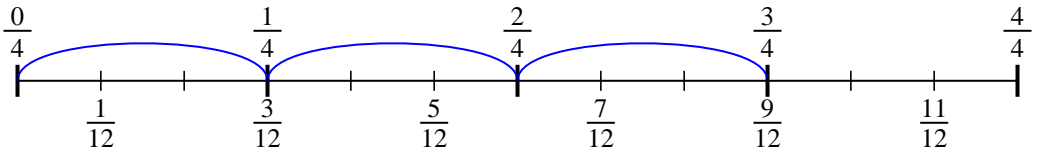

$\frac{3}{4} \div 3$

Respuestas

1. $\frac{2}{18}$
2. $\frac{2}{36}$
3. $\frac{3}{12}$
4. $\frac{2}{8}$
5. $\frac{4}{30}$
6. $\frac{6}{35}$
7. $\frac{2}{12}$
8. $\frac{5}{35}$
9. $\frac{3}{12}$

1-9	89	78	67	56	44	33	22	11	0

Dividiendo con una recta numérica Nombre:

Usa la recta numérica para resolver cada problema. El primero ya está marcado como ejemplo.

$^{2}/_{18}$	$^{2}/_{8}$	$^{2}/_{36}$	$^{3}/_{12}$
$^{6}/_{35}$	$^{5}/_{35}$	$^{4}/_{30}$	$^{2}/_{12}$
$^{3}/_{12}$			

1)

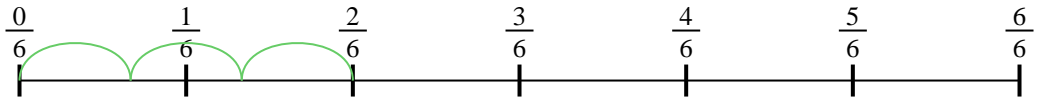

$^{2}/_{6} \div 3$

2)

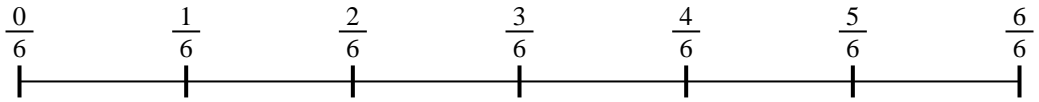

$^{2}/_{6} \div 6$

3)

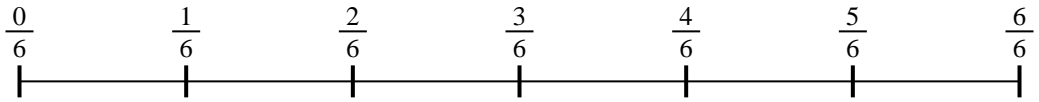

$^{3}/_{6} \div 2$

4)

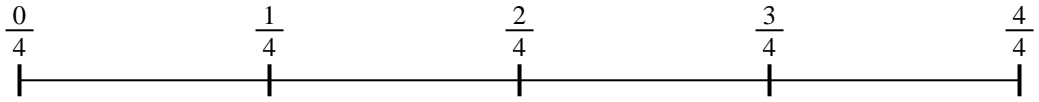

$^{2}/_{4} \div 2$

5)

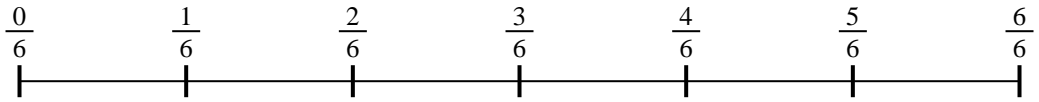

$^{4}/_{6} \div 5$

6)

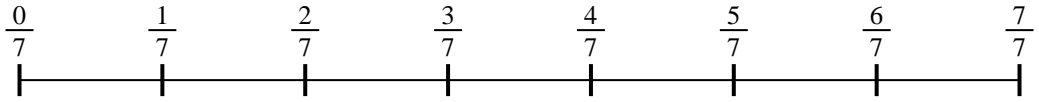

$^{6}/_{7} \div 5$

7)

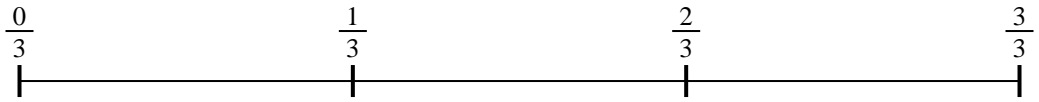

$^{2}/_{3} \div 4$

8)

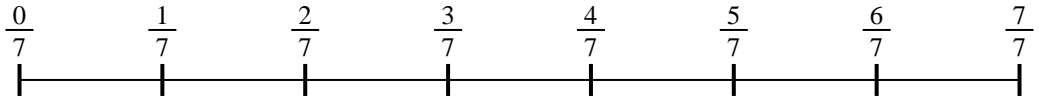

$^{5}/_{7} \div 5$

9)

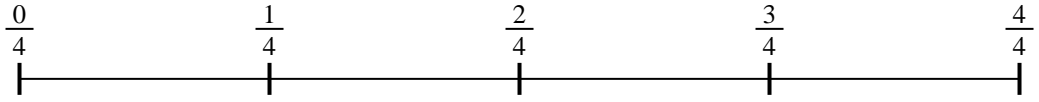

$^{3}/_{4} \div 3$

Respuestas

1. _____
2. _____
3. _____
4. _____
5. _____
6. _____
7. _____
8. _____
9. _____

1-9	89	78	67	56	44	33	22	11	0

Dividiendo con una recta numérica Nombre:

Usa la recta numérica para resolver cada problema. El primero ya está marcado como ejemplo.

1)

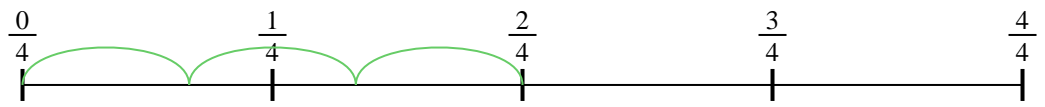

$^{2}/_{4} \div 3$

2)

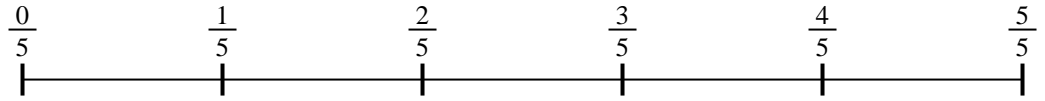

$^{4}/_{5} \div 3$

3)

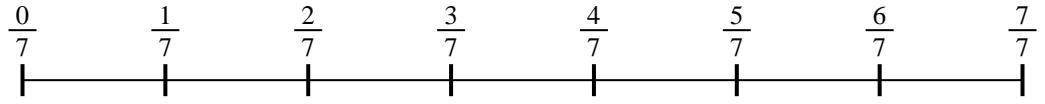

$^{5}/_{7} \div 4$

4)

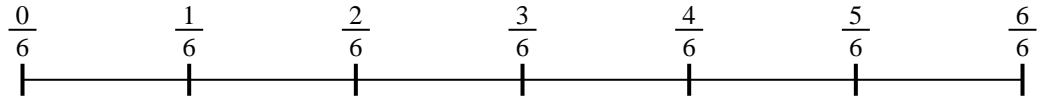

$^{3}/_{6} \div 6$

5)

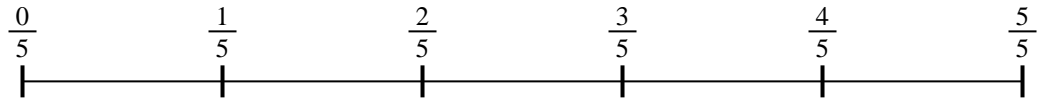

$^{4}/_{5} \div 5$

6)

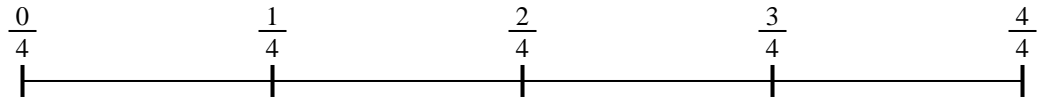

$^{3}/_{4} \div 5$

7)

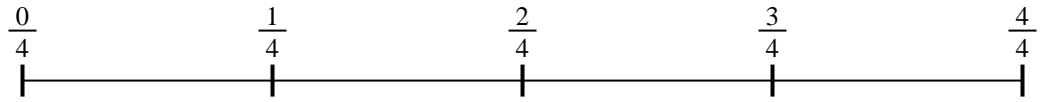

$^{3}/_{4} \div 2$

8)

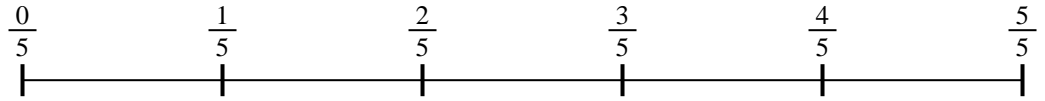

$^{4}/_{5} \div 4$

9)

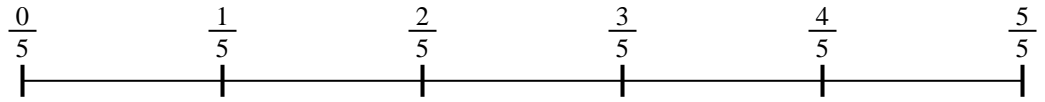

$^{3}/_{5} \div 4$

Respuestas

1. _____
2. _____
3. _____
4. _____
5. _____
6. _____
7. _____
8. _____
9. _____

1-9	89	78	67	56	44	33	22	11	0

Usa la recta numérica para resolver cada problema. El primero ya está marcado como ejemplo.

1)

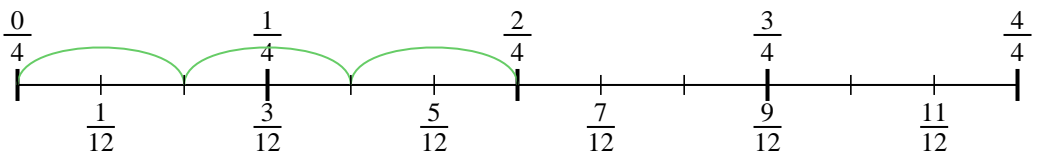

$\frac{2}{4} \div 3$

2)

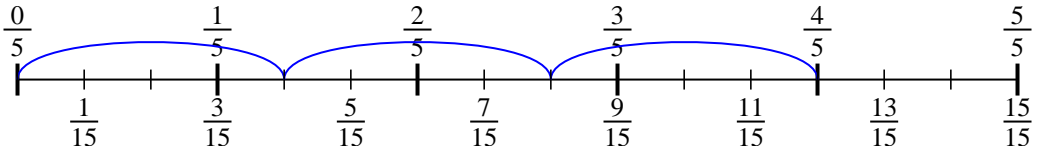

$\frac{4}{5} \div 3$

3)

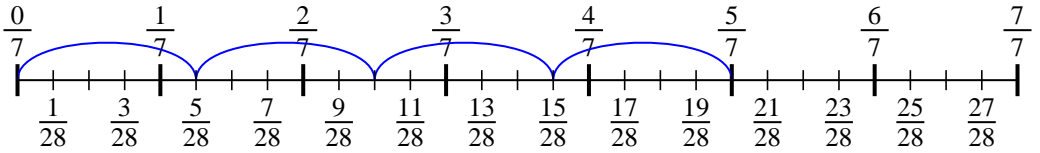

$\frac{5}{7} \div 4$

4)

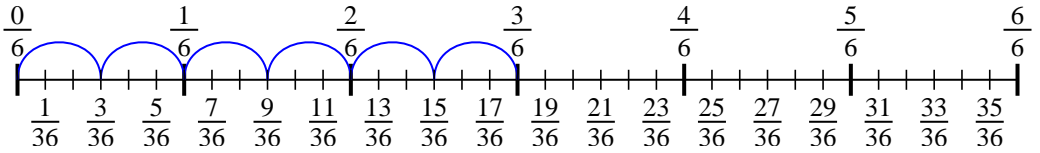

$\frac{3}{6} \div 6$

5)

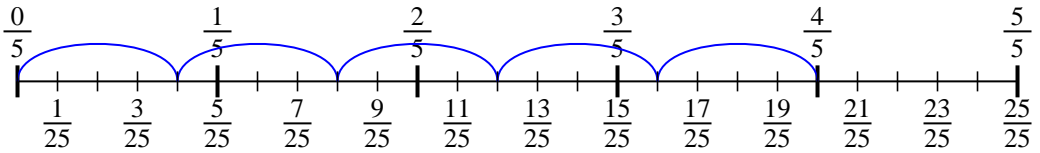

$\frac{4}{5} \div 5$

6)

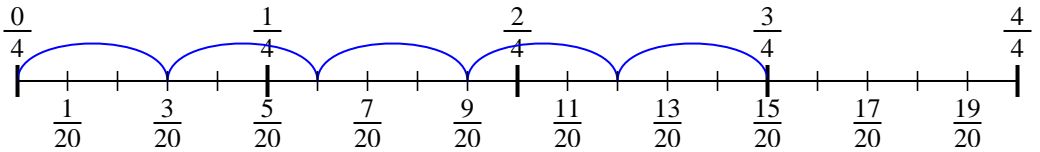

$\frac{3}{4} \div 5$

7)

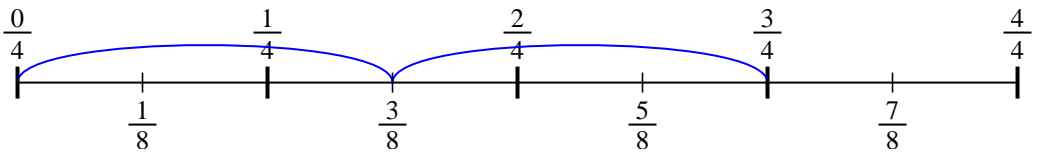

$\frac{3}{4} \div 2$

8)

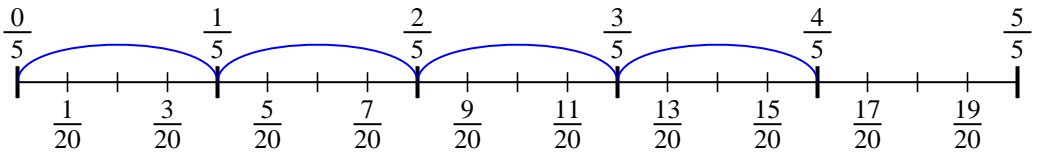

$\frac{4}{5} \div 4$

9)

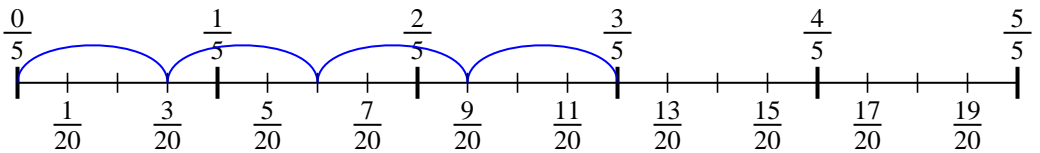

$\frac{3}{5} \div 4$

Respuestas

1. $\frac{2}{12}$
2. $\frac{4}{15}$
3. $\frac{5}{28}$
4. $\frac{3}{36}$
5. $\frac{4}{25}$
6. $\frac{3}{20}$
7. $\frac{3}{8}$
8. $\frac{4}{20}$
9. $\frac{3}{20}$

1-9	89	78	67	56	44	33	22	11	0

Dividiendo con una recta numérica Nombre:

Usa la recta numérica para resolver cada problema. El primero ya está marcado como ejemplo.

$^{3}/_{20}$	$^{3}/_{20}$	$^{3}/_{36}$	$^{4}/_{15}$
$^{4}/_{20}$	$^{3}/_{8}$	$^{2}/_{12}$	$^{4}/_{25}$
$^{5}/_{28}$			

1)

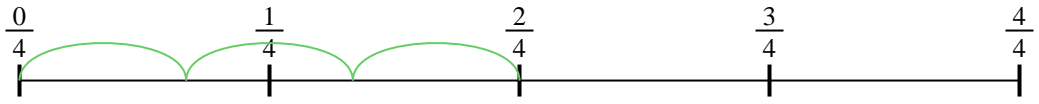

$^{2}/_{4} \div 3$

2)

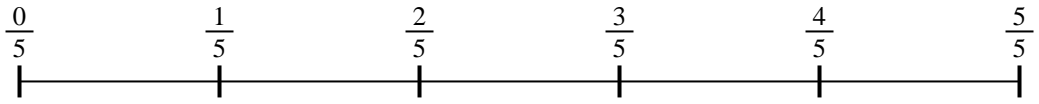

$^{4}/_{5} \div 3$

3)

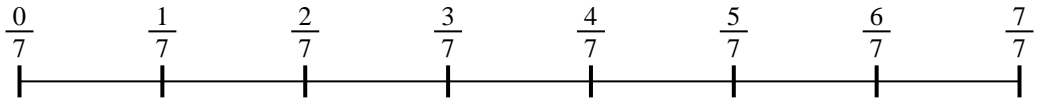

$^{5}/_{7} \div 4$

4)

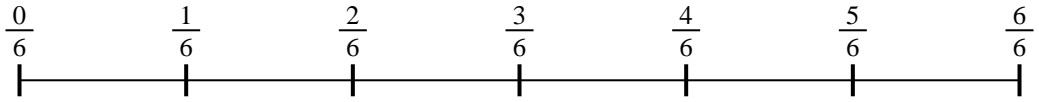

$^{3}/_{6} \div 6$

5)

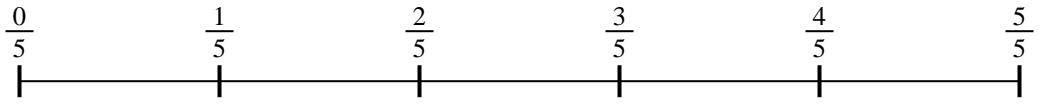

$^{4}/_{5} \div 5$

6)

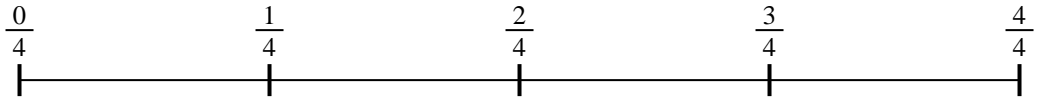

$^{3}/_{4} \div 5$

7)

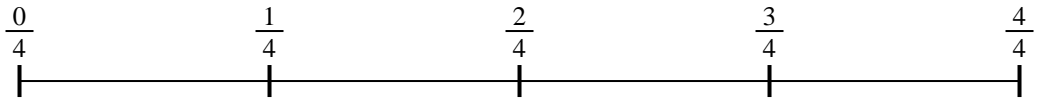

$^{3}/_{4} \div 2$

8)

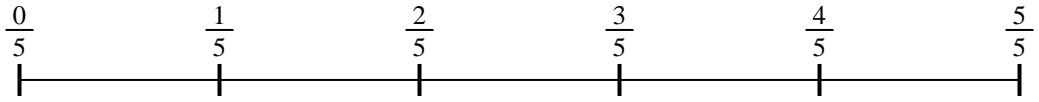

$^{4}/_{5} \div 4$

9)

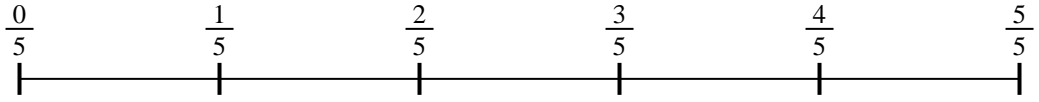

$^{3}/_{5} \div 4$

Respuestas

1. _____
2. _____
3. _____
4. _____
5. _____
6. _____
7. _____
8. _____
9. _____

1-9	89	78	67	56	44	33	22	11	0

Dividiendo con una recta numérica Nombre:

Usa la recta numérica para resolver cada problema. El primero ya está marcado como ejemplo.

1)

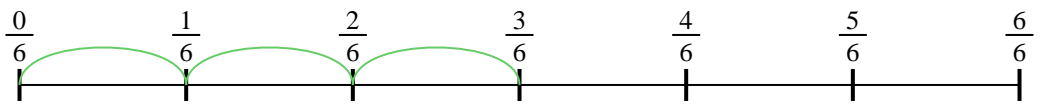

$\frac{3}{6} \div 3$

2)

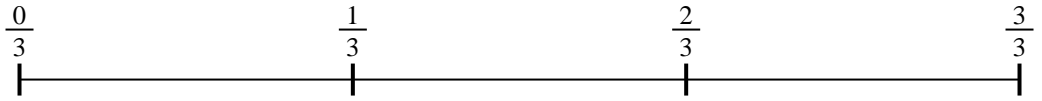

$\frac{2}{3} \div 6$

3)

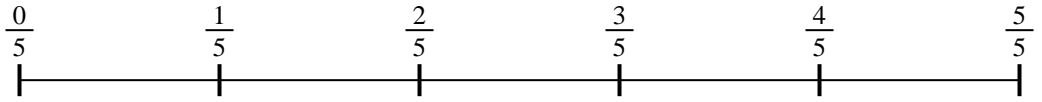

$\frac{4}{5} \div 6$

4)

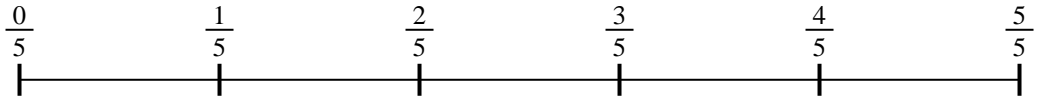

$\frac{2}{5} \div 2$

5)

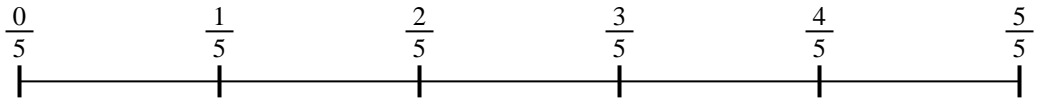

$\frac{3}{5} \div 5$

6)

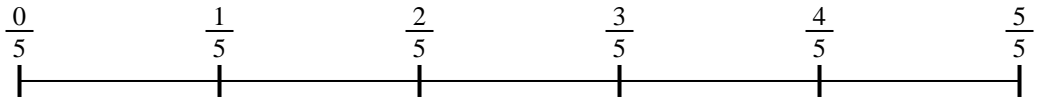

$\frac{4}{5} \div 4$

7)

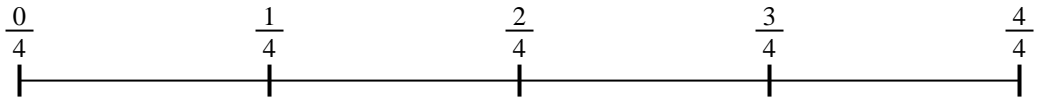

$\frac{2}{4} \div 5$

8)

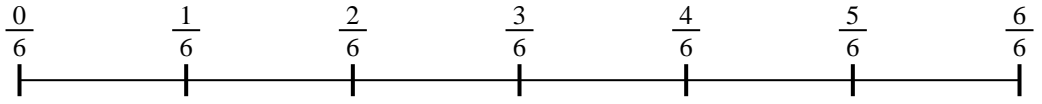

$\frac{3}{6} \div 4$

9)

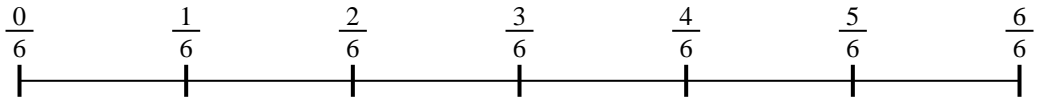

$\frac{3}{6} \div 6$

Respuestas

1. _____
2. _____
3. _____
4. _____
5. _____
6. _____
7. _____
8. _____
9. _____

1-9	89	78	67	56	44	33	22	11	0

Usa la recta numérica para resolver cada problema. El primero ya está marcado como ejemplo.

1)

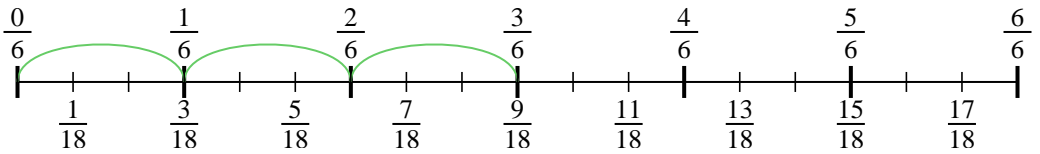

$\frac{3}{6} \div 3$

2)

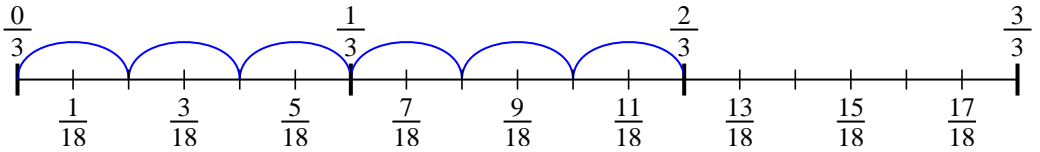

$\frac{2}{3} \div 6$

3)

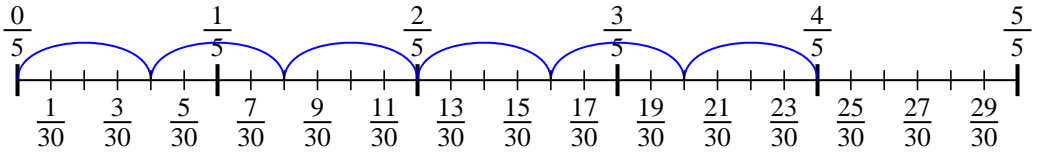

$\frac{4}{5} \div 6$

4)

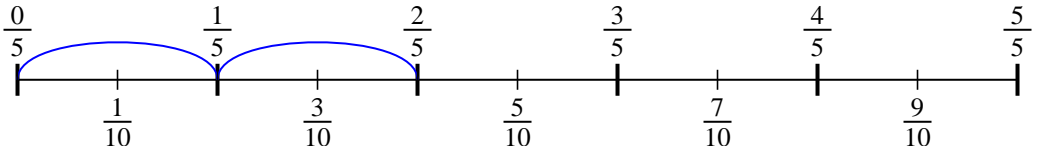

$\frac{2}{5} \div 2$

5)

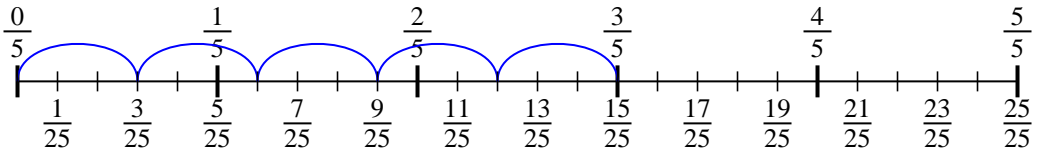

$\frac{3}{5} \div 5$

6)

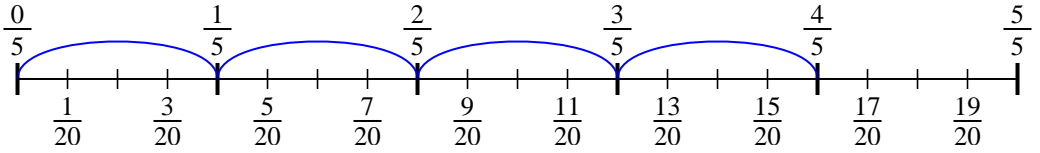

$\frac{4}{5} \div 4$

7)

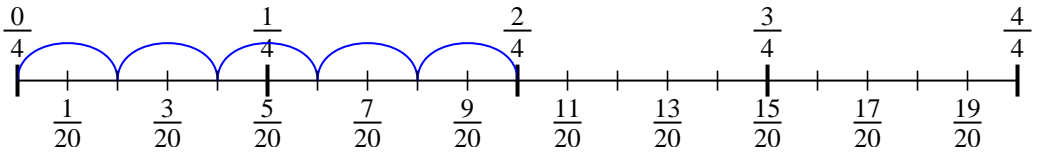

$\frac{2}{4} \div 5$

8)

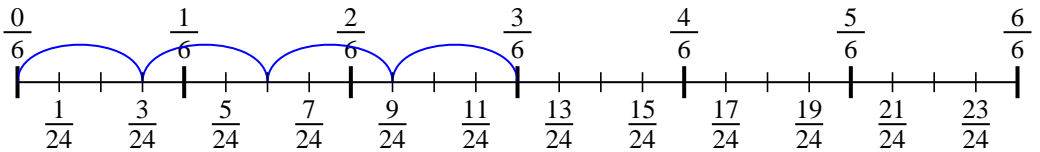

$\frac{3}{6} \div 4$

9)

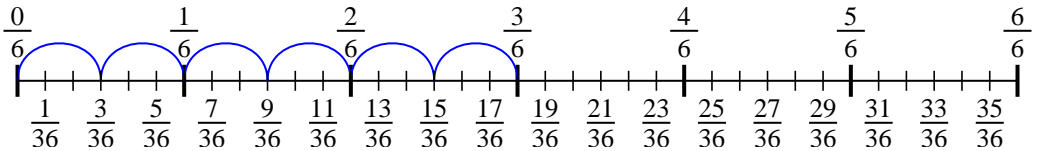

$\frac{3}{6} \div 6$

Respuestas

1. $\frac{3}{18}$
2. $\frac{2}{18}$
3. $\frac{4}{30}$
4. $\frac{2}{10}$
5. $\frac{3}{25}$
6. $\frac{4}{20}$
7. $\frac{2}{20}$
8. $\frac{3}{24}$
9. $\frac{3}{36}$

1-9	89	78	67	56	44	33	22	11	0

Dividiendo con una recta numérica Nombre:

Usa la recta numérica para resolver cada problema. El primero ya está marcado como ejemplo.

$^{3}/_{24}$	$^{2}/_{20}$	$^{4}/_{20}$	$^{2}/_{18}$
$^{2}/_{10}$	$^{3}/_{18}$	$^{4}/_{30}$	$^{3}/_{25}$
$^{3}/_{36}$			

1)

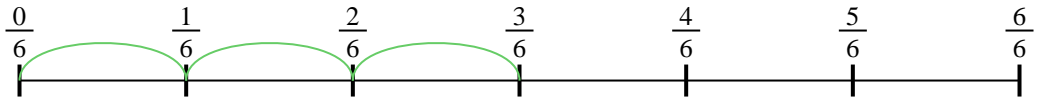

$^{3}/_{6} \div 3$

2)

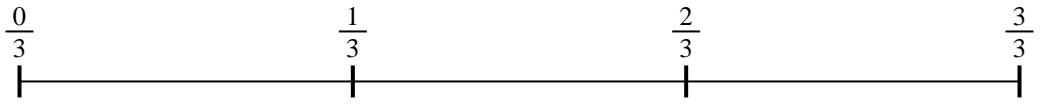

$^{2}/_{3} \div 6$

3)

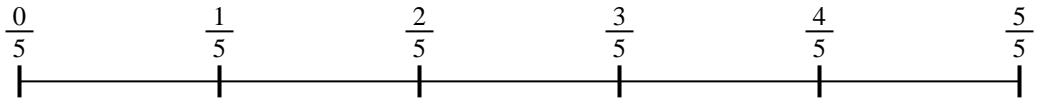

$^{4}/_{5} \div 6$

4)

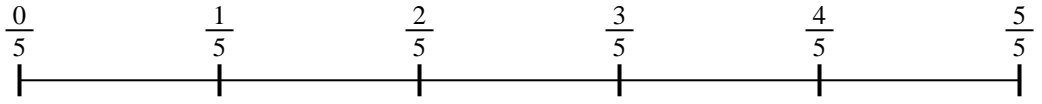

$^{2}/_{5} \div 2$

5)

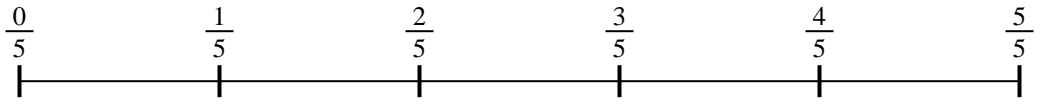

$^{3}/_{5} \div 5$

6)

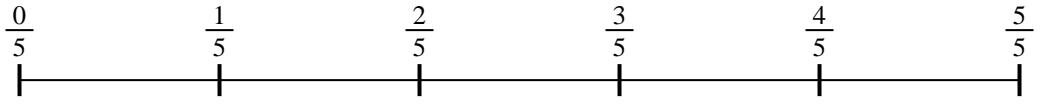

$^{4}/_{5} \div 4$

7)

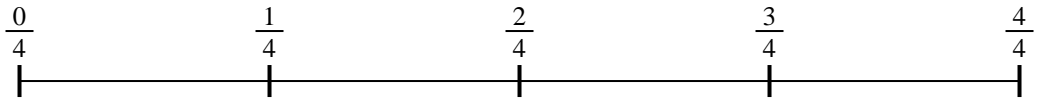

$^{2}/_{4} \div 5$

8)

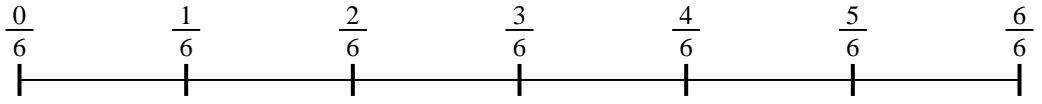

$^{3}/_{6} \div 4$

9)

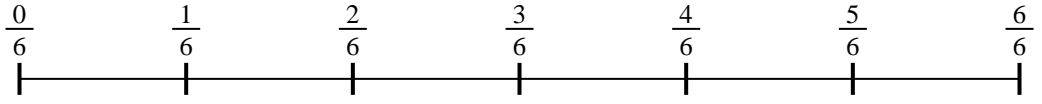

$^{3}/_{6} \div 6$

Respuestas

1. _____
2. _____
3. _____
4. _____
5. _____
6. _____
7. _____
8. _____
9. _____

1-9	89	78	67	56	44	33	22	11	0

Dividiendo con una recta numérica Nombre:

Usa la recta numérica para resolver cada problema. El primero ya está marcado como ejemplo.

1)

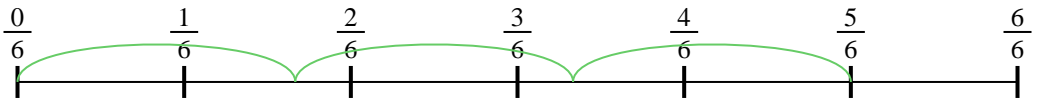

$\frac{5}{6} \div 3$

2)

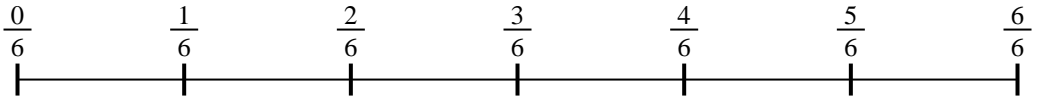

$\frac{5}{6} \div 6$

3)

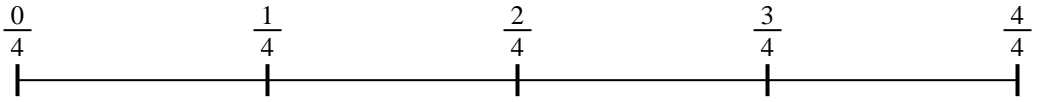

$\frac{3}{4} \div 5$

4)

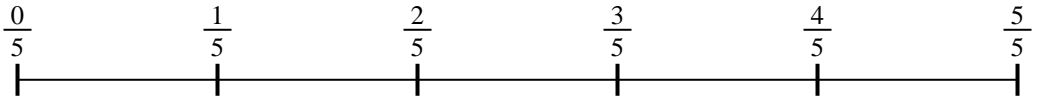

$\frac{4}{5} \div 2$

5)

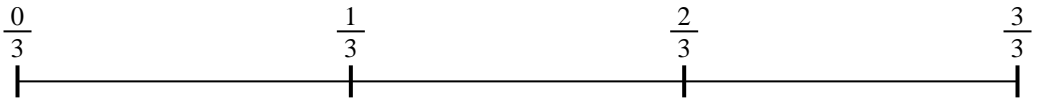

$\frac{2}{3} \div 5$

6)

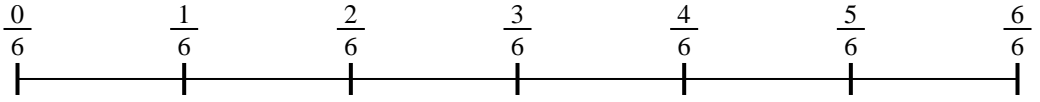

$\frac{5}{6} \div 5$

7)

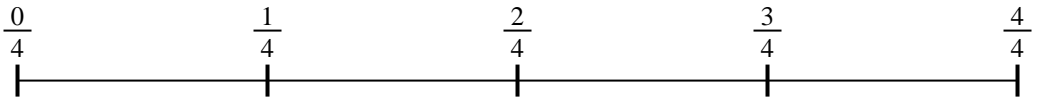

$\frac{3}{4} \div 3$

8)

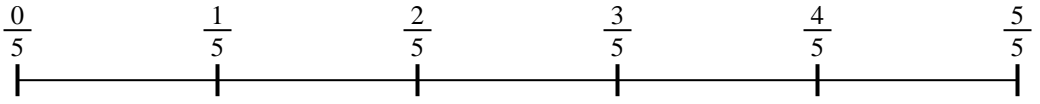

$\frac{3}{5} \div 4$

9)

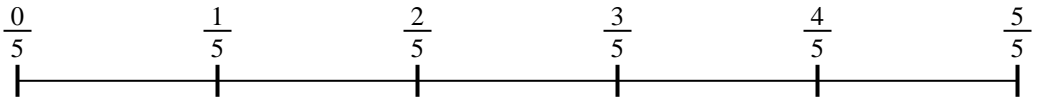

$\frac{4}{5} \div 3$

Respuestas

1. _____
2. _____
3. _____
4. _____
5. _____
6. _____
7. _____
8. _____
9. _____

1-9	89	78	67	56	44	33	22	11	0

Dividiendo con una recta numérica

Nombre: **Clave De Respuestas**

Usa la recta numérica para resolver cada problema. El primero ya está marcado como ejemplo.

1)

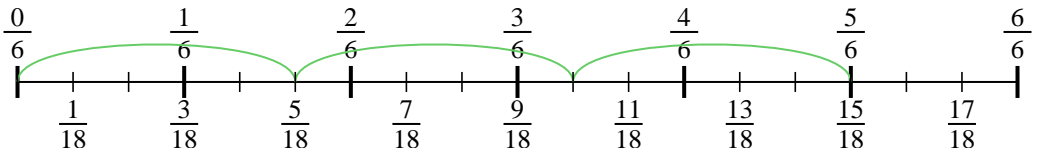

$\frac{5}{6} \div 3$

2)

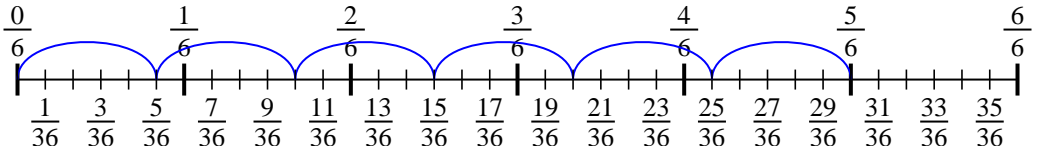

$\frac{5}{6} \div 6$

3)

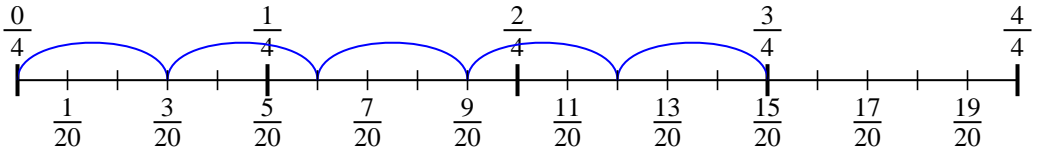

$\frac{3}{4} \div 5$

4)

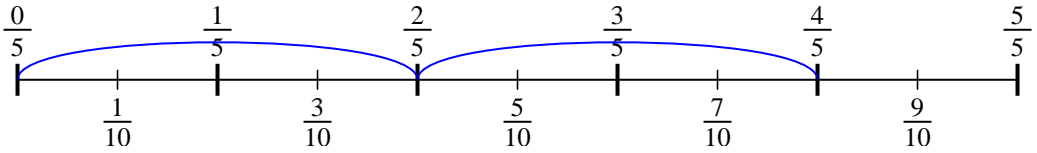

$\frac{4}{5} \div 2$

5)

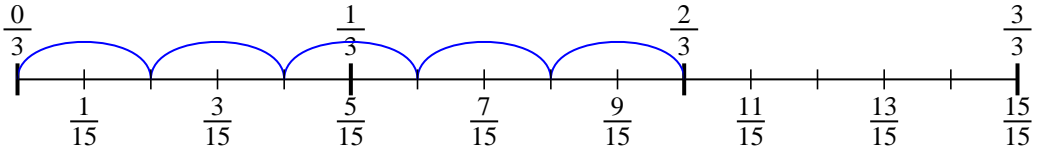

$\frac{2}{3} \div 5$

6)

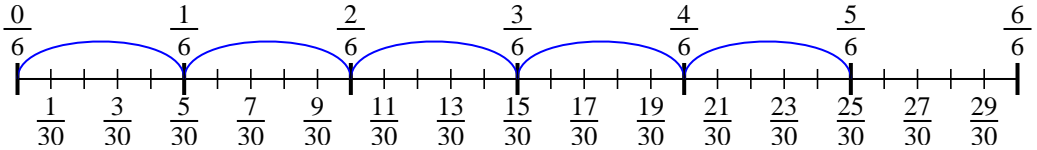

$\frac{5}{6} \div 5$

7)

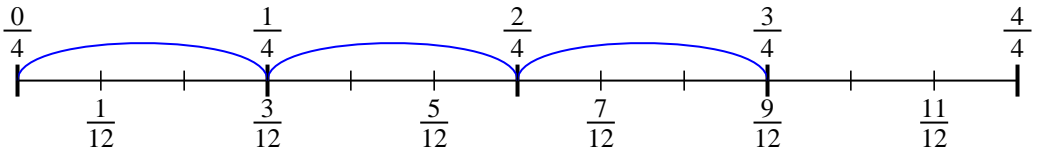

$\frac{3}{4} \div 3$

8)

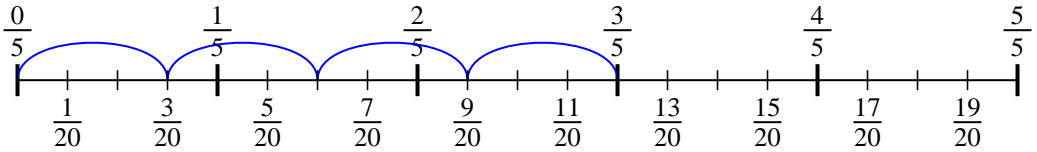

$\frac{3}{5} \div 4$

9)

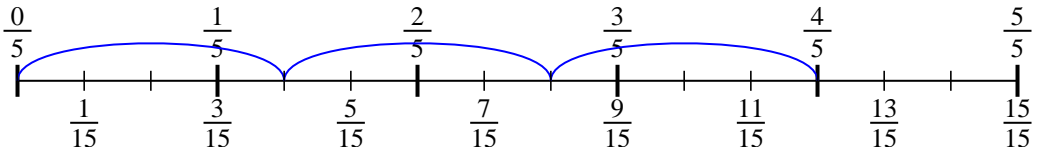

$\frac{4}{5} \div 3$

Respuestas

1. $\frac{5}{18}$
2. $\frac{5}{36}$
3. $\frac{3}{20}$
4. $\frac{4}{10}$
5. $\frac{2}{15}$
6. $\frac{5}{30}$
7. $\frac{3}{12}$
8. $\frac{3}{20}$
9. $\frac{4}{15}$

1-9	89	78	67	56	44	33	22	11	0

Dividiendo con una recta numérica Nombre:

Usa la recta numérica para resolver cada problema. El primero ya está marcado como ejemplo.

$^{3}/_{20}$	$^{4}/_{15}$	$^{4}/_{10}$	$^{5}/_{18}$
$^{5}/_{30}$	$^{3}/_{12}$	$^{5}/_{36}$	$^{3}/_{20}$
$^{2}/_{15}$			

Respuestas

1. _____
2. _____
3. _____
4. _____
5. _____
6. _____
7. _____
8. _____
9. _____

1)

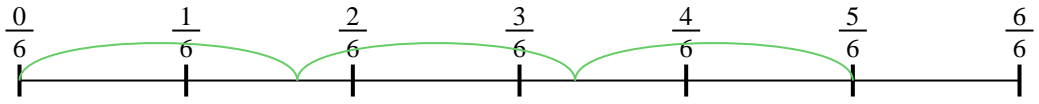

$^{5}/_{6} \div 3$

2)

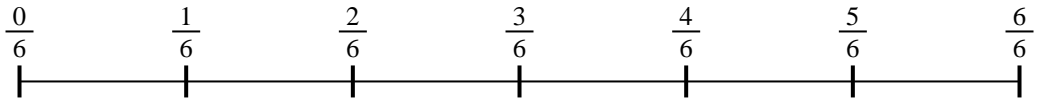

$^{5}/_{6} \div 6$

3)

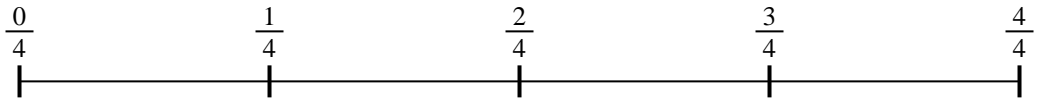

$^{3}/_{4} \div 5$

4)

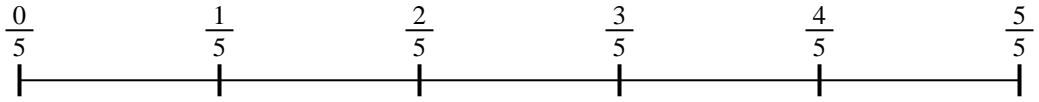

$^{4}/_{5} \div 2$

5)

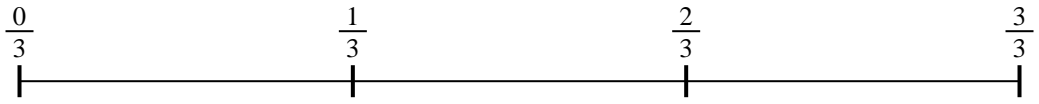

$^{2}/_{3} \div 5$

6)

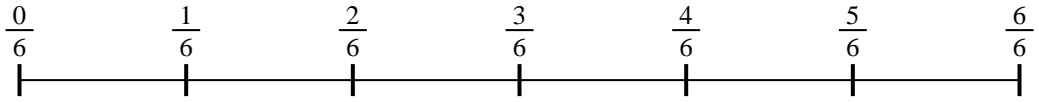

$^{5}/_{6} \div 5$

7)

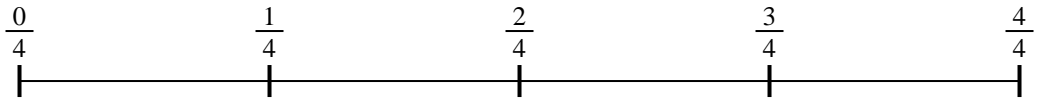

$^{3}/_{4} \div 3$

8)

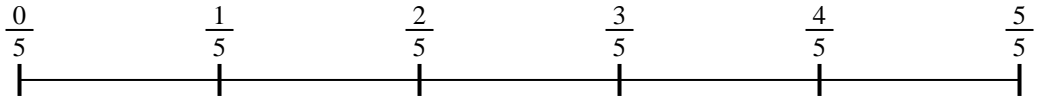

$^{3}/_{5} \div 4$

9)

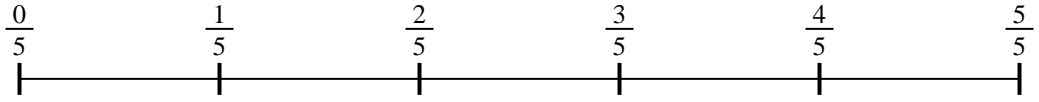

$^{4}/_{5} \div 3$

1-9	89	78	67	56	44	33	22	11	0