Dividiendo con una recta numérica Nombre:

Usa la recta numérica para resolver cada problema. El primero ya está marcado como ejemplo.

1)

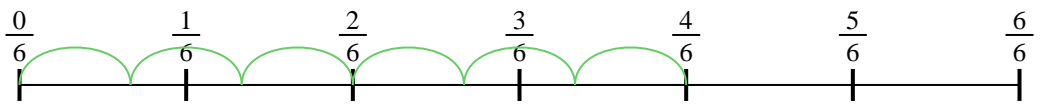

$\frac{4}{6} \div 6$

2)

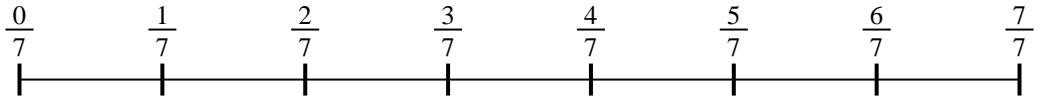

$\frac{4}{7} \div 5$

3)

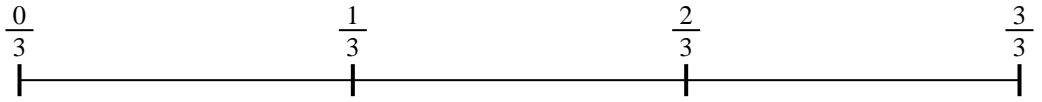

$\frac{2}{3} \div 3$

4)

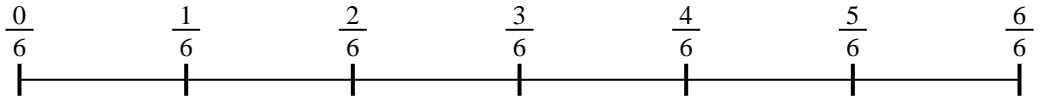

$\frac{2}{6} \div 2$

5)

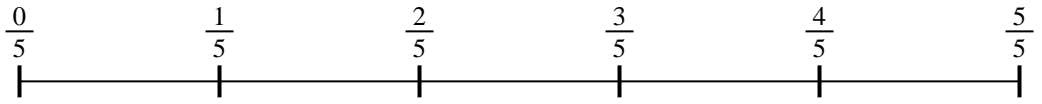

$\frac{4}{5} \div 3$

6)

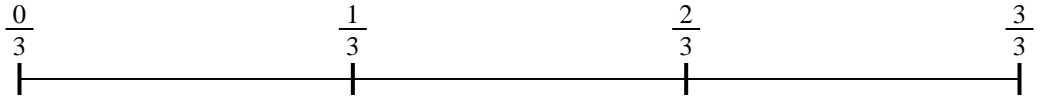

$\frac{2}{3} \div 4$

7)

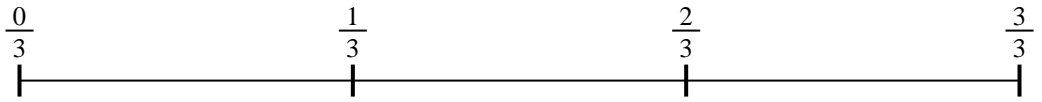

$\frac{2}{3} \div 5$

8)

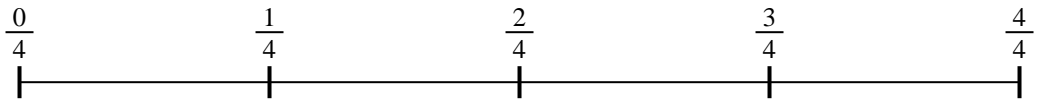

$\frac{2}{4} \div 6$

9)

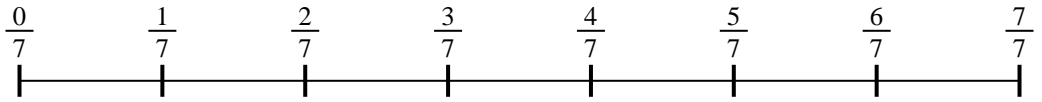

$\frac{6}{7} \div 5$

Respuestas

1. _____
2. _____
3. _____
4. _____
5. _____
6. _____
7. _____
8. _____
9. _____

1-9	89	78	67	56	44	33	22	11	0

Dividiendo con una recta numérica

Nombre: **Clave De Respuestas**

Usa la recta numérica para resolver cada problema. El primero ya está marcado como ejemplo.

1)

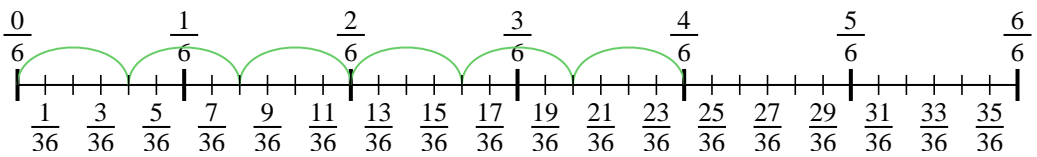

$\frac{4}{6} \div 6$

2)

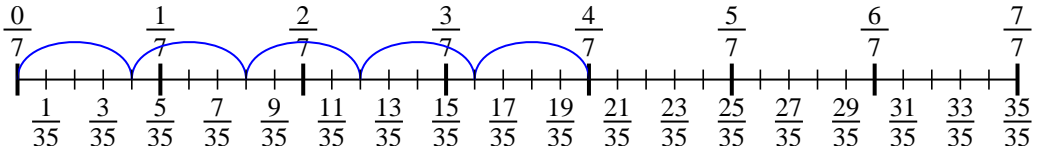

$\frac{4}{7} \div 5$

3)

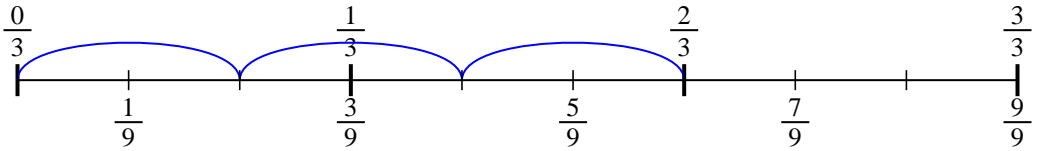

$\frac{2}{3} \div 3$

4)

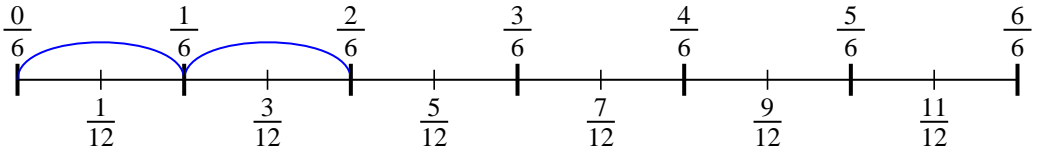

$\frac{2}{6} \div 2$

5)

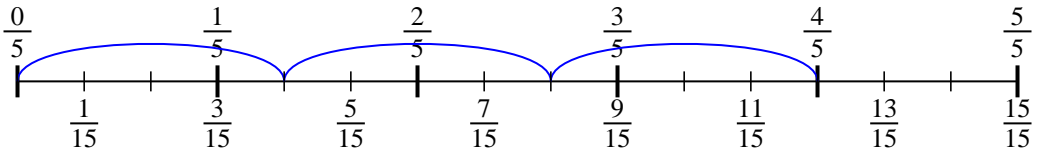

$\frac{4}{5} \div 3$

6)

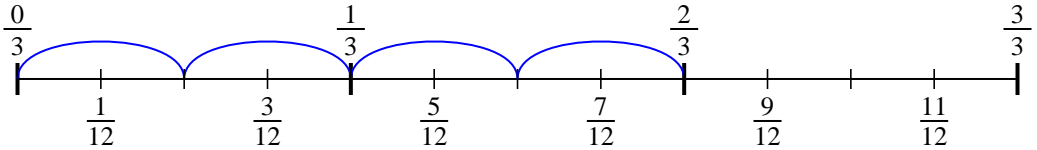

$\frac{2}{3} \div 4$

7)

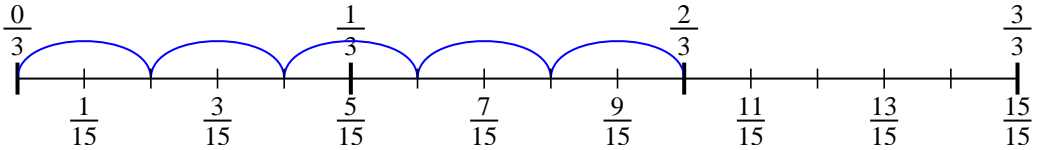

$\frac{2}{3} \div 5$

8)

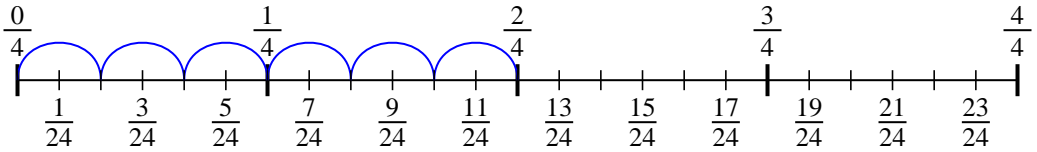

$\frac{2}{4} \div 6$

9)

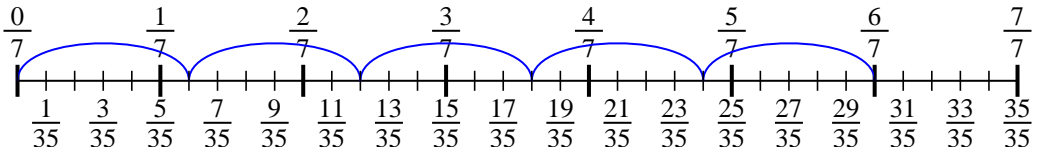

$\frac{6}{7} \div 5$

Respuestas

1. $\frac{4}{36}$
2. $\frac{4}{35}$
3. $\frac{2}{9}$
4. $\frac{2}{12}$
5. $\frac{4}{15}$
6. $\frac{2}{12}$
7. $\frac{2}{15}$
8. $\frac{2}{24}$
9. $\frac{6}{35}$

1-9	89	78	67	56	44	33	22	11	0

Dividiendo con una recta numérica Nombre:

Usa la recta numérica para resolver cada problema. El primero ya está marcado como ejemplo.

$^{4}/_{35}$	$^{2}/_{9}$	$^{2}/_{12}$	$^{2}/_{12}$
$^{2}/_{24}$	$^{2}/_{15}$	$^{6}/_{35}$	$^{4}/_{36}$
$^{4}/_{15}$			

Respuestas

1. _____
2. _____
3. _____
4. _____
5. _____
6. _____
7. _____
8. _____
9. _____

1)

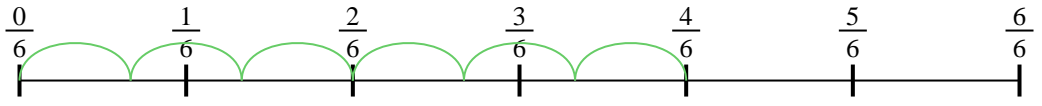

$^{4}/_{6} \div 6$

2)

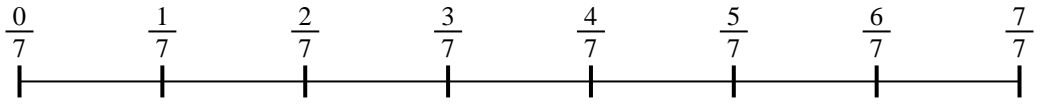

$^{4}/_{7} \div 5$

3)

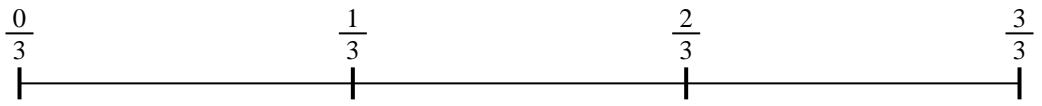

$^{2}/_{3} \div 3$

4)

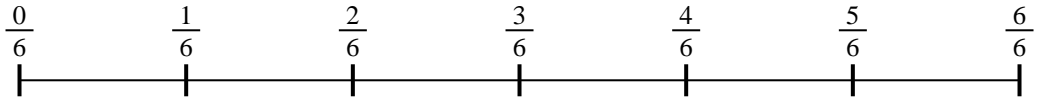

$^{2}/_{6} \div 2$

5)

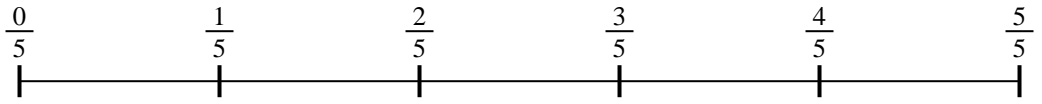

$^{4}/_{5} \div 3$

6)

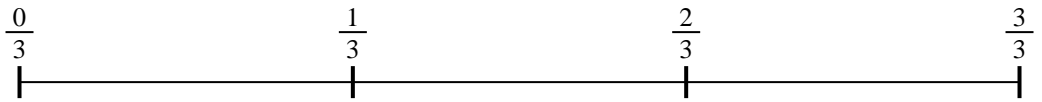

$^{2}/_{3} \div 4$

7)

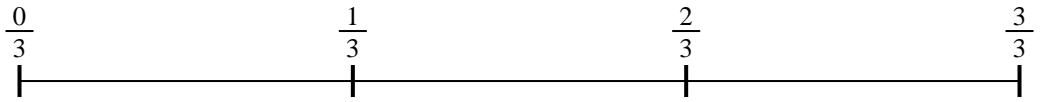

$^{2}/_{3} \div 5$

8)

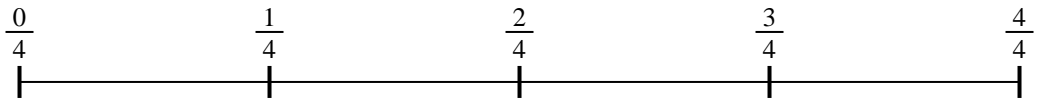

$^{2}/_{4} \div 6$

9)

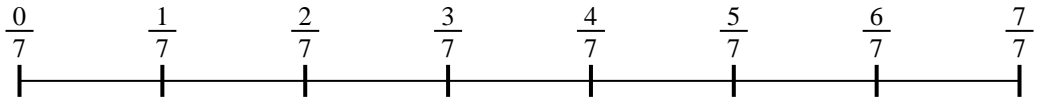

$^{6}/_{7} \div 5$