Dividiendo Fracciones en una Recta Numérica

Nombre:

Usa la línea numérica para resolver cada problema. El primero ya está hecho como ejemplo

1)

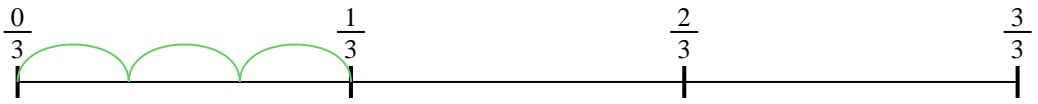

$\frac{1}{3} \div 3$

2)

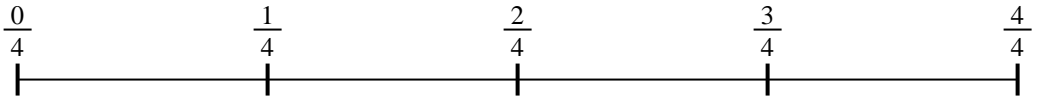

$\frac{1}{4} \div 2$

3)

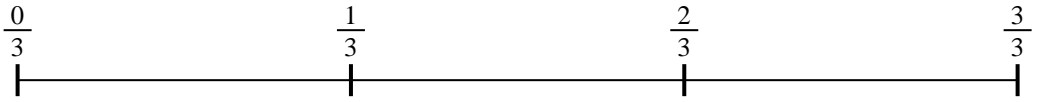

$\frac{1}{3} \div 6$

4)

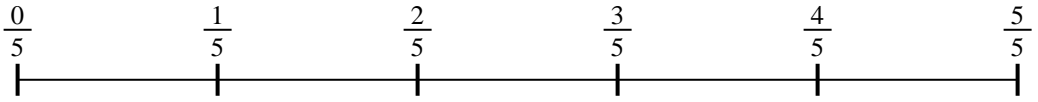

$\frac{1}{5} \div 5$

5)

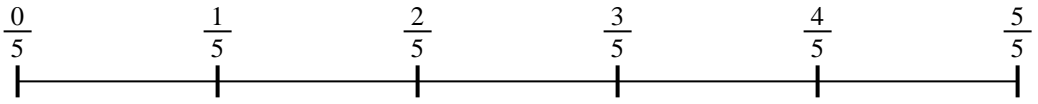

$\frac{1}{5} \div 3$

6)

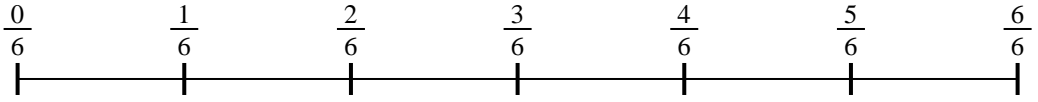

$\frac{1}{6} \div 5$

7)

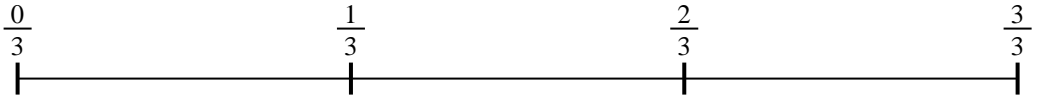

$\frac{1}{3} \div 4$

8)

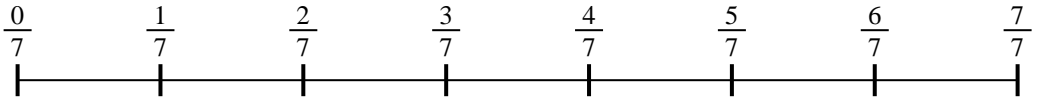

$\frac{1}{7} \div 2$

9)

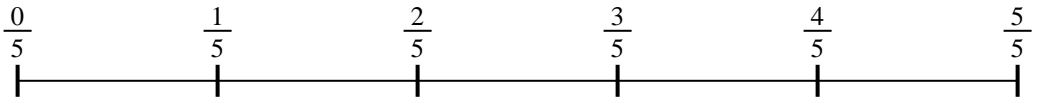

$\frac{1}{5} \div 2$

Respuestas

1. _____
2. _____
3. _____
4. _____
5. _____
6. _____
7. _____
8. _____
9. _____

1-9	89	78	67	56	44	33	22	11	0

Dividiendo Fracciones en una Recta Numérica Nombre: **Clave De Respuestas**

Usa la línea numérica para resolver cada problema. El primero ya está hecho como ejemplo

1)

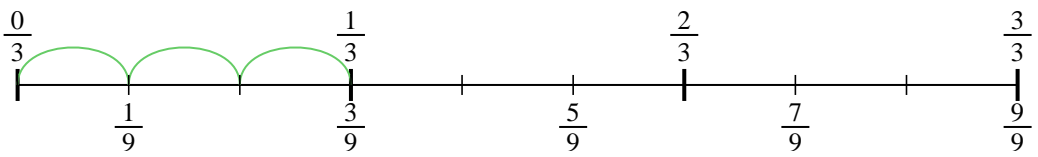

$\frac{1}{3} \div 3$

2)

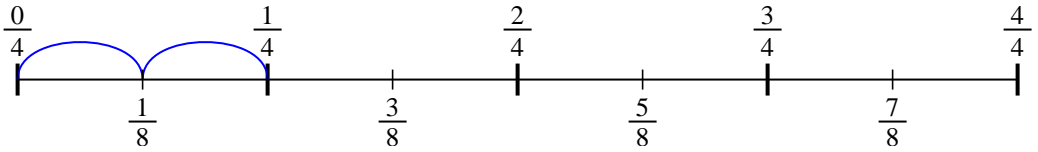

$\frac{1}{4} \div 2$

3)

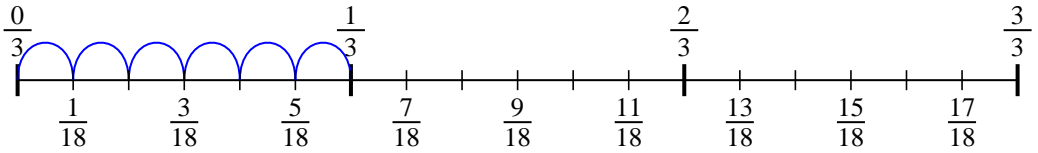

$\frac{1}{3} \div 6$

4)

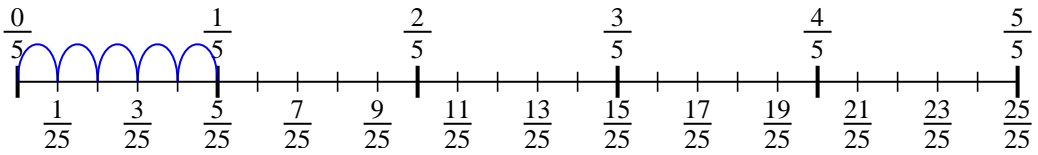

$\frac{1}{5} \div 5$

5)

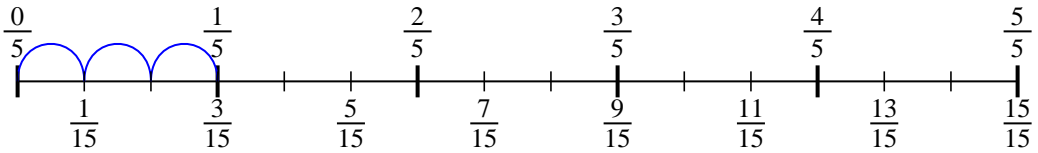

$\frac{1}{5} \div 3$

6)

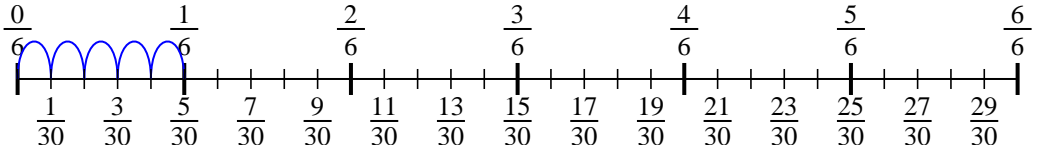

$\frac{1}{6} \div 5$

7)

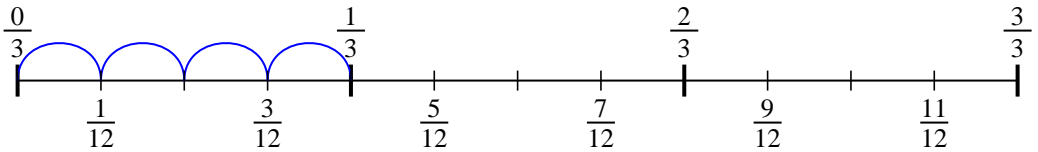

$\frac{1}{3} \div 4$

8)

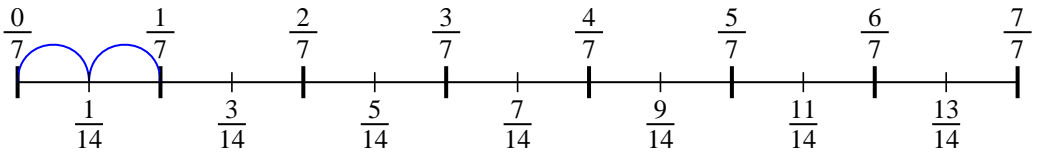

$\frac{1}{7} \div 2$

9)

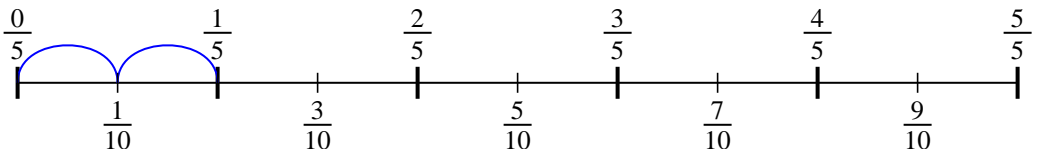

$\frac{1}{5} \div 2$

Respuestas

1. $\frac{1}{9}$
2. $\frac{1}{8}$
3. $\frac{1}{18}$
4. $\frac{1}{25}$
5. $\frac{1}{15}$
6. $\frac{1}{30}$
7. $\frac{1}{12}$
8. $\frac{1}{14}$
9. $\frac{1}{10}$

1-9	89	78	67	56	44	33	22	11	0

Dividiendo Fracciones en una Recta Numérica Nombre:

Usa la línea numérica para resolver cada problema. El primero ya está hecho como ejemplo

$1/14$	$1/9$	$1/30$	$1/10$
$1/18$	$1/8$	$1/25$	$1/15$
$1/12$			

1)

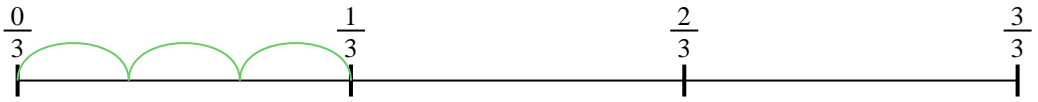

$1/3 \div 3$

2)

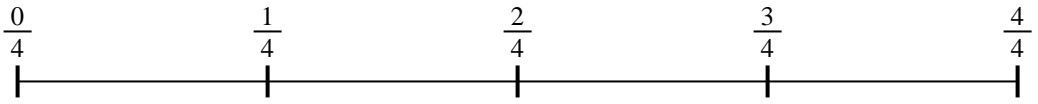

$1/4 \div 2$

3)

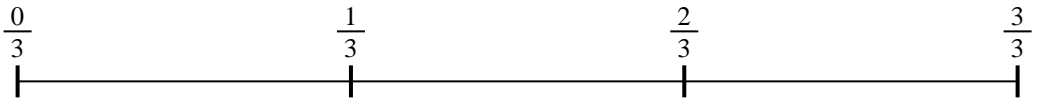

$1/3 \div 6$

4)

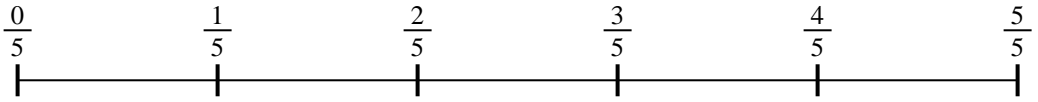

$1/5 \div 5$

5)

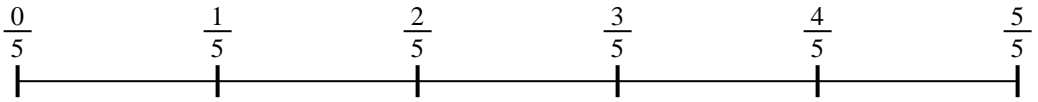

$1/5 \div 3$

6)

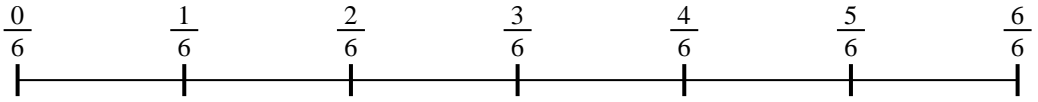

$1/6 \div 5$

7)

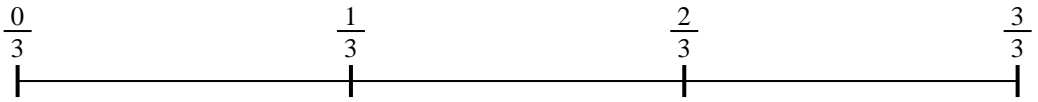

$1/3 \div 4$

8)

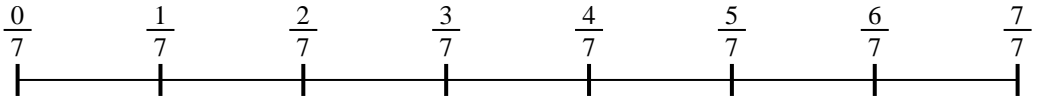

$1/7 \div 2$

9)

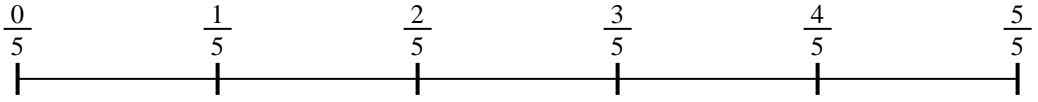

$1/5 \div 2$

Respuestas

1. _____
2. _____
3. _____
4. _____
5. _____
6. _____
7. _____
8. _____
9. _____

1-9	89	78	67	56	44	33	22	11	0

Dividiendo Fracciones en una Recta Numérica

Nombre:

Usa la línea numérica para resolver cada problema. El primero ya está hecho como ejemplo

1)

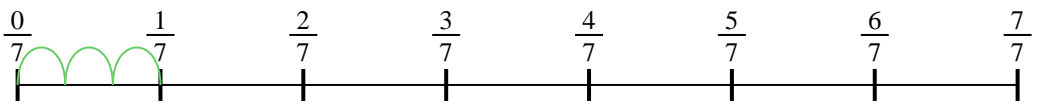

$\frac{1}{7} \div 3$

2)

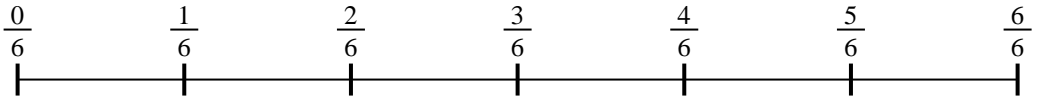

$\frac{1}{6} \div 5$

3)

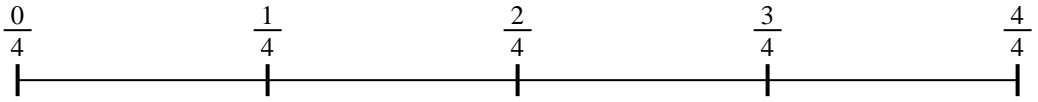

$\frac{1}{4} \div 3$

4)

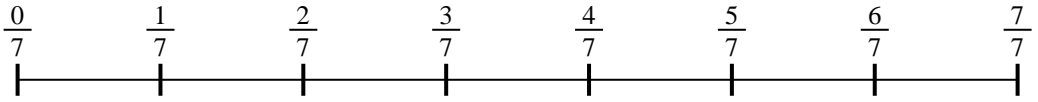

$\frac{1}{7} \div 2$

5)

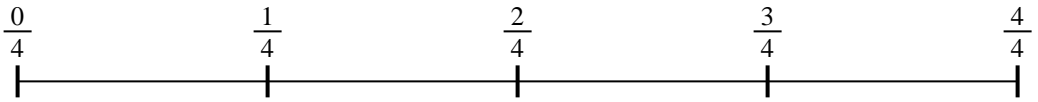

$\frac{1}{4} \div 5$

6)

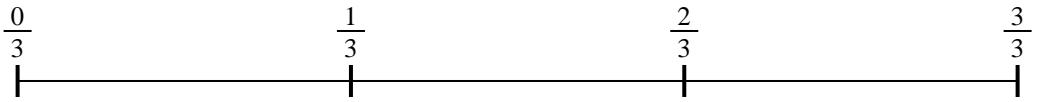

$\frac{1}{3} \div 6$

7)

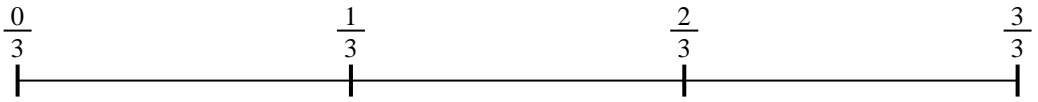

$\frac{1}{3} \div 4$

8)

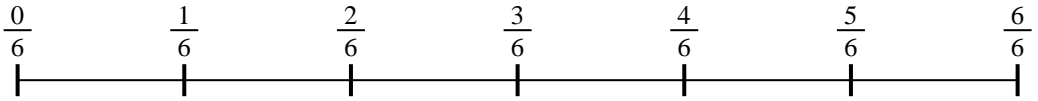

$\frac{1}{6} \div 3$

9)

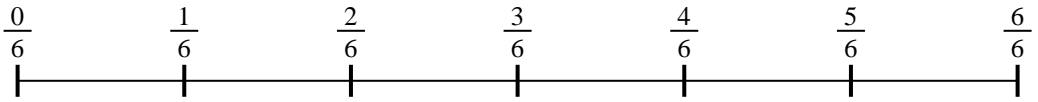

$\frac{1}{6} \div 2$

Respuestas

1. _____
2. _____
3. _____
4. _____
5. _____
6. _____
7. _____
8. _____
9. _____

1-9	89	78	67	56	44	33	22	11	0

Dividiendo Fracciones en una Recta Numérica

Nombre: **Clave De Respuestas**

Usa la línea numérica para resolver cada problema. El primero ya está hecho como ejemplo

1)

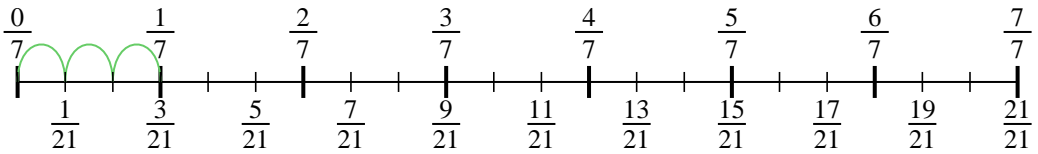

$\frac{1}{7} \div 3$

2)

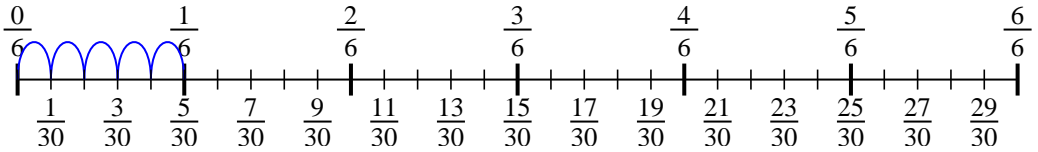

$\frac{1}{6} \div 5$

3)

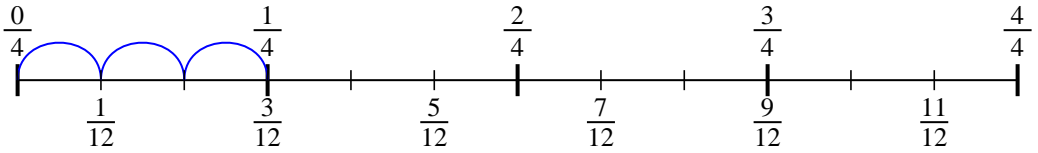

$\frac{1}{4} \div 3$

4)

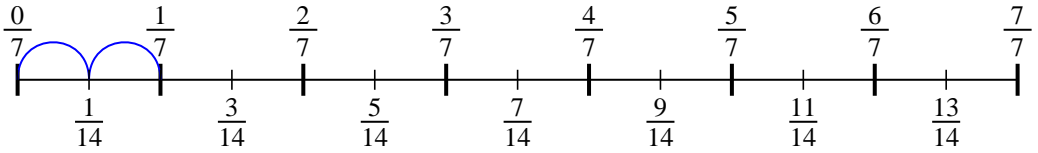

$\frac{1}{7} \div 2$

5)

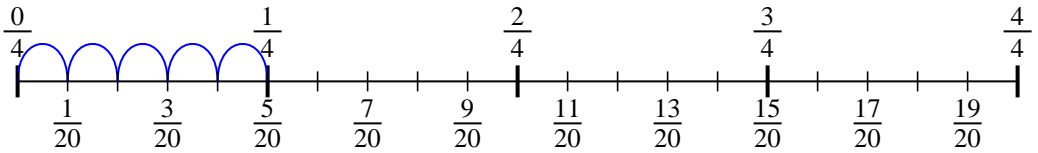

$\frac{1}{4} \div 5$

6)

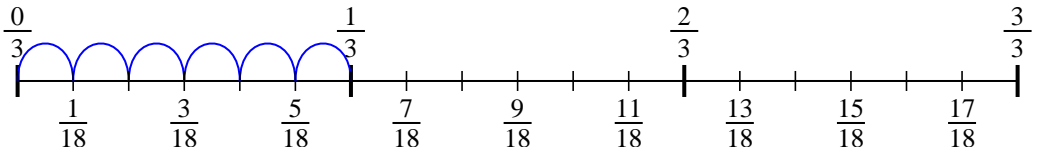

$\frac{1}{3} \div 6$

7)

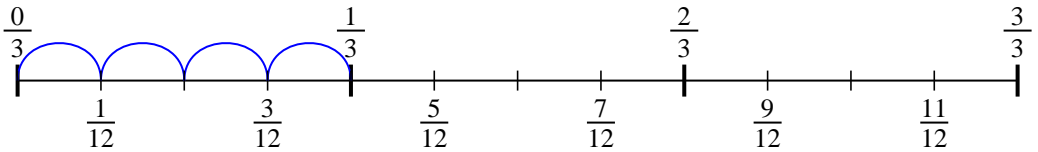

$\frac{1}{3} \div 4$

8)

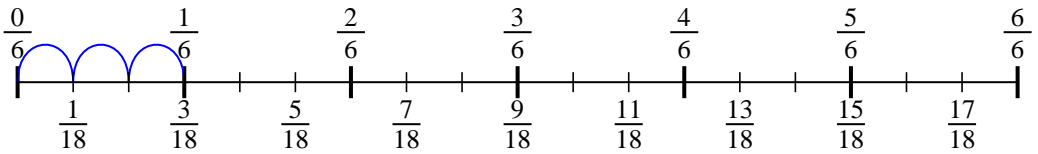

$\frac{1}{6} \div 3$

9)

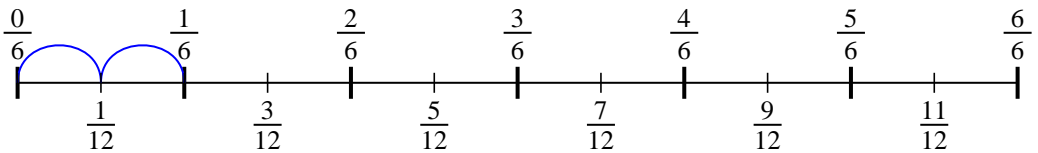

$\frac{1}{6} \div 2$

Respuestas

1. $\frac{1}{21}$
2. $\frac{1}{30}$
3. $\frac{1}{12}$
4. $\frac{1}{14}$
5. $\frac{1}{20}$
6. $\frac{1}{18}$
7. $\frac{1}{12}$
8. $\frac{1}{18}$
9. $\frac{1}{12}$

1-9	89	78	67	56	44	33	22	11	0

Dividiendo Fracciones en una Recta Numérica Nombre:

Usa la línea numérica para resolver cada problema. El primero ya está hecho como ejemplo

$1/30$	$1/12$	$1/12$	$1/20$
$1/21$	$1/18$	$1/18$	$1/12$
$1/14$			

1)

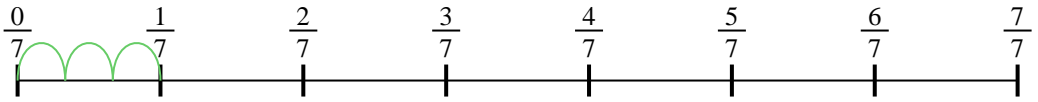

$1/7 \div 3$

2)

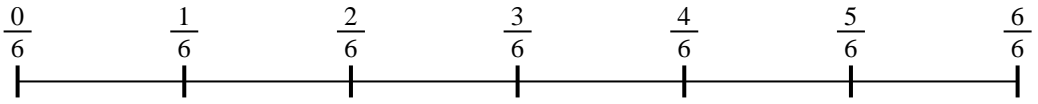

$1/6 \div 5$

3)

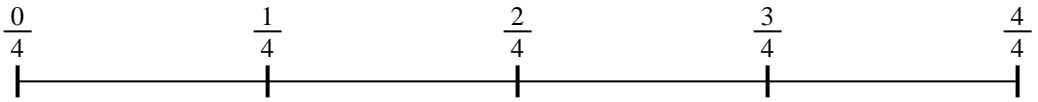

$1/4 \div 3$

4)

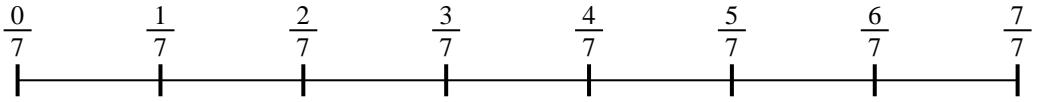

$1/7 \div 2$

5)

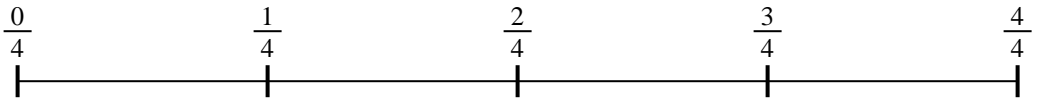

$1/4 \div 5$

6)

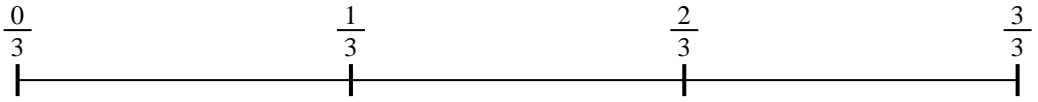

$1/3 \div 6$

7)

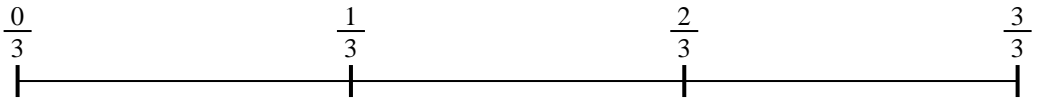

$1/3 \div 4$

8)

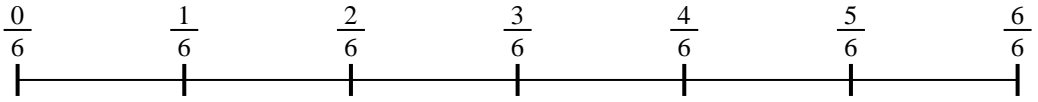

$1/6 \div 3$

9)

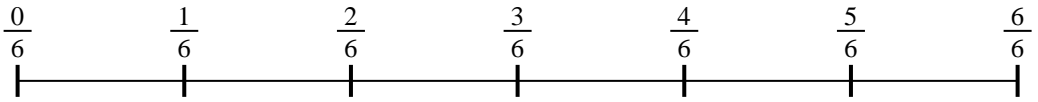

$1/6 \div 2$

Respuestas

1. _____
2. _____
3. _____
4. _____
5. _____
6. _____
7. _____
8. _____
9. _____

1-9	89	78	67	56	44	33	22	11	0

Dividiendo Fracciones en una Recta Numérica Nombre:

Usa la línea numérica para resolver cada problema. El primero ya está hecho como ejemplo

1)

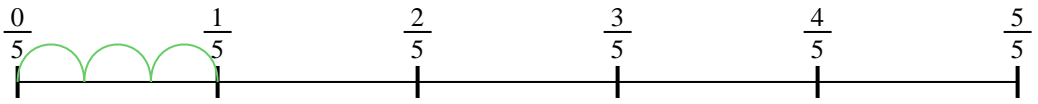

$\frac{1}{5} \div 3$

2)

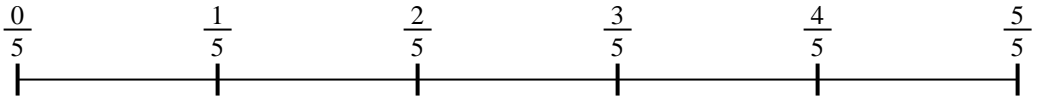

$\frac{1}{5} \div 2$

3)

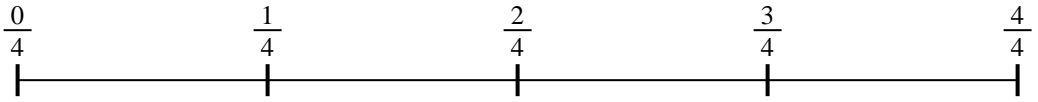

$\frac{1}{4} \div 3$

4)

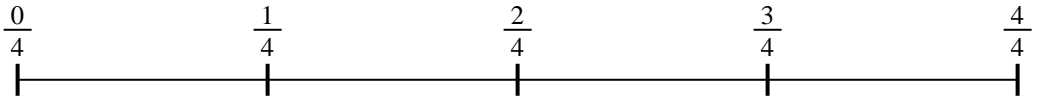

$\frac{1}{4} \div 4$

5)

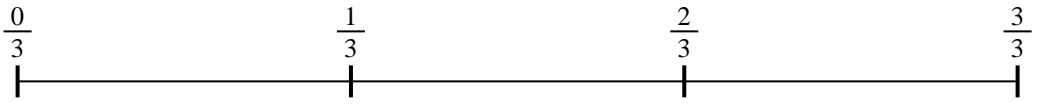

$\frac{1}{3} \div 4$

6)

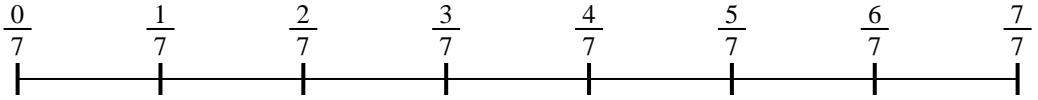

$\frac{1}{7} \div 6$

7)

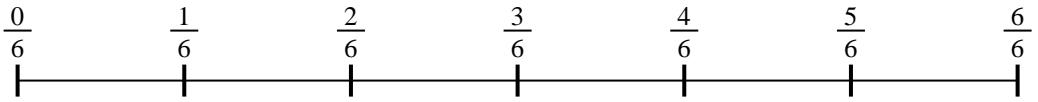

$\frac{1}{6} \div 4$

8)

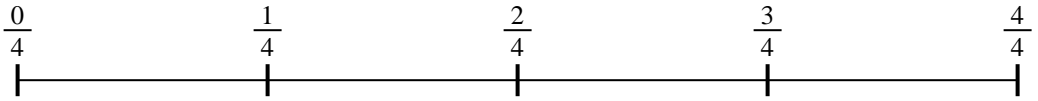

$\frac{1}{4} \div 6$

9)

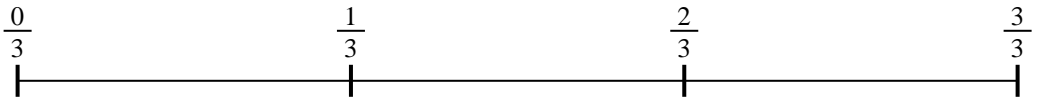

$\frac{1}{3} \div 2$

Respuestas

1. _____
2. _____
3. _____
4. _____
5. _____
6. _____
7. _____
8. _____
9. _____

1-9	89	78	67	56	44	33	22	11	0

Usa la línea numérica para resolver cada problema. El primero ya está hecho como ejemplo

1)

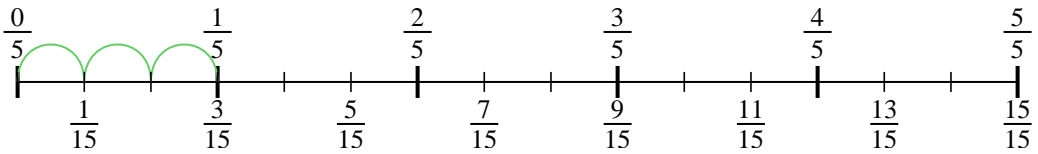

$\frac{1}{5} \div 3$

2)

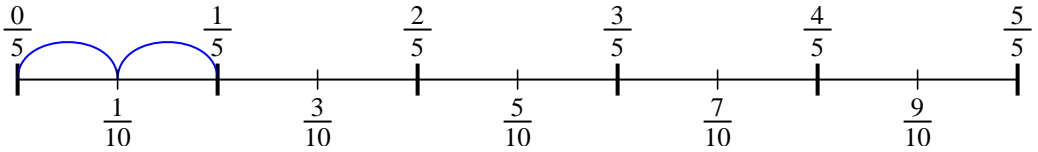

$\frac{1}{5} \div 2$

3)

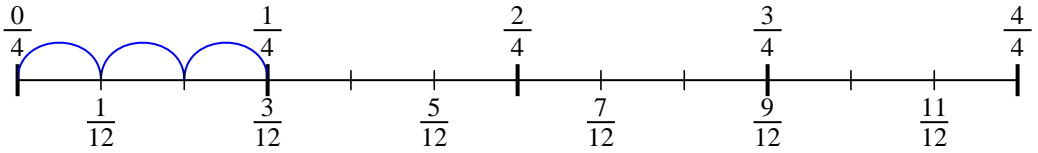

$\frac{1}{4} \div 3$

4)

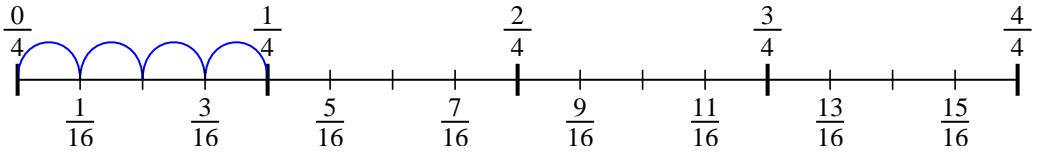

$\frac{1}{4} \div 4$

5)

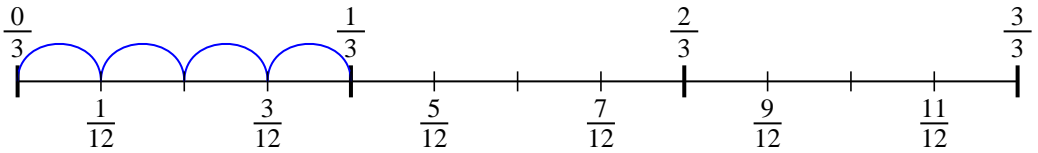

$\frac{1}{3} \div 4$

6)

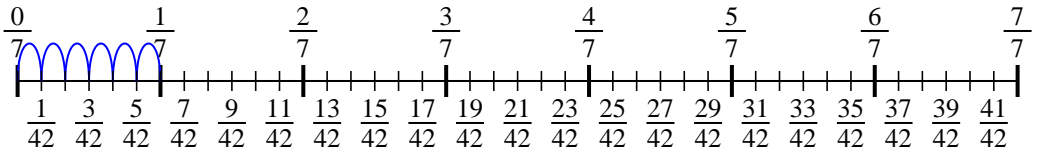

$\frac{1}{7} \div 6$

7)

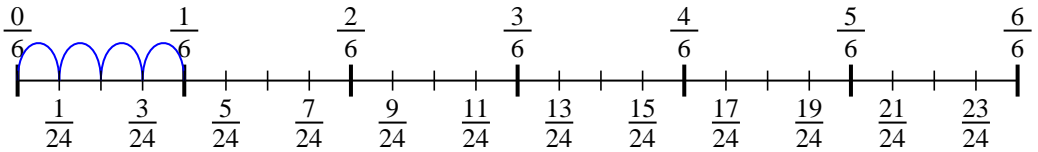

$\frac{1}{6} \div 4$

8)

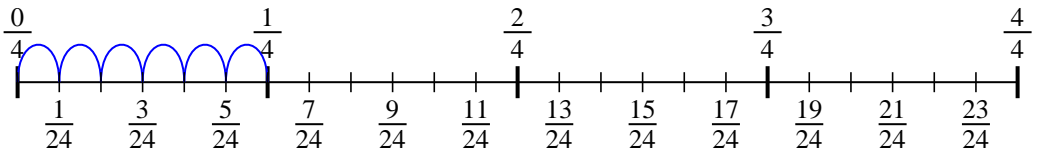

$\frac{1}{4} \div 6$

9)

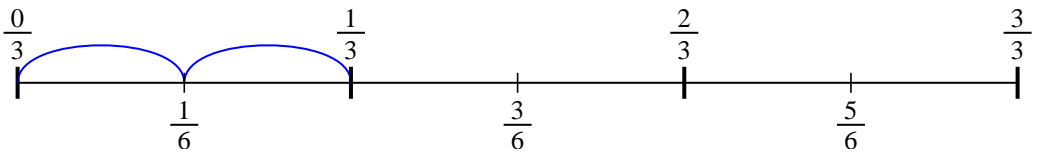

$\frac{1}{3} \div 2$

Respuestas

1. $\frac{1}{15}$
2. $\frac{1}{10}$
3. $\frac{1}{12}$
4. $\frac{1}{16}$
5. $\frac{1}{12}$
6. $\frac{1}{42}$
7. $\frac{1}{24}$
8. $\frac{1}{24}$
9. $\frac{1}{6}$

1-9	89	78	67	56	44	33	22	11	0

Dividiendo Fracciones en una Recta Numérica Nombre:

Usa la línea numérica para resolver cada problema. El primero ya está hecho como ejemplo

$1/16$	$1/15$	$1/12$	$1/42$
$1/12$	$1/10$	$1/24$	$1/6$
$1/24$			

1)

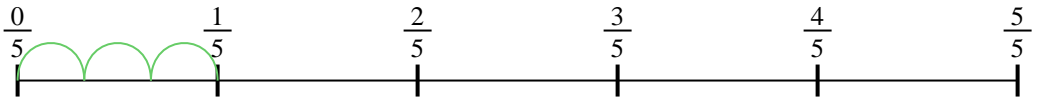

$1/5 \div 3$

2)

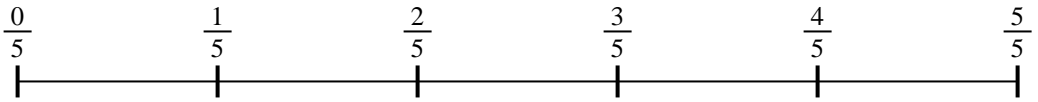

$1/5 \div 2$

3)

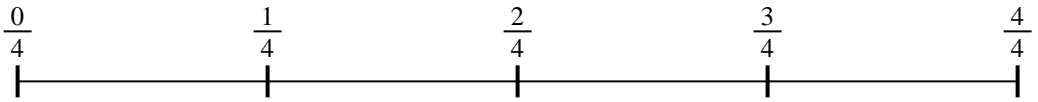

$1/4 \div 3$

4)

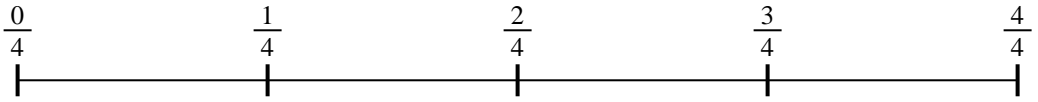

$1/4 \div 4$

5)

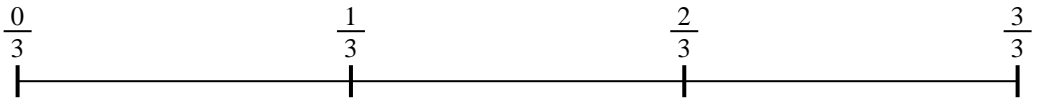

$1/3 \div 4$

6)

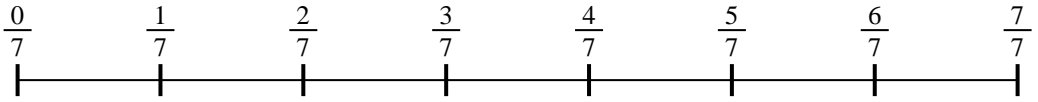

$1/7 \div 6$

7)

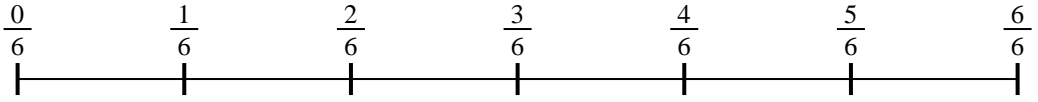

$1/6 \div 4$

8)

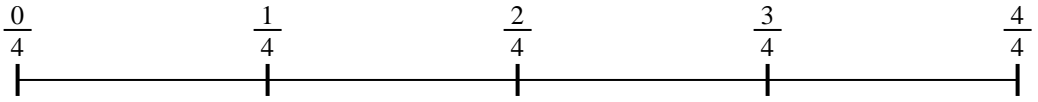

$1/4 \div 6$

9)

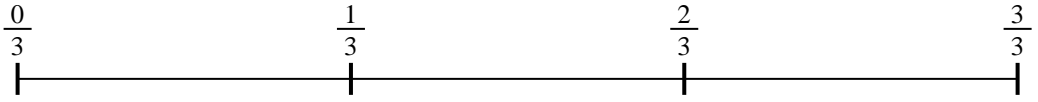

$1/3 \div 2$

Respuestas

1. _____
2. _____
3. _____
4. _____
5. _____
6. _____
7. _____
8. _____
9. _____

1-9	89	78	67	56	44	33	22	11	0

Dividiendo Fracciones en una Recta Numérica Nombre:

Usa la línea numérica para resolver cada problema. El primero ya está hecho como ejemplo

1)

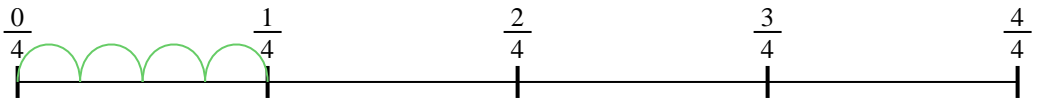

$\frac{1}{4} \div 4$

2)

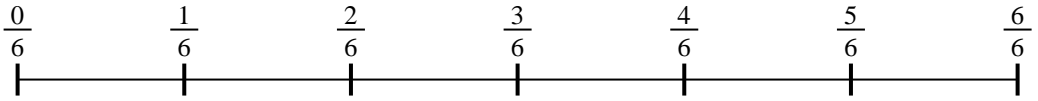

$\frac{1}{6} \div 3$

3)

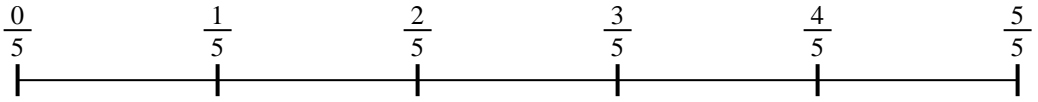

$\frac{1}{5} \div 4$

4)

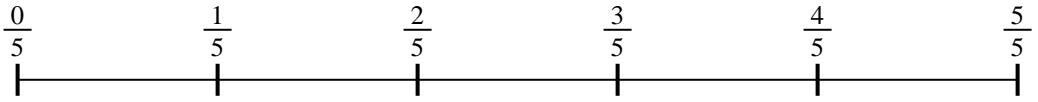

$\frac{1}{5} \div 6$

5)

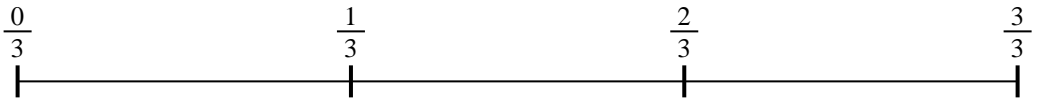

$\frac{1}{3} \div 3$

6)

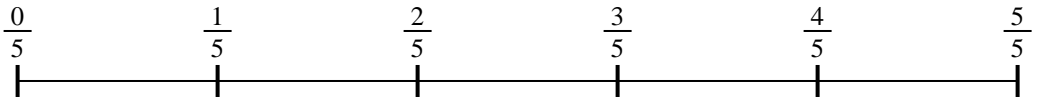

$\frac{1}{5} \div 5$

7)

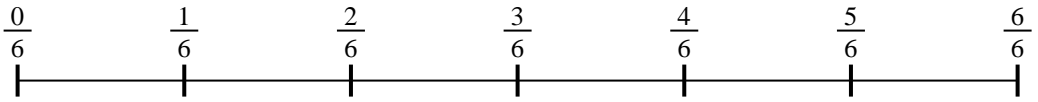

$\frac{1}{6} \div 4$

8)

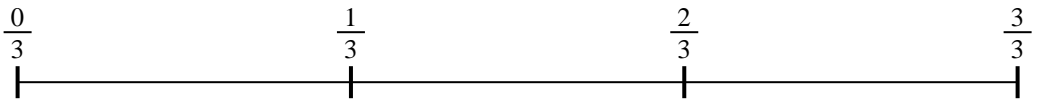

$\frac{1}{3} \div 5$

9)

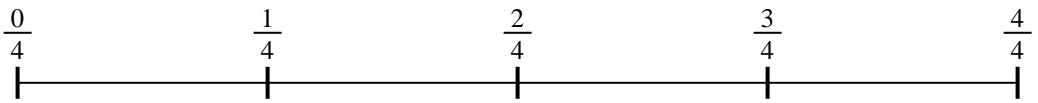

$\frac{1}{4} \div 6$

Respuestas

1. _____
2. _____
3. _____
4. _____
5. _____
6. _____
7. _____
8. _____
9. _____

1-9	89	78	67	56	44	33	22	11	0

Dividiendo Fracciones en una Recta Numérica Nombre: **Clave De Respuestas**

Usa la línea numérica para resolver cada problema. El primero ya está hecho como ejemplo

1)

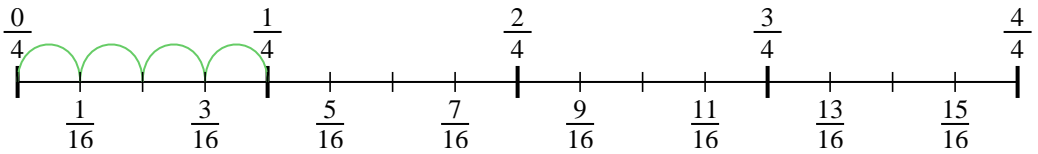

$\frac{1}{4} \div 4$

2)

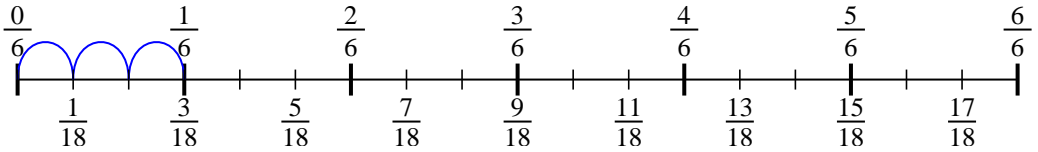

$\frac{1}{6} \div 3$

3)

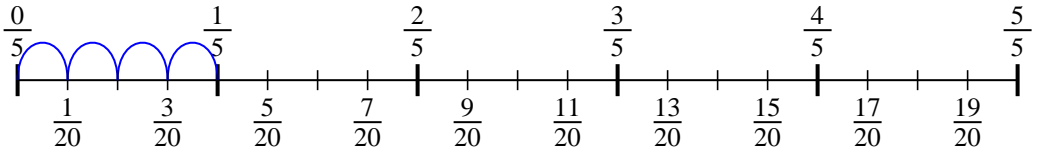

$\frac{1}{5} \div 4$

4)

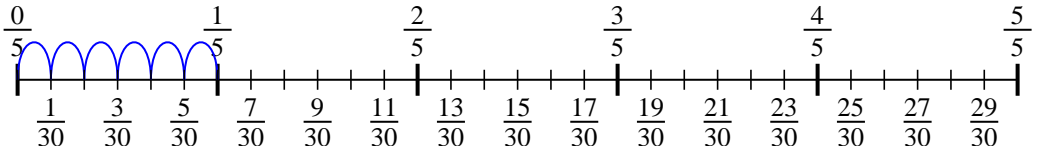

$\frac{1}{5} \div 6$

5)

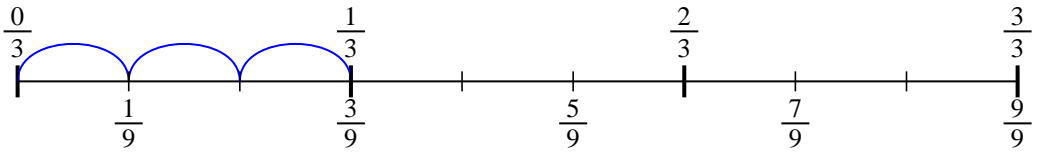

$\frac{1}{3} \div 3$

6)

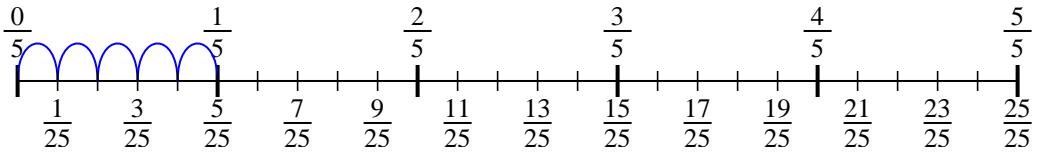

$\frac{1}{5} \div 5$

7)

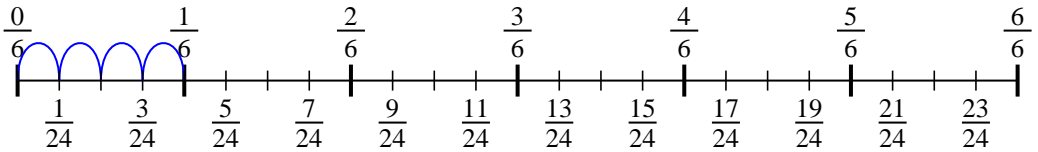

$\frac{1}{6} \div 4$

8)

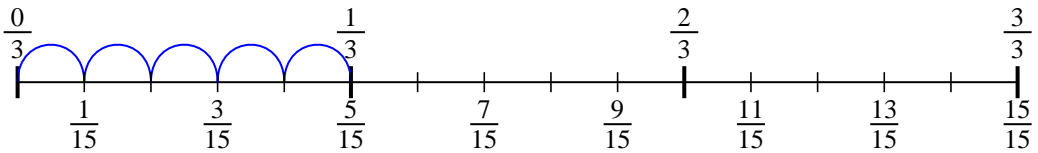

$\frac{1}{3} \div 5$

9)

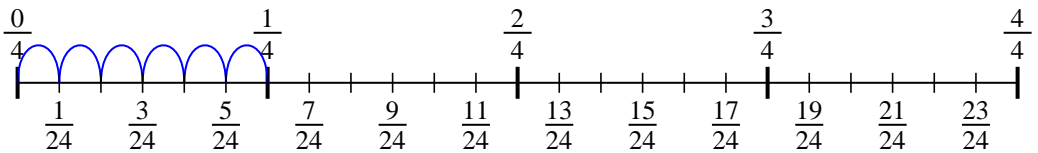

$\frac{1}{4} \div 6$

Respuestas

1. $\frac{1}{16}$
2. $\frac{1}{18}$
3. $\frac{1}{20}$
4. $\frac{1}{30}$
5. $\frac{1}{9}$
6. $\frac{1}{25}$
7. $\frac{1}{24}$
8. $\frac{1}{15}$
9. $\frac{1}{24}$

1-9	89	78	67	56	44	33	22	11	0

Dividiendo Fracciones en una Recta Numérica Nombre:

Usa la línea numérica para resolver cada problema. El primero ya está hecho como ejemplo

$1/30$	$1/9$	$1/20$	$1/24$
$1/25$	$1/24$	$1/18$	$1/16$
$1/15$			

1)

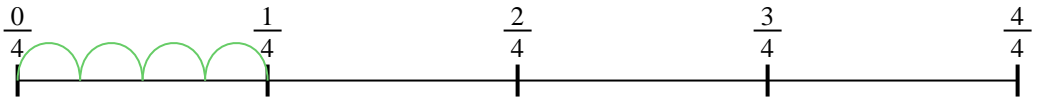

$1/4 \div 4$

2)

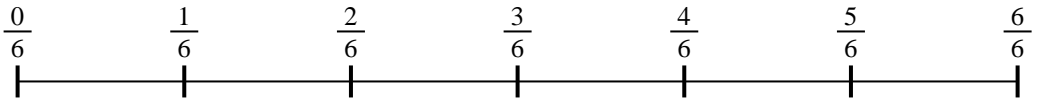

$1/6 \div 3$

3)

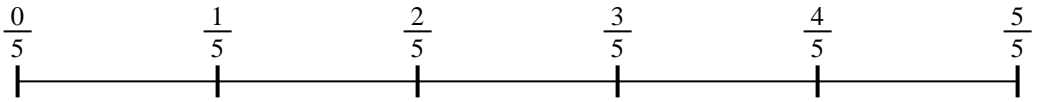

$1/5 \div 4$

4)

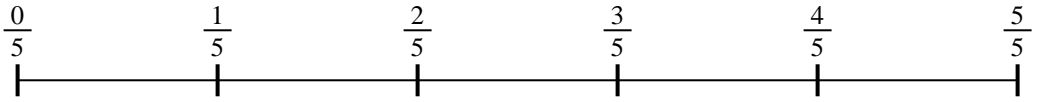

$1/5 \div 6$

5)

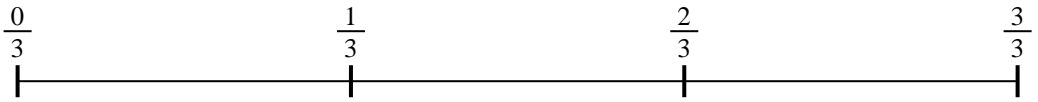

$1/3 \div 3$

6)

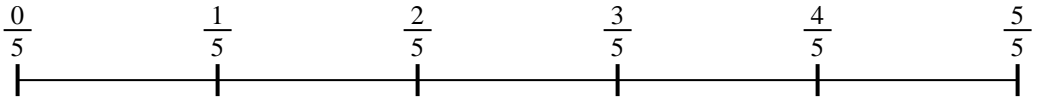

$1/5 \div 5$

7)

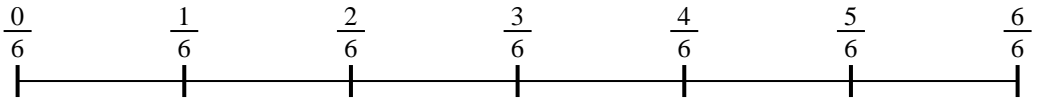

$1/6 \div 4$

8)

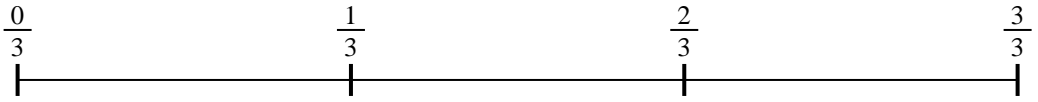

$1/3 \div 5$

9)

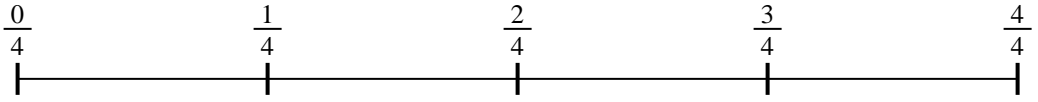

$1/4 \div 6$

Respuestas

1. _____
2. _____
3. _____
4. _____
5. _____
6. _____
7. _____
8. _____
9. _____

1-9	89	78	67	56	44	33	22	11	0

Dividiendo Fracciones en una Recta Numérica Nombre:

Usa la línea numérica para resolver cada problema. El primero ya está hecho como ejemplo

1)

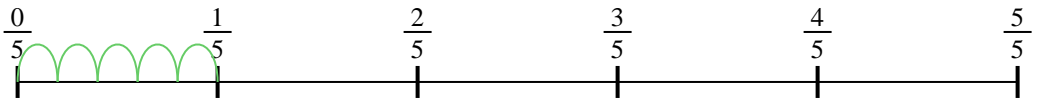

$\frac{1}{5} \div 5$

2)

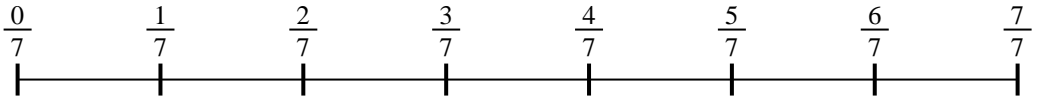

$\frac{1}{7} \div 3$

3)

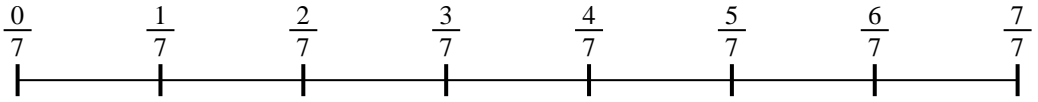

$\frac{1}{7} \div 2$

4)

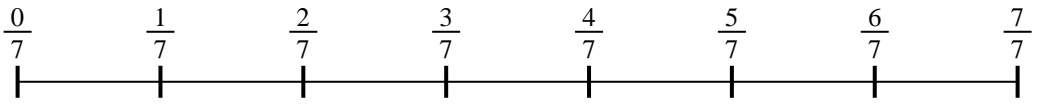

$\frac{1}{7} \div 5$

5)

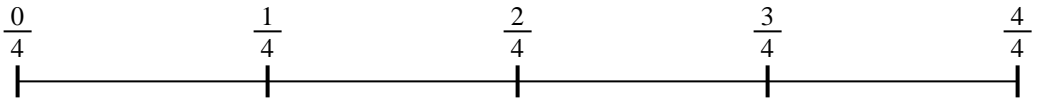

$\frac{1}{4} \div 6$

6)

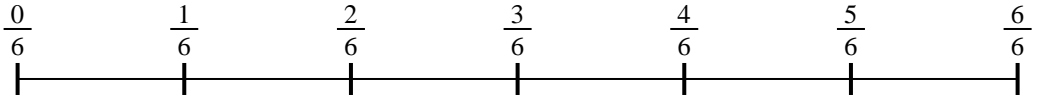

$\frac{1}{6} \div 3$

7)

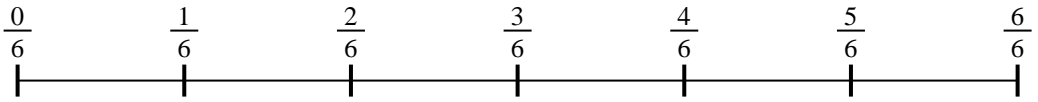

$\frac{1}{6} \div 4$

8)

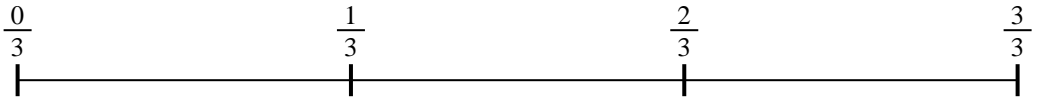

$\frac{1}{3} \div 6$

9)

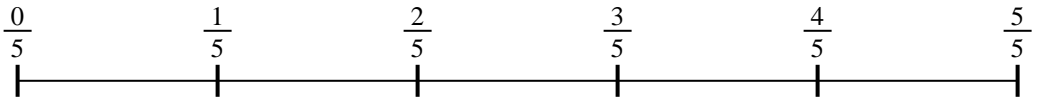

$\frac{1}{5} \div 2$

Respuestas

1. _____
2. _____
3. _____
4. _____
5. _____
6. _____
7. _____
8. _____
9. _____

1-9	89	78	67	56	44	33	22	11	0

Dividiendo Fracciones en una Recta Numérica

Nombre: **Clave De Respuestas**

Usa la línea numérica para resolver cada problema. El primero ya está hecho como ejemplo

1)

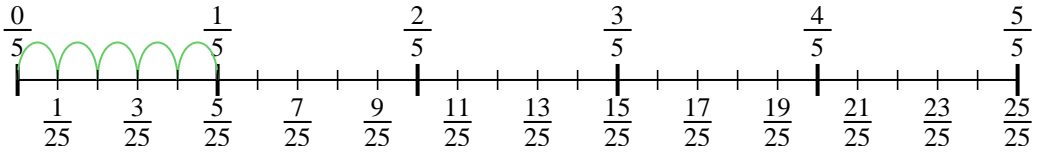

$\frac{1}{5} \div 5$

2)

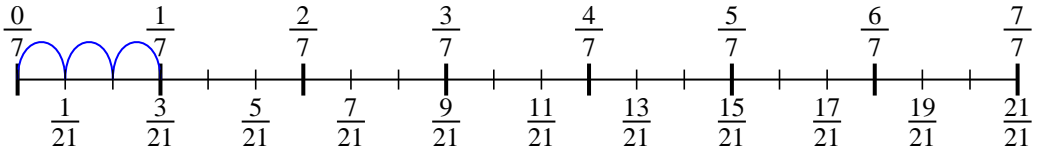

$\frac{1}{7} \div 3$

3)

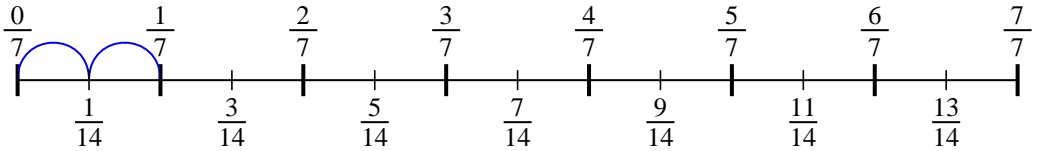

$\frac{1}{7} \div 2$

4)

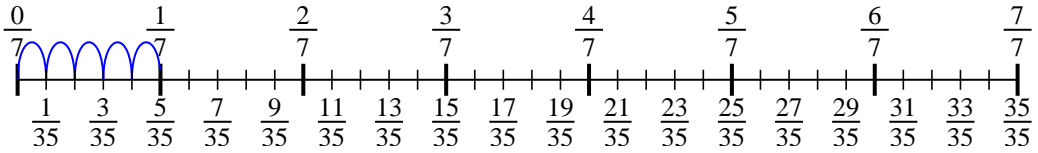

$\frac{1}{7} \div 5$

5)

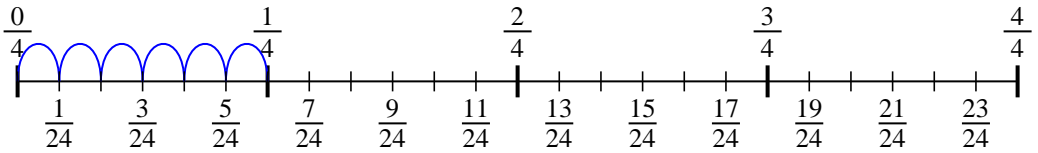

$\frac{1}{4} \div 6$

6)

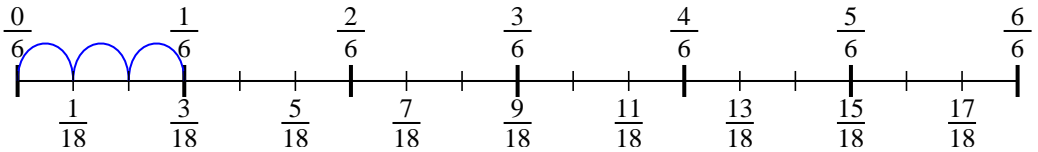

$\frac{1}{6} \div 3$

7)

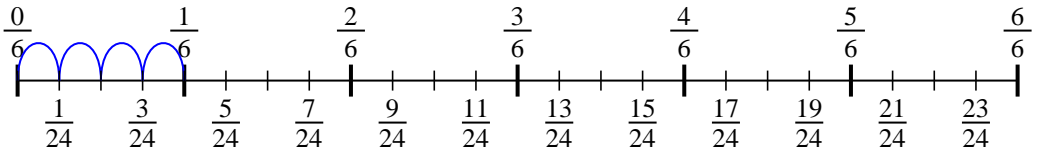

$\frac{1}{6} \div 4$

8)

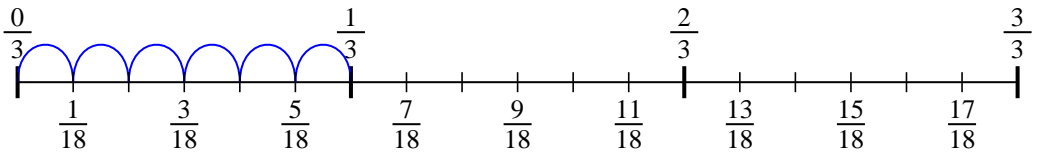

$\frac{1}{3} \div 6$

9)

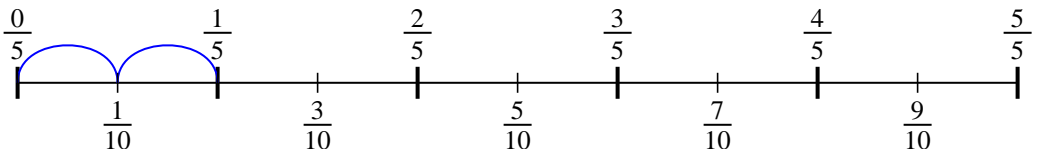

$\frac{1}{5} \div 2$

Respuestas

1. $\frac{1}{25}$
2. $\frac{1}{21}$
3. $\frac{1}{14}$
4. $\frac{1}{35}$
5. $\frac{1}{24}$
6. $\frac{1}{18}$
7. $\frac{1}{24}$
8. $\frac{1}{18}$
9. $\frac{1}{10}$

1-9	89	78	67	56	44	33	22	11	0

Dividiendo Fracciones en una Recta Numérica Nombre:

Usa la línea numérica para resolver cada problema. El primero ya está hecho como ejemplo

$1/18$	$1/35$	$1/18$	$1/21$
$1/24$	$1/14$	$1/10$	$1/25$
$1/24$			

Respuestas

1. _____
2. _____
3. _____
4. _____
5. _____
6. _____
7. _____
8. _____
9. _____

1)

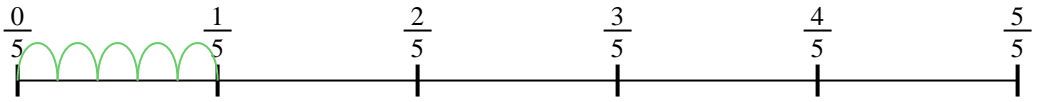

$1/5 \div 5$

2)

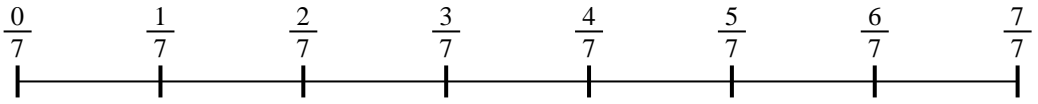

$1/7 \div 3$

3)

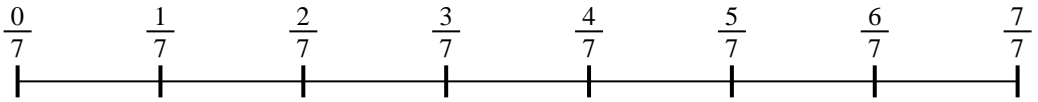

$1/7 \div 2$

4)

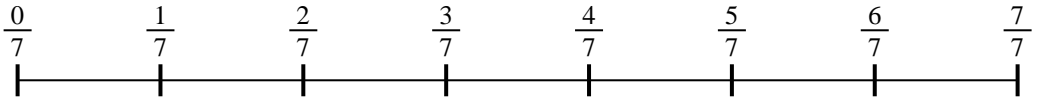

$1/7 \div 5$

5)

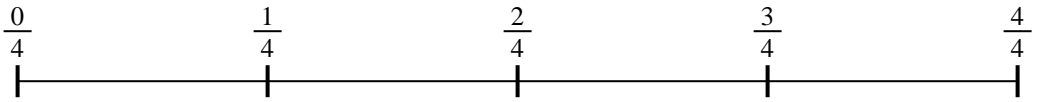

$1/4 \div 6$

6)

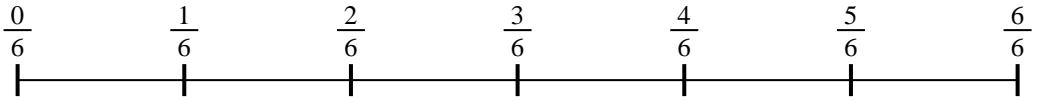

$1/6 \div 3$

7)

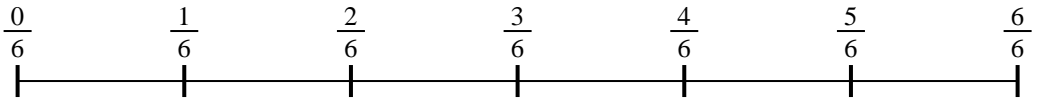

$1/6 \div 4$

8)

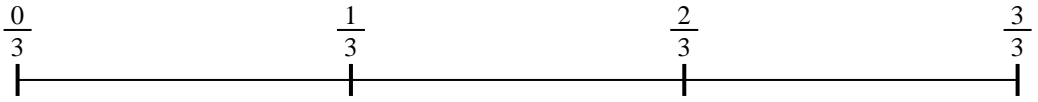

$1/3 \div 6$

9)

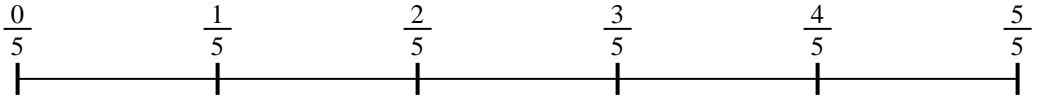

$1/5 \div 2$

1-9	89	78	67	56	44	33	22	11	0

Dividiendo Fracciones en una Recta Numérica Nombre:

Usa la línea numérica para resolver cada problema. El primero ya está hecho como ejemplo

1)

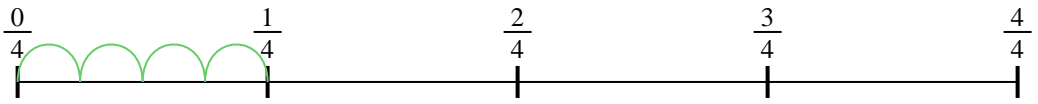

$\frac{1}{4} \div 4$

2)

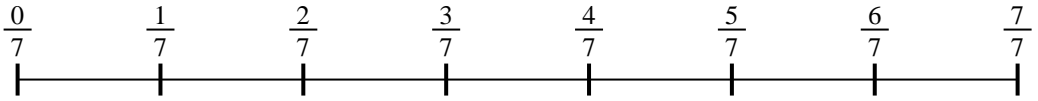

$\frac{1}{7} \div 6$

3)

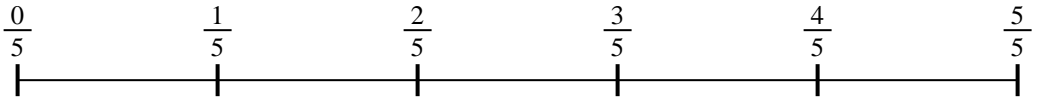

$\frac{1}{5} \div 5$

4)

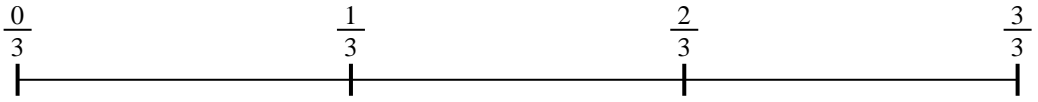

$\frac{1}{3} \div 3$

5)

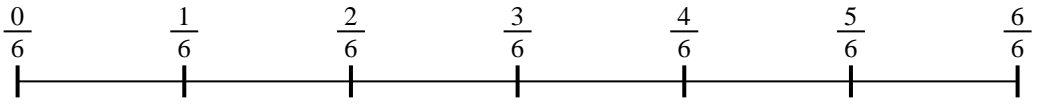

$\frac{1}{6} \div 6$

6)

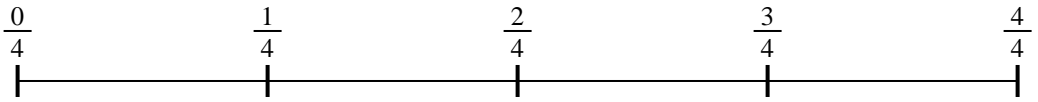

$\frac{1}{4} \div 5$

7)

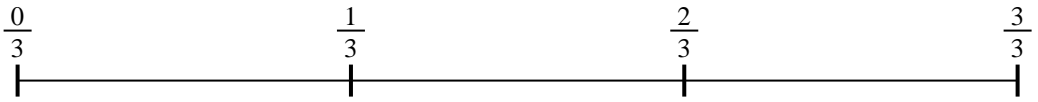

$\frac{1}{3} \div 6$

8)

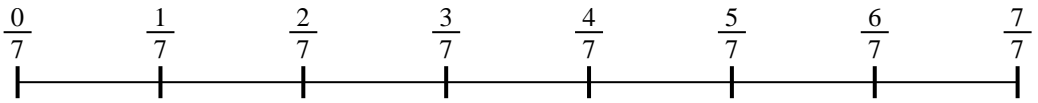

$\frac{1}{7} \div 2$

9)

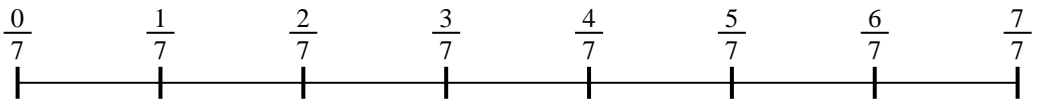

$\frac{1}{7} \div 3$

Respuestas

1. _____
2. _____
3. _____
4. _____
5. _____
6. _____
7. _____
8. _____
9. _____

1-9	89	78	67	56	44	33	22	11	0

Usa la línea numérica para resolver cada problema. El primero ya está hecho como ejemplo

1)

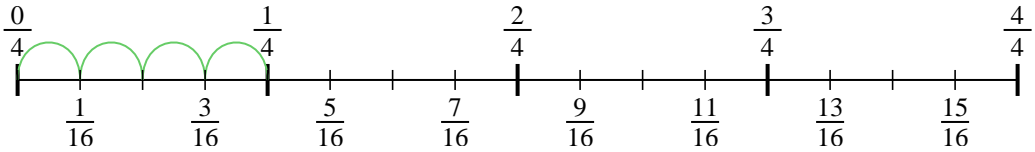

$\frac{1}{4} \div 4$

2)

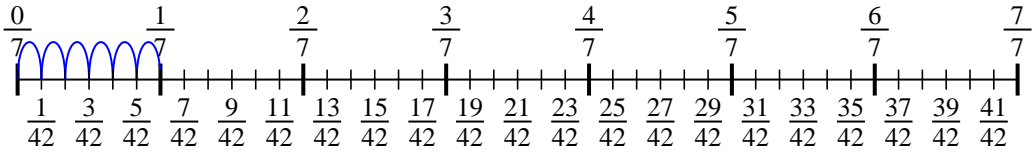

$\frac{1}{7} \div 6$

3)

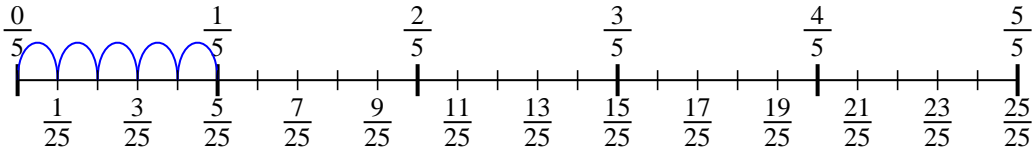

$\frac{1}{5} \div 5$

4)

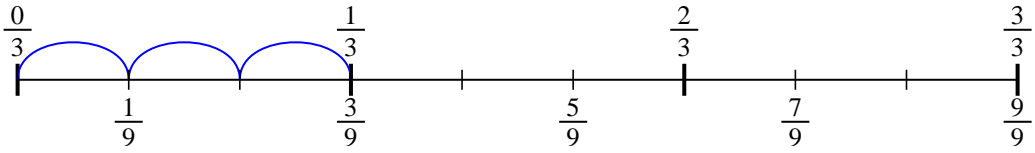

$\frac{1}{3} \div 3$

5)

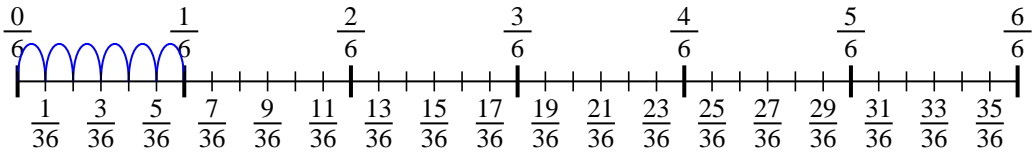

$\frac{1}{6} \div 6$

6)

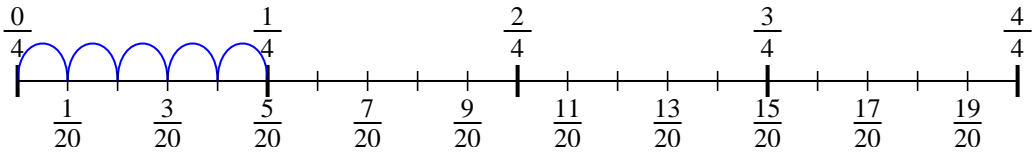

$\frac{1}{4} \div 5$

7)

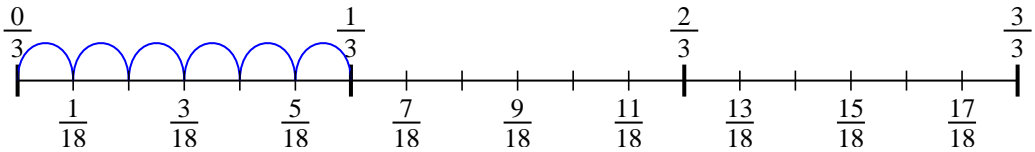

$\frac{1}{3} \div 6$

8)

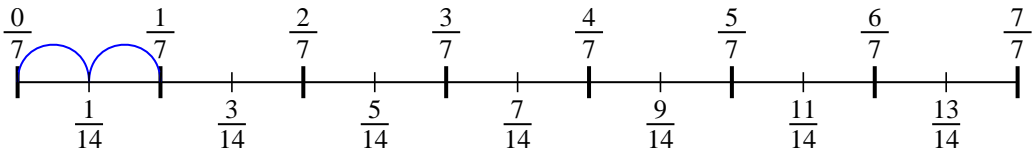

$\frac{1}{7} \div 2$

9)

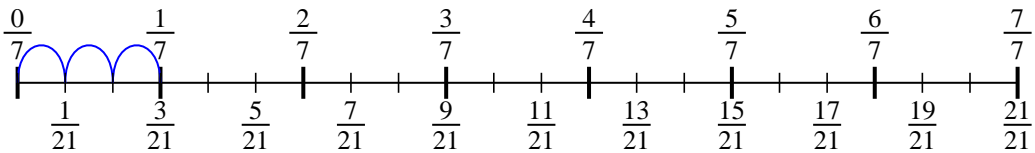

$\frac{1}{7} \div 3$

Respuestas

1. $\frac{1}{16}$
2. $\frac{1}{42}$
3. $\frac{1}{25}$
4. $\frac{1}{9}$
5. $\frac{1}{36}$
6. $\frac{1}{20}$
7. $\frac{1}{18}$
8. $\frac{1}{14}$
9. $\frac{1}{21}$

1-9	89	78	67	56	44	33	22	11	0

Dividiendo Fracciones en una Recta Numérica Nombre:

Usa la línea numérica para resolver cada problema. El primero ya está hecho como ejemplo

$1/42$	$1/20$	$1/14$	$1/21$
$1/36$	$1/25$	$1/16$	$1/9$
$1/18$			

1)

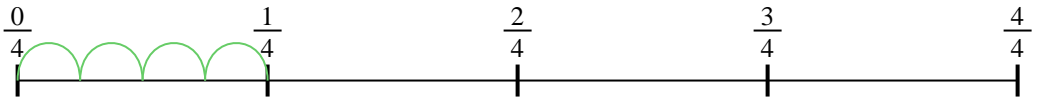

$1/4 \div 4$

2)

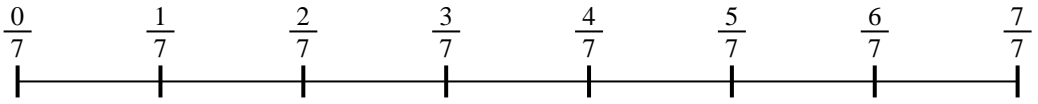

$1/7 \div 6$

3)

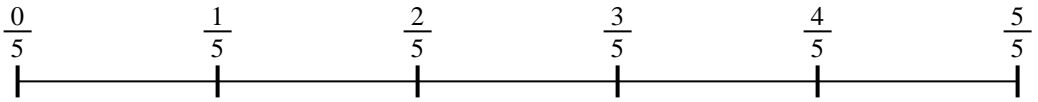

$1/5 \div 5$

4)

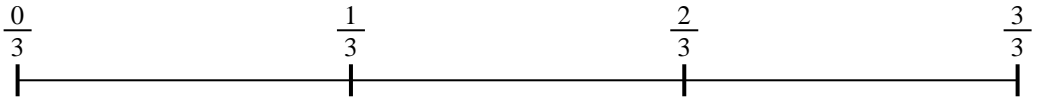

$1/3 \div 3$

5)

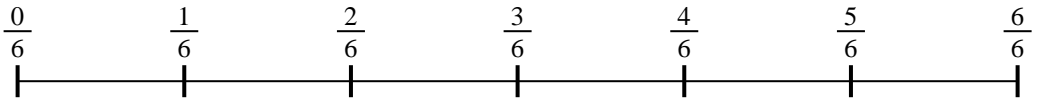

$1/6 \div 6$

6)

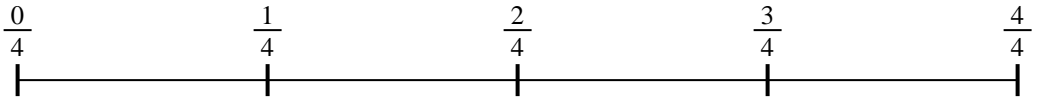

$1/4 \div 5$

7)

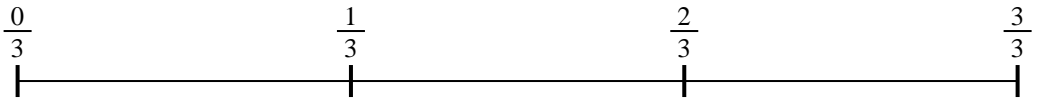

$1/3 \div 6$

8)

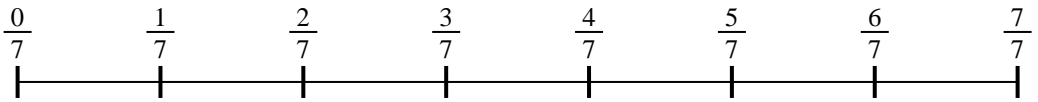

$1/7 \div 2$

9)

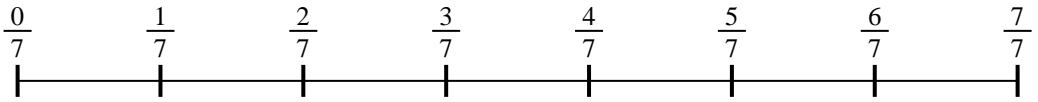

$1/7 \div 3$

Respuestas

1. _____
2. _____
3. _____
4. _____
5. _____
6. _____
7. _____
8. _____
9. _____

1-9	89	78	67	56	44	33	22	11	0

Dividiendo Fracciones en una Recta Numérica Nombre:

Usa la línea numérica para resolver cada problema. El primero ya está hecho como ejemplo

1)

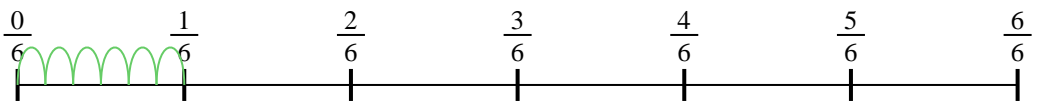

$\frac{1}{6} \div 6$

2)

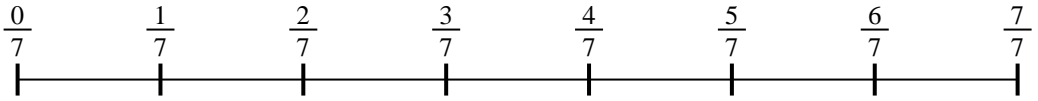

$\frac{1}{7} \div 6$

3)

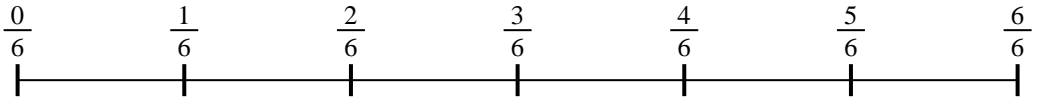

$\frac{1}{6} \div 4$

4)

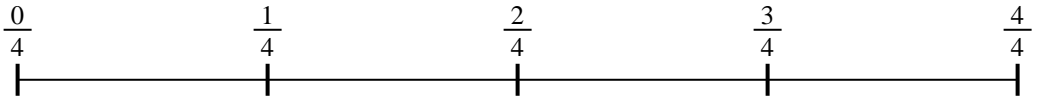

$\frac{1}{4} \div 6$

5)

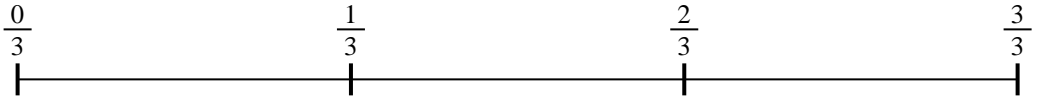

$\frac{1}{3} \div 4$

6)

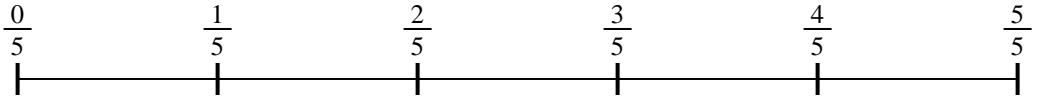

$\frac{1}{5} \div 4$

7)

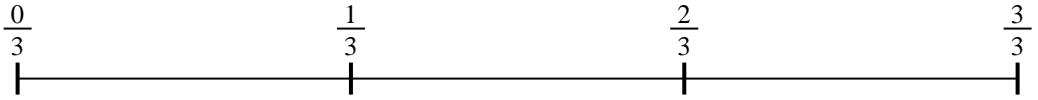

$\frac{1}{3} \div 2$

8)

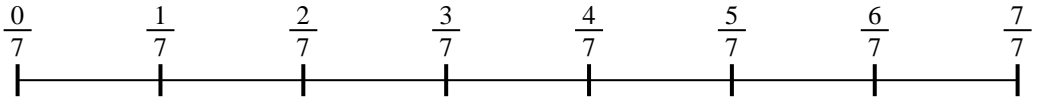

$\frac{1}{7} \div 5$

9)

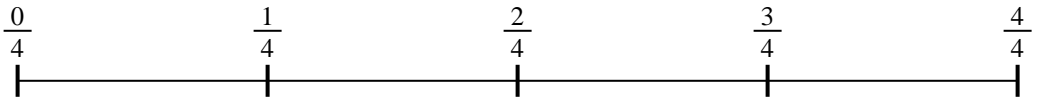

$\frac{1}{4} \div 5$

Respuestas

1. _____
2. _____
3. _____
4. _____
5. _____
6. _____
7. _____
8. _____
9. _____

1-9	89	78	67	56	44	33	22	11	0

Dividiendo Fracciones en una Recta Numérica Nombre: **Clave De Respuestas**

Usa la línea numérica para resolver cada problema. El primero ya está hecho como ejemplo

1)

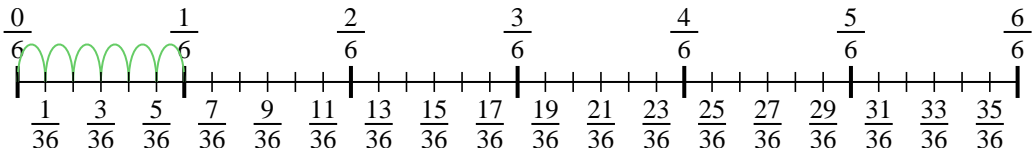

$\frac{1}{6} \div 6$

2)

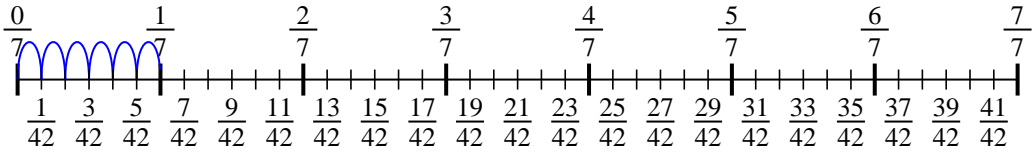

$\frac{1}{7} \div 6$

3)

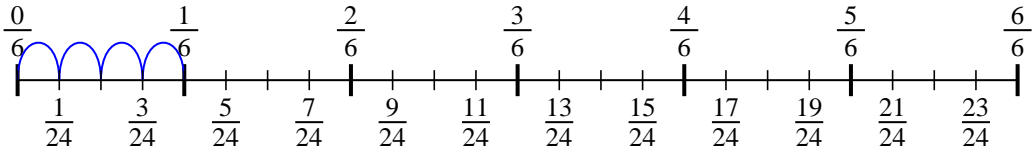

$\frac{1}{6} \div 4$

4)

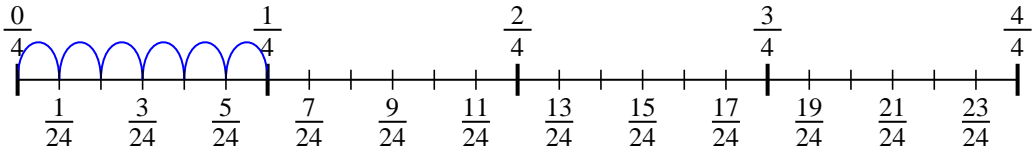

$\frac{1}{4} \div 6$

5)

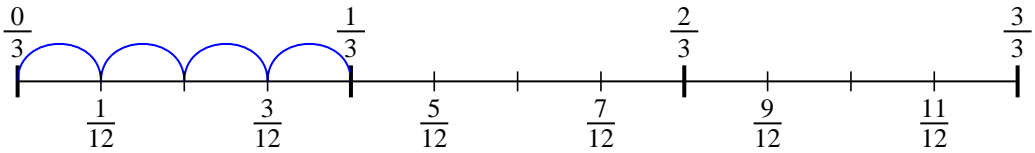

$\frac{1}{3} \div 4$

6)

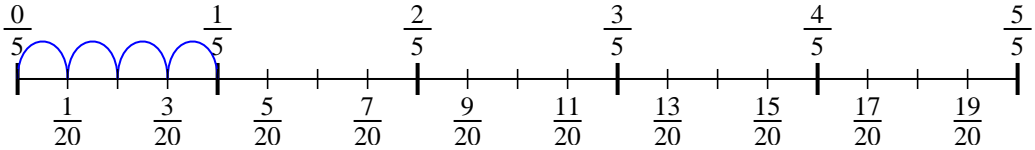

$\frac{1}{5} \div 4$

7)

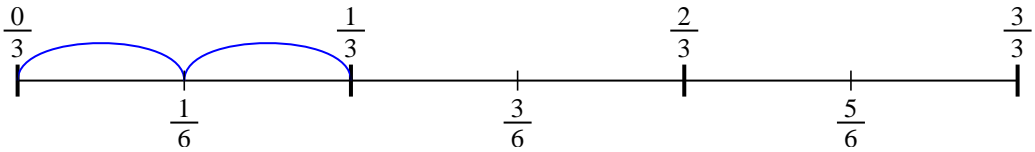

$\frac{1}{3} \div 2$

8)

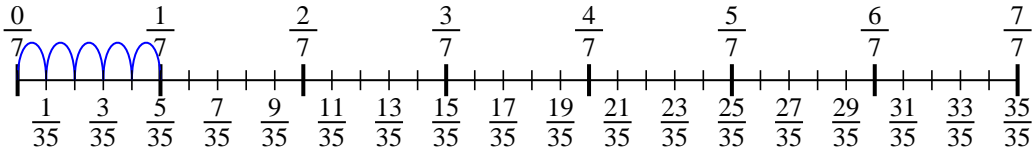

$\frac{1}{7} \div 5$

9)

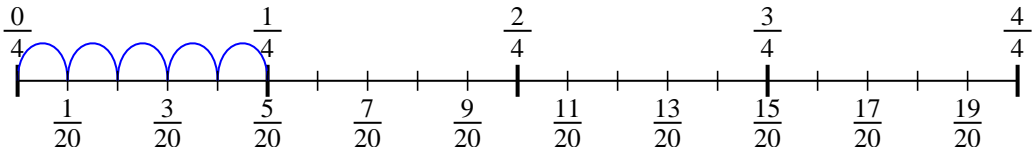

$\frac{1}{4} \div 5$

Respuestas

1. $\frac{1}{36}$
2. $\frac{1}{42}$
3. $\frac{1}{24}$
4. $\frac{1}{24}$
5. $\frac{1}{12}$
6. $\frac{1}{20}$
7. $\frac{1}{6}$
8. $\frac{1}{35}$
9. $\frac{1}{20}$

1-9	89	78	67	56	44	33	22	11	0

Dividiendo Fracciones en una Recta Numérica Nombre:

Usa la línea numérica para resolver cada problema. El primero ya está hecho como ejemplo

$1/35$	$1/6$	$1/24$	$1/42$
$1/24$	$1/36$	$1/20$	$1/20$
$1/12$			

Respuestas

1. _____
2. _____
3. _____
4. _____
5. _____
6. _____
7. _____
8. _____
9. _____

1)

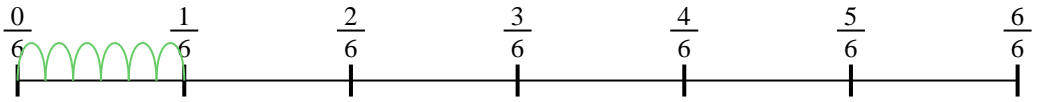

$1/6 \div 6$

2)

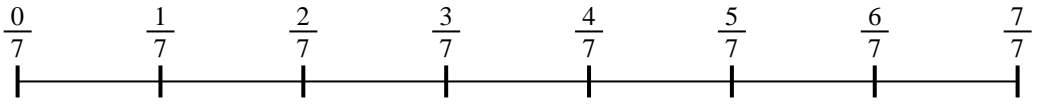

$1/7 \div 6$

3)

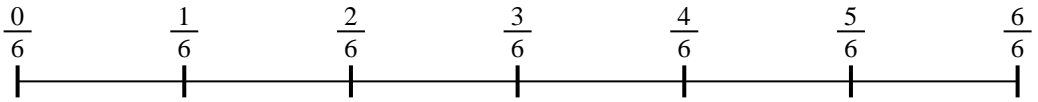

$1/6 \div 4$

4)

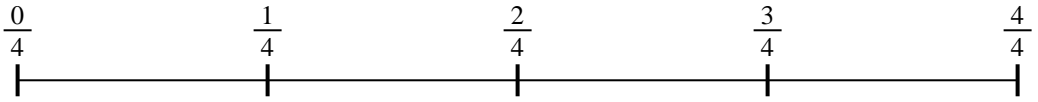

$1/4 \div 6$

5)

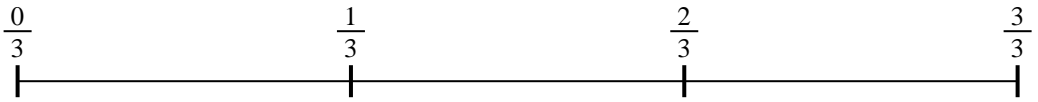

$1/3 \div 4$

6)

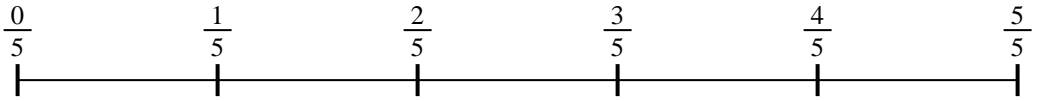

$1/5 \div 4$

7)

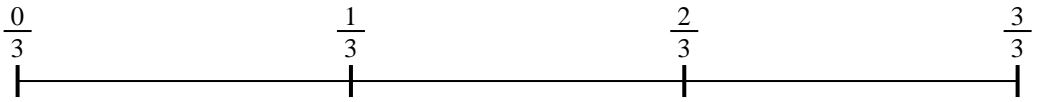

$1/3 \div 2$

8)

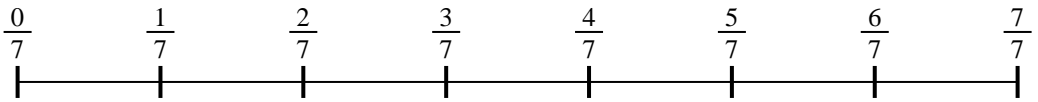

$1/7 \div 5$

9)

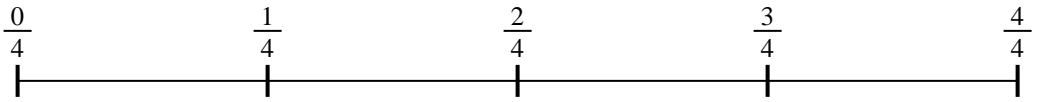

$1/4 \div 5$

1-9	89	78	67	56	44	33	22	11	0

Dividiendo Fracciones en una Recta Numérica Nombre:

Usa la línea numérica para resolver cada problema. El primero ya está hecho como ejemplo

1)

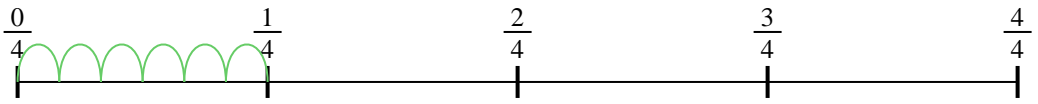

$\frac{1}{4} \div 6$

2)

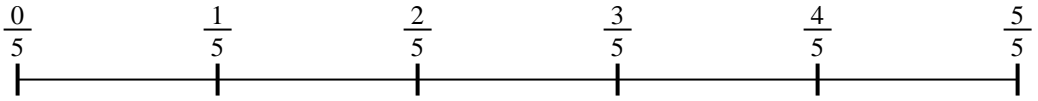

$\frac{1}{5} \div 2$

3)

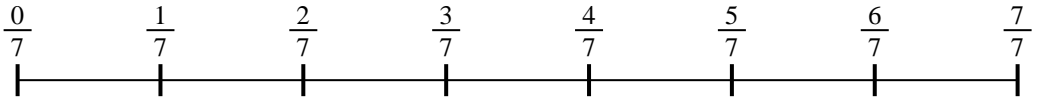

$\frac{1}{7} \div 5$

4)

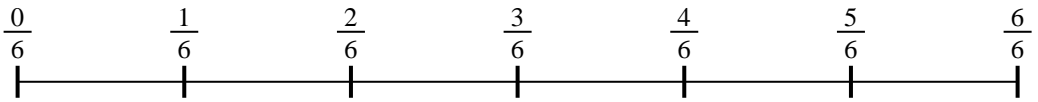

$\frac{1}{6} \div 5$

5)

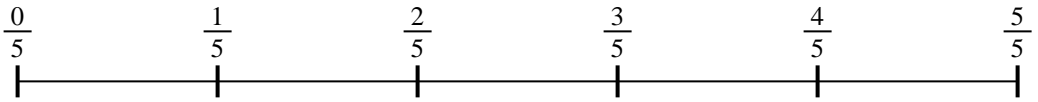

$\frac{1}{5} \div 6$

6)

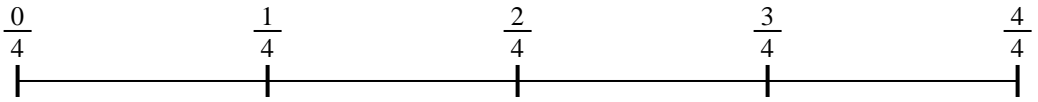

$\frac{1}{4} \div 5$

7)

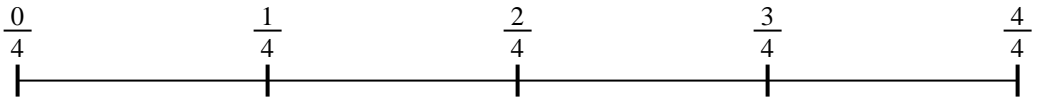

$\frac{1}{4} \div 2$

8)

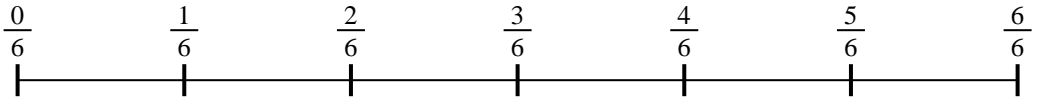

$\frac{1}{6} \div 6$

9)

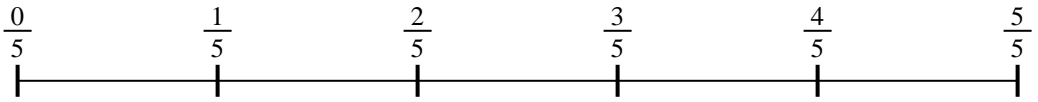

$\frac{1}{5} \div 3$

Respuestas

1. _____
2. _____
3. _____
4. _____
5. _____
6. _____
7. _____
8. _____
9. _____

1-9	89	78	67	56	44	33	22	11	0

Dividiendo Fracciones en una Recta Numérica Nombre: **Clave De Respuestas**

Usa la línea numérica para resolver cada problema. El primero ya está hecho como ejemplo

1)

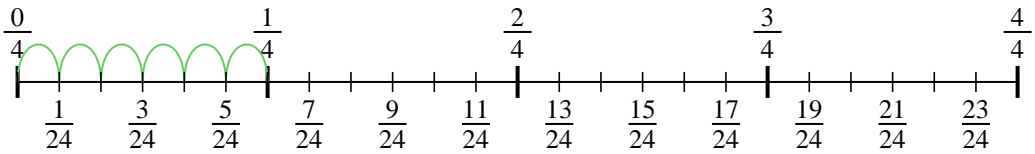

$\frac{1}{4} \div 6$

2)

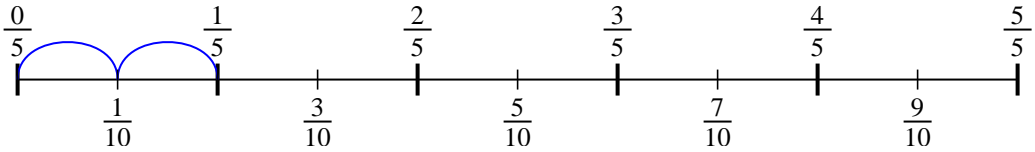

$\frac{1}{5} \div 2$

3)

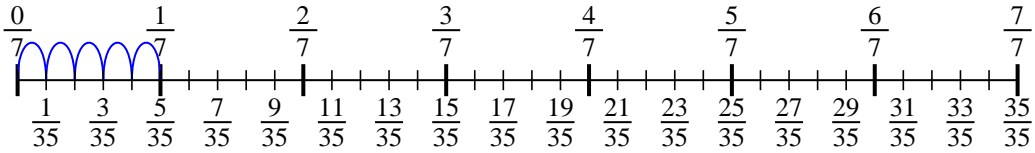

$\frac{1}{7} \div 5$

4)

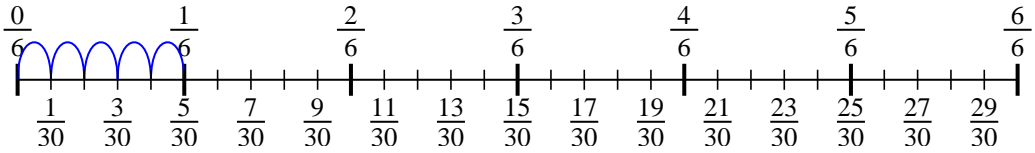

$\frac{1}{6} \div 5$

5)

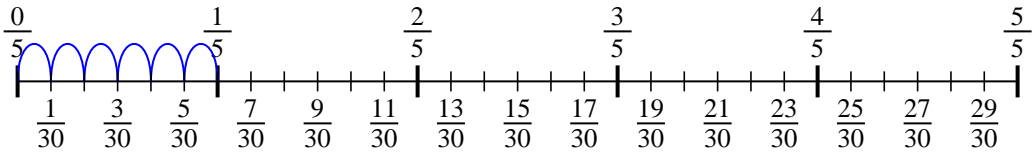

$\frac{1}{5} \div 6$

6)

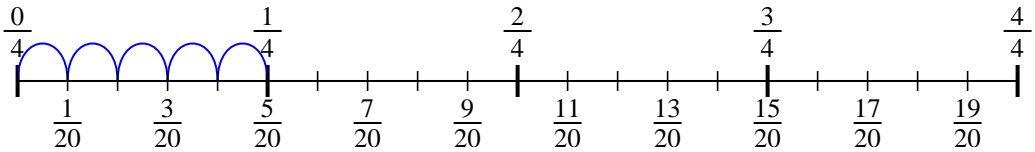

$\frac{1}{4} \div 5$

7)

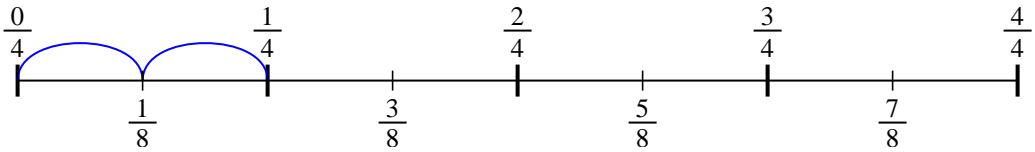

$\frac{1}{4} \div 2$

8)

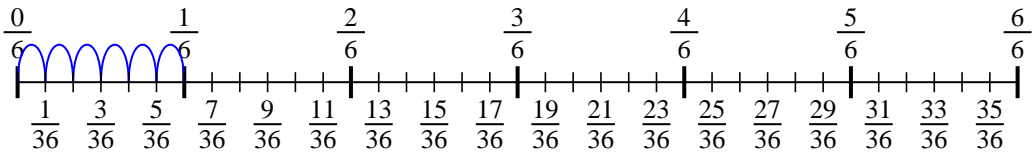

$\frac{1}{6} \div 6$

9)

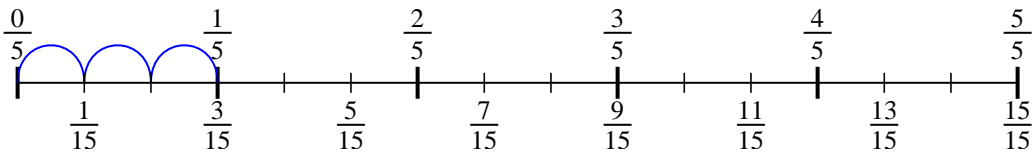

$\frac{1}{5} \div 3$

Respuestas

1. $\frac{1}{24}$
2. $\frac{1}{10}$
3. $\frac{1}{35}$
4. $\frac{1}{30}$
5. $\frac{1}{30}$
6. $\frac{1}{20}$
7. $\frac{1}{8}$
8. $\frac{1}{36}$
9. $\frac{1}{15}$

1-9	89	78	67	56	44	33	22	11	0

Dividiendo Fracciones en una Recta Numérica Nombre:

Usa la línea numérica para resolver cada problema. El primero ya está hecho como ejemplo

$1/30$	$1/36$	$1/20$	$1/8$
$1/15$	$1/24$	$1/30$	$1/35$
$1/10$			

1)

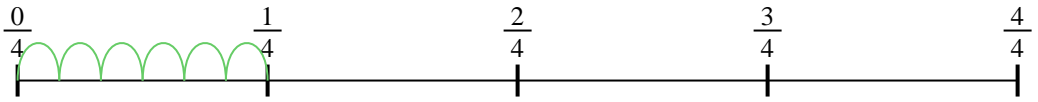

$1/4 \div 6$

2)

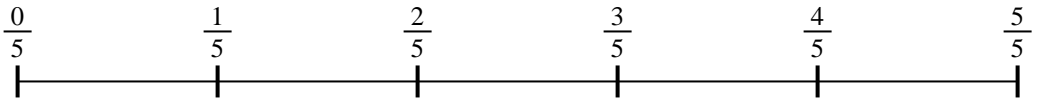

$1/5 \div 2$

3)

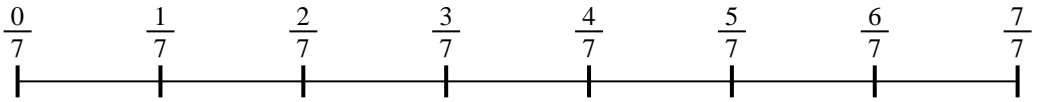

$1/7 \div 5$

4)

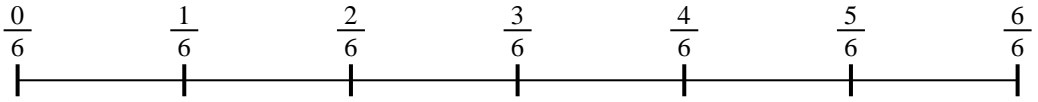

$1/6 \div 5$

5)

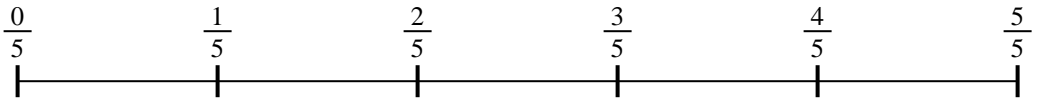

$1/5 \div 6$

6)

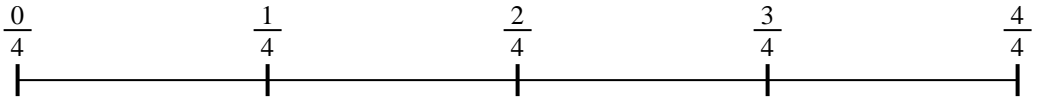

$1/4 \div 5$

7)

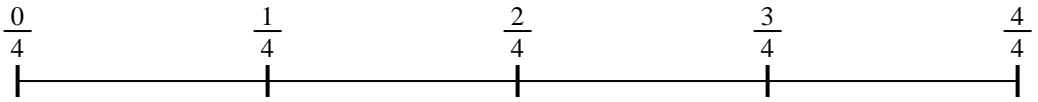

$1/4 \div 2$

8)

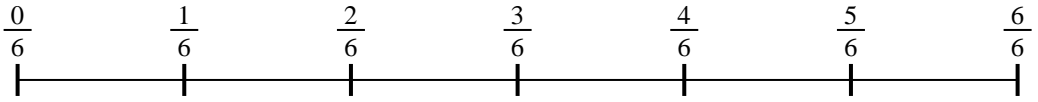

$1/6 \div 6$

9)

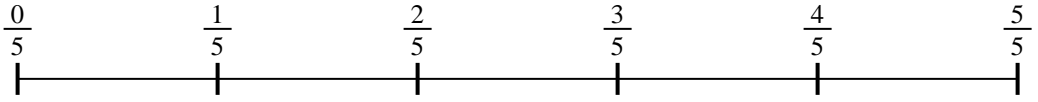

$1/5 \div 3$

Respuestas

1. _____
2. _____
3. _____
4. _____
5. _____
6. _____
7. _____
8. _____
9. _____

1-9	89	78	67	56	44	33	22	11	0

Dividiendo Fracciones en una Recta Numérica Nombre:

Usa la línea numérica para resolver cada problema. El primero ya está hecho como ejemplo

1)

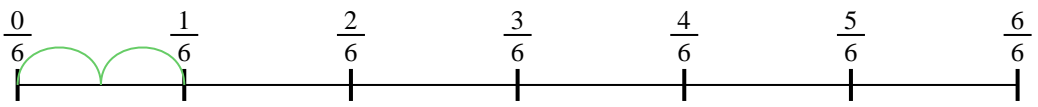

$\frac{1}{6} \div 2$

2)

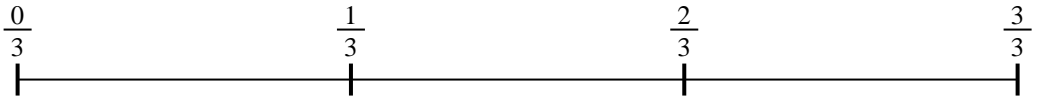

$\frac{1}{3} \div 5$

3)

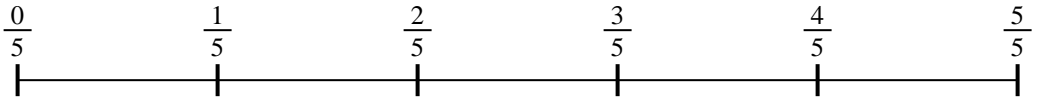

$\frac{1}{5} \div 3$

4)

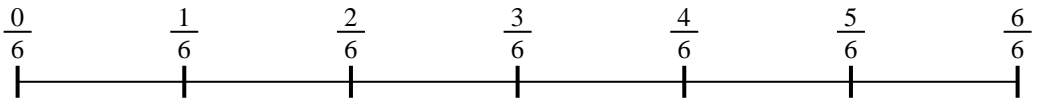

$\frac{1}{6} \div 6$

5)

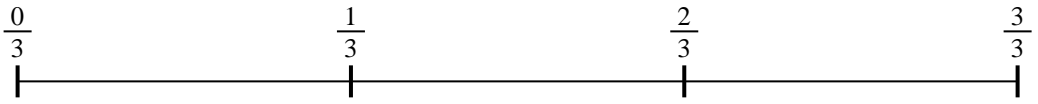

$\frac{1}{3} \div 4$

6)

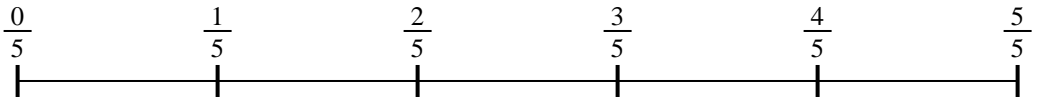

$\frac{1}{5} \div 2$

7)

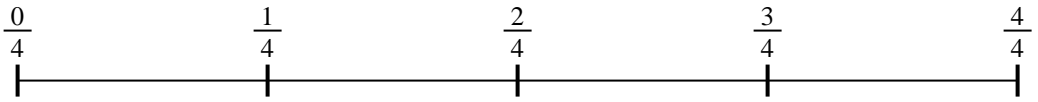

$\frac{1}{4} \div 4$

8)

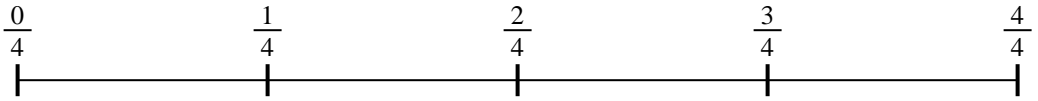

$\frac{1}{4} \div 3$

9)

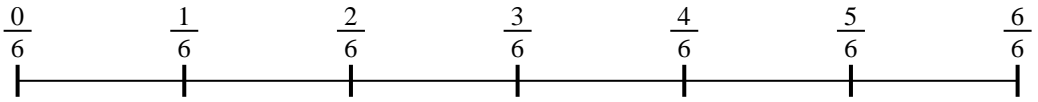

$\frac{1}{6} \div 5$

Respuestas

1. _____
2. _____
3. _____
4. _____
5. _____
6. _____
7. _____
8. _____
9. _____

1-9	89	78	67	56	44	33	22	11	0

Dividiendo Fracciones en una Recta Numérica

Nombre: **Clave De Respuestas**

Usa la línea numérica para resolver cada problema. El primero ya está hecho como ejemplo

1)

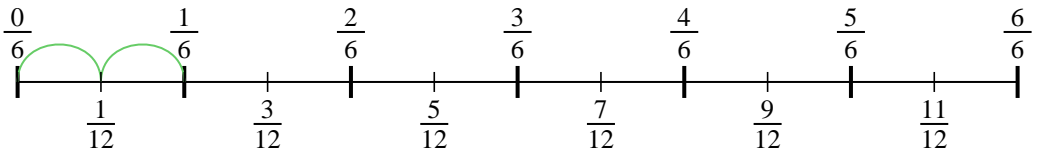

$\frac{1}{6} \div 2$

2)

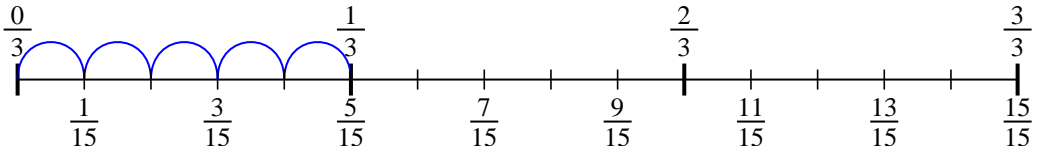

$\frac{1}{3} \div 5$

3)

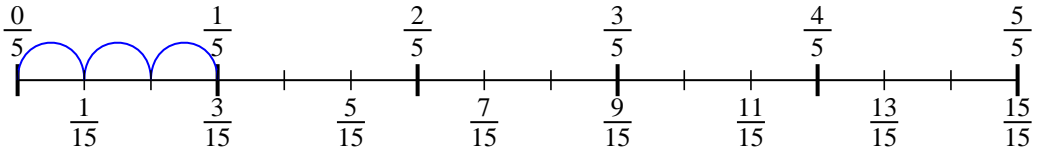

$\frac{1}{5} \div 3$

4)

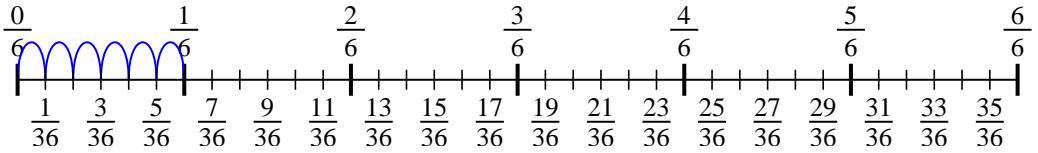

$\frac{1}{6} \div 6$

5)

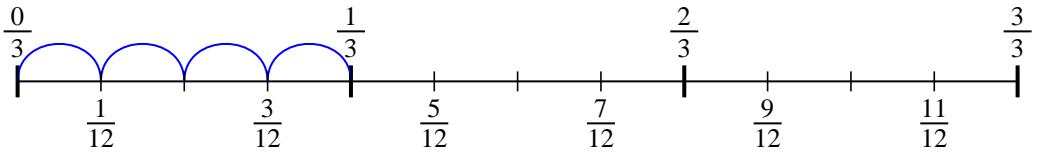

$\frac{1}{3} \div 4$

6)

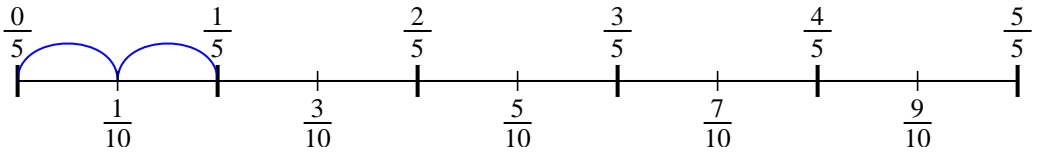

$\frac{1}{5} \div 2$

7)

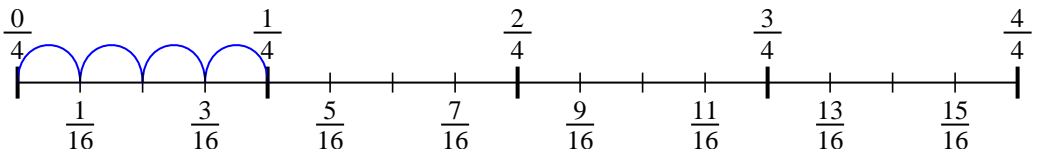

$\frac{1}{4} \div 4$

8)

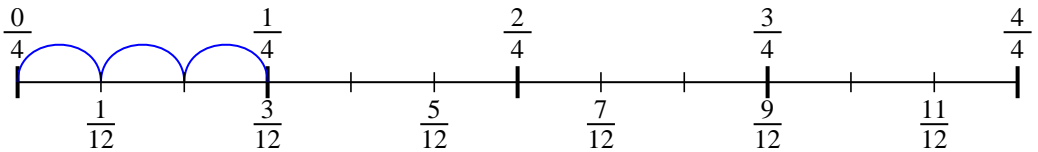

$\frac{1}{4} \div 3$

9)

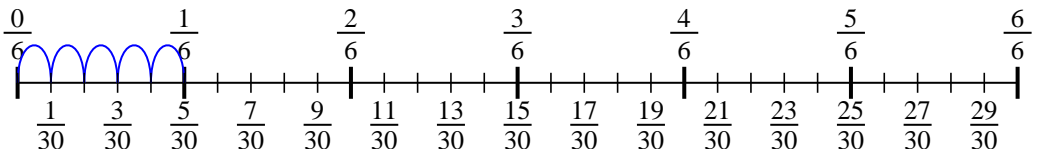

$\frac{1}{6} \div 5$

Respuestas

1. $\frac{1}{12}$
2. $\frac{1}{15}$
3. $\frac{1}{15}$
4. $\frac{1}{36}$
5. $\frac{1}{12}$
6. $\frac{1}{10}$
7. $\frac{1}{16}$
8. $\frac{1}{12}$
9. $\frac{1}{30}$

1-9	89	78	67	56	44	33	22	11	0

Dividiendo Fracciones en una Recta Numérica Nombre:

Usa la línea numérica para resolver cada problema. El primero ya está hecho como ejemplo

$\frac{1}{36}$	$\frac{1}{12}$	$\frac{1}{30}$	$\frac{1}{12}$
$\frac{1}{15}$	$\frac{1}{10}$	$\frac{1}{12}$	$\frac{1}{16}$
$\frac{1}{15}$			

Respuestas

1. _____
2. _____
3. _____
4. _____
5. _____
6. _____
7. _____
8. _____
9. _____

1)

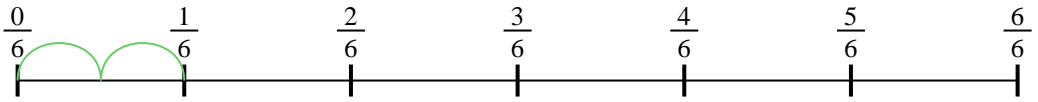

$\frac{1}{6} \div 2$

2)

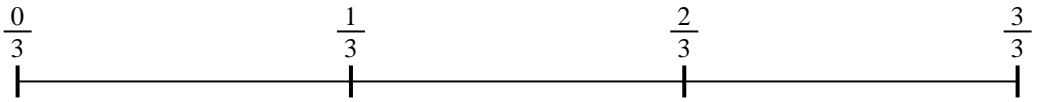

$\frac{1}{3} \div 5$

3)

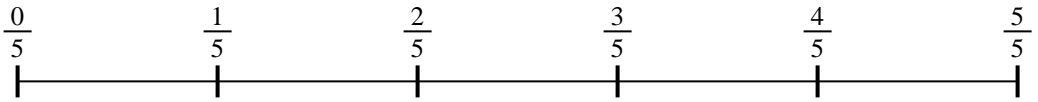

$\frac{1}{5} \div 3$

4)

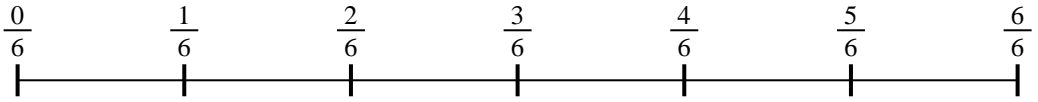

$\frac{1}{6} \div 6$

5)

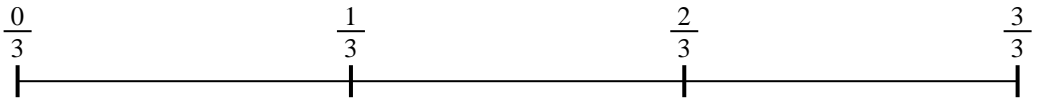

$\frac{1}{3} \div 4$

6)

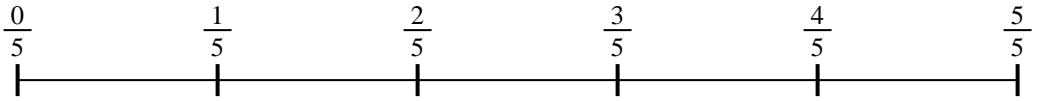

$\frac{1}{5} \div 2$

7)

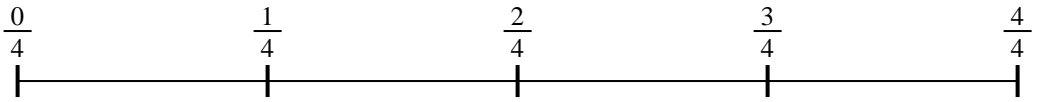

$\frac{1}{4} \div 4$

8)

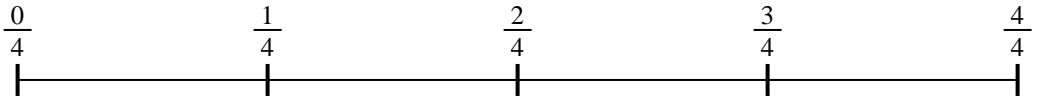

$\frac{1}{4} \div 3$

9)

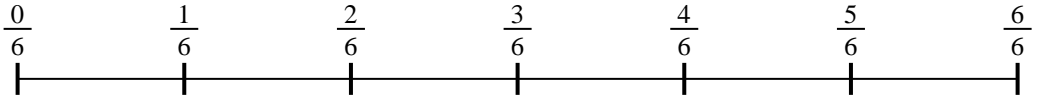

$\frac{1}{6} \div 5$

1-9	89	78	67	56	44	33	22	11	0

Dividiendo Fracciones en una Recta Numérica Nombre:

Usa la línea numérica para resolver cada problema. El primero ya está hecho como ejemplo

1)

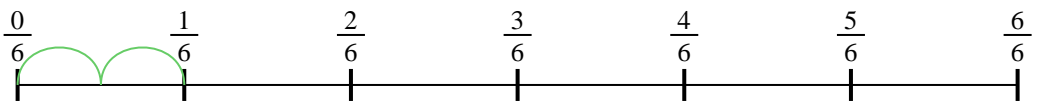

$\frac{1}{6} \div 2$

2)

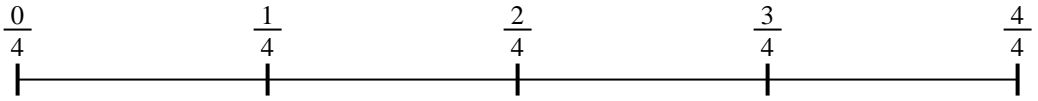

$\frac{1}{4} \div 2$

3)

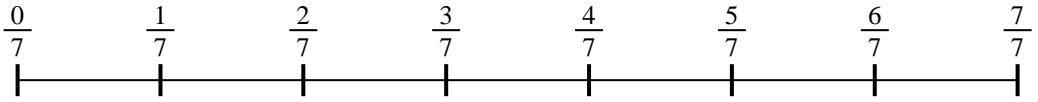

$\frac{1}{7} \div 2$

4)

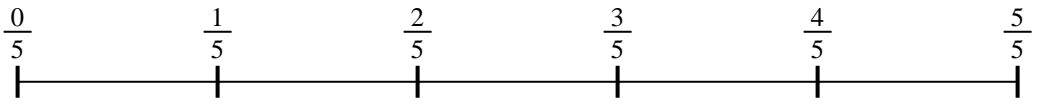

$\frac{1}{5} \div 4$

5)

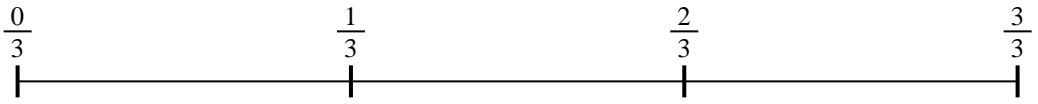

$\frac{1}{3} \div 6$

6)

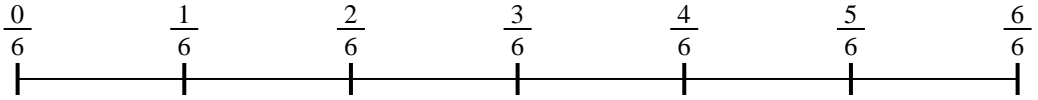

$\frac{1}{6} \div 6$

7)

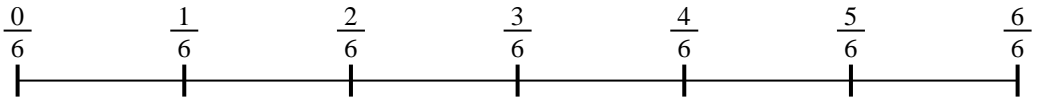

$\frac{1}{6} \div 5$

8)

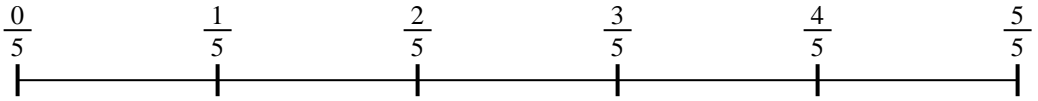

$\frac{1}{5} \div 5$

9)

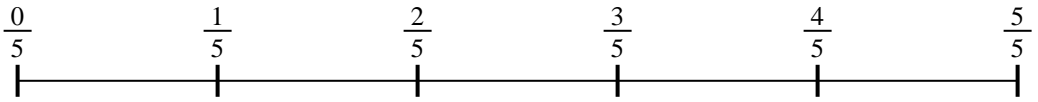

$\frac{1}{5} \div 2$

Respuestas

1. _____
2. _____
3. _____
4. _____
5. _____
6. _____
7. _____
8. _____
9. _____

1-9	89	78	67	56	44	33	22	11	0

Dividiendo Fracciones en una Recta Numérica Nombre: **Clave De Respuestas**

Usa la línea numérica para resolver cada problema. El primero ya está hecho como ejemplo

1)

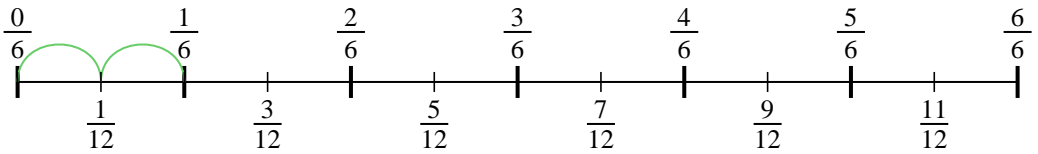

$\frac{1}{6} \div 2$

2)

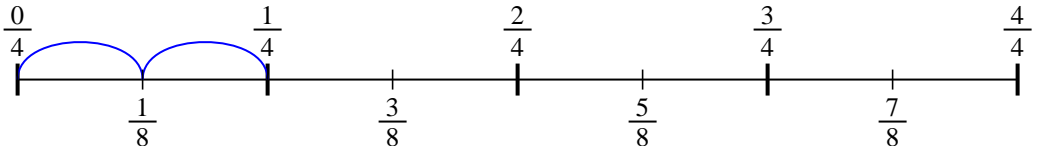

$\frac{1}{4} \div 2$

3)

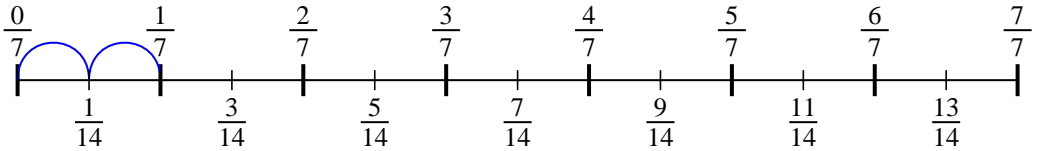

$\frac{1}{7} \div 2$

4)

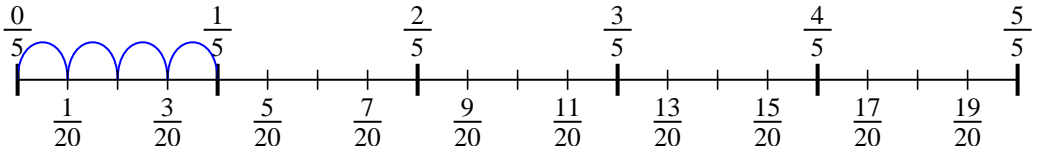

$\frac{1}{5} \div 4$

5)

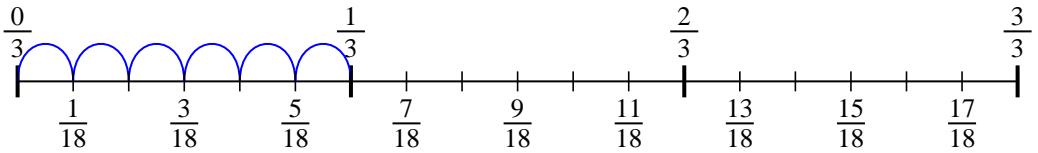

$\frac{1}{3} \div 6$

6)

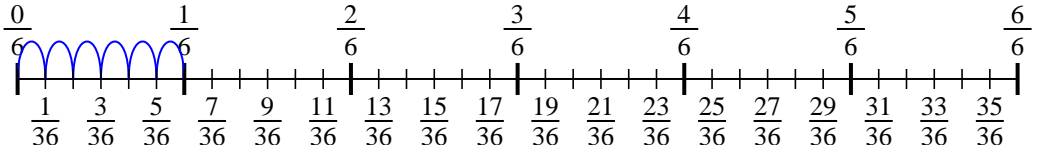

$\frac{1}{6} \div 6$

7)

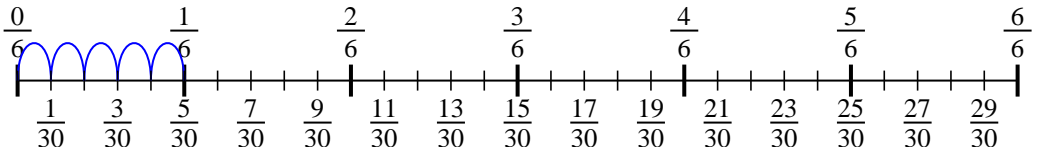

$\frac{1}{6} \div 5$

8)

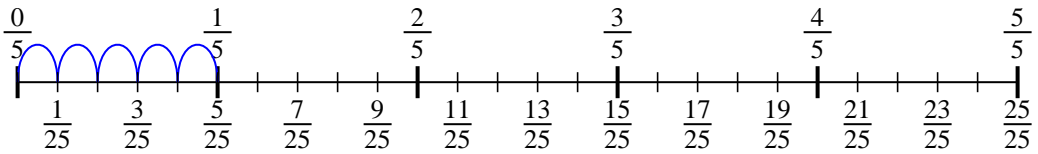

$\frac{1}{5} \div 5$

9)

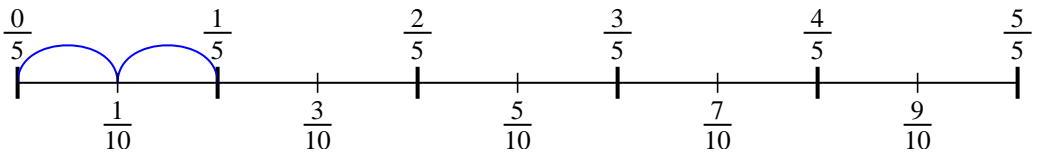

$\frac{1}{5} \div 2$

Respuestas

1. $\frac{1}{12}$
2. $\frac{1}{8}$
3. $\frac{1}{14}$
4. $\frac{1}{20}$
5. $\frac{1}{18}$
6. $\frac{1}{36}$
7. $\frac{1}{30}$
8. $\frac{1}{25}$
9. $\frac{1}{10}$

1-9	89	78	67	56	44	33	22	11	0

Dividiendo Fracciones en una Recta Numérica Nombre:

Usa la línea numérica para resolver cada problema. El primero ya está hecho como ejemplo

$1/30$	$1/12$	$1/36$	$1/8$
$1/18$	$1/25$	$1/14$	$1/20$
$1/10$			

1)

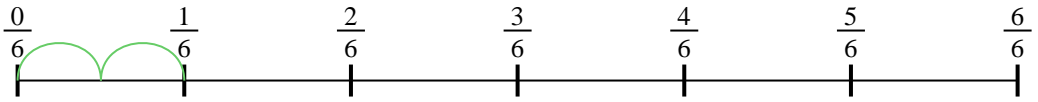

$1/6 \div 2$

2)

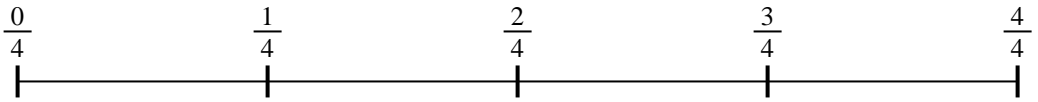

$1/4 \div 2$

3)

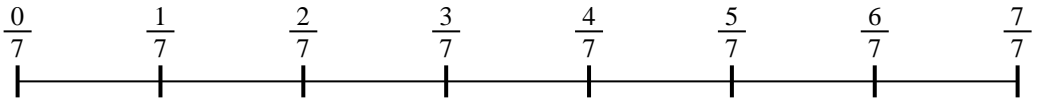

$1/7 \div 2$

4)

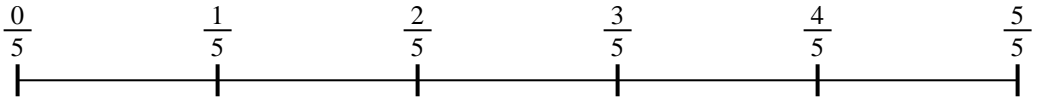

$1/5 \div 4$

5)

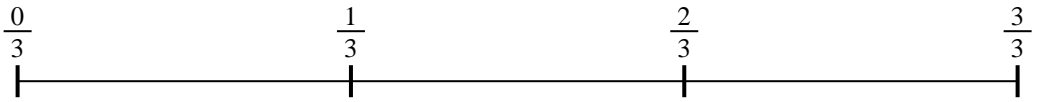

$1/3 \div 6$

6)

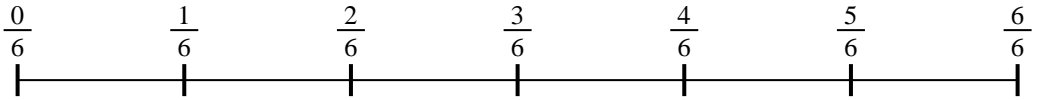

$1/6 \div 6$

7)

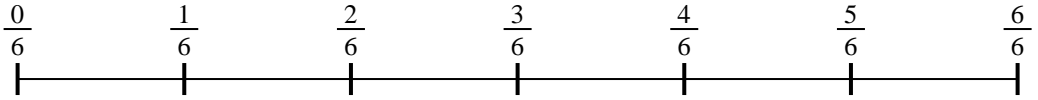

$1/6 \div 5$

8)

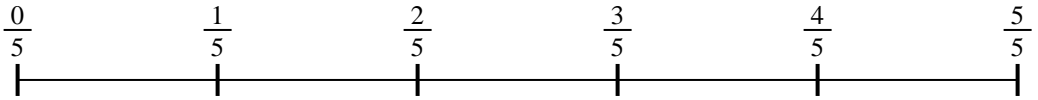

$1/5 \div 5$

9)

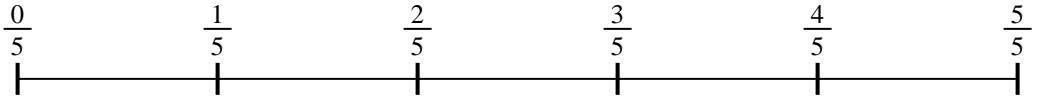

$1/5 \div 2$

Respuestas

1. _____
2. _____
3. _____
4. _____
5. _____
6. _____
7. _____
8. _____
9. _____

1-9	89	78	67	56	44	33	22	11	0