Re-escribiendo Problemas de Multiplicación

Nombre:

Expresar cada grupo como un problema de multiplicación.

Ej)

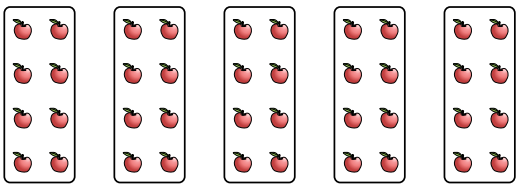

1)

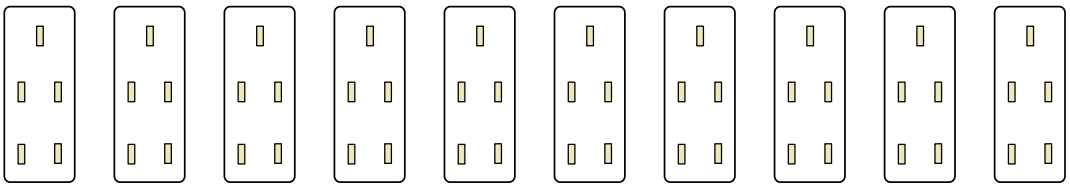

2)

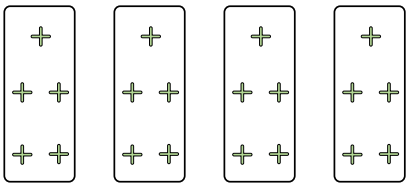

3)

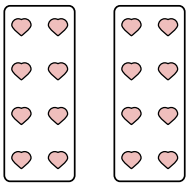

4)

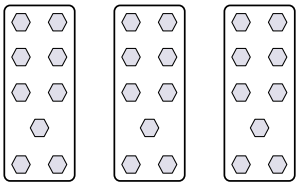

5)

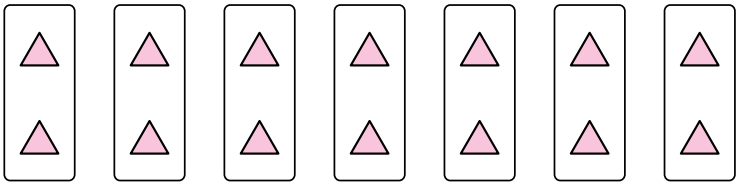

6)

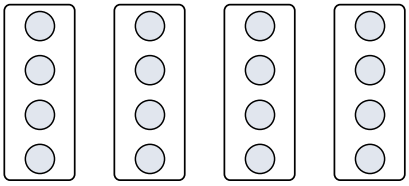

7)

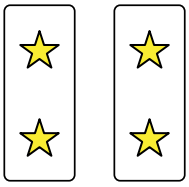

8)

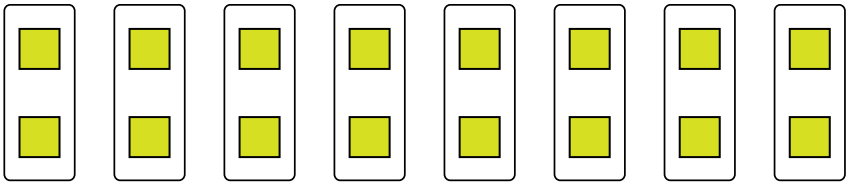

Respuestas

Ej. $5\times8=40$

1. _____
2. _____
3. _____
4. _____
5. _____
6. _____
7. _____
8. _____

1-8	88	75	63	50	38	25	13	0

Expresar cada grupo como un problema de multiplicación.

Ej)

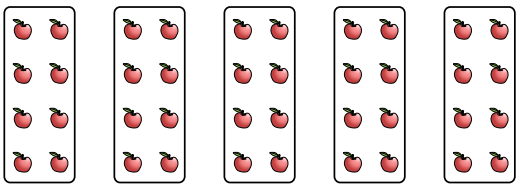

1)

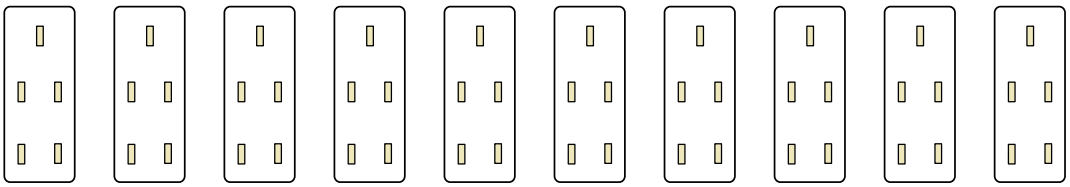

2)

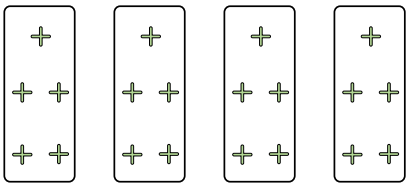

3)

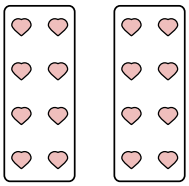

4)

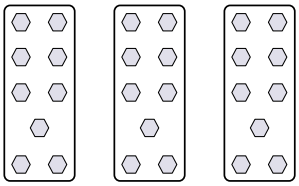

5)

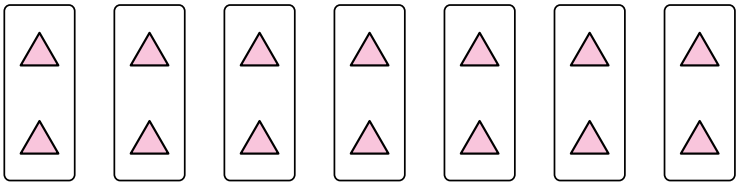

6)

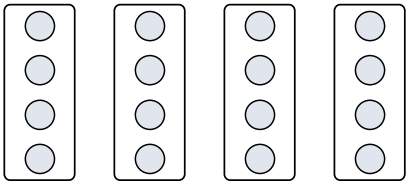

7)

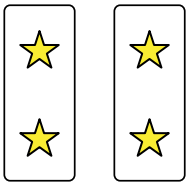

8)

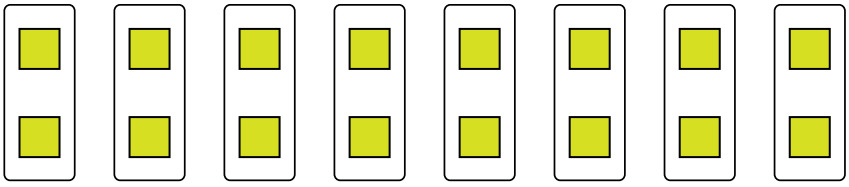

Respuestas

Ej. 5×8=40

1. 10×5=50
2. 4×5=20
3. 2×8=16
4. 3×9=27
5. 7×2=14
6. 4×4=16
7. 2×2=4
8. 8×2=16

1-8	88	75	63	50	38	25	13	0