Re-escribiendo Problemas de Multiplicación

Nombre:

Expresar cada grupo como un problema de multiplicación.

Ej)

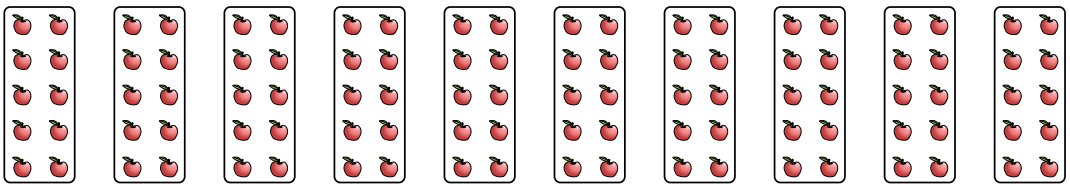

1)

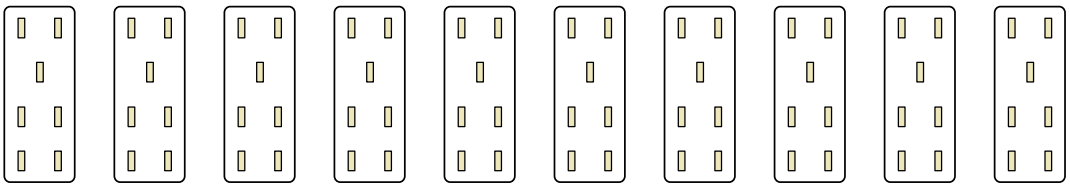

2)

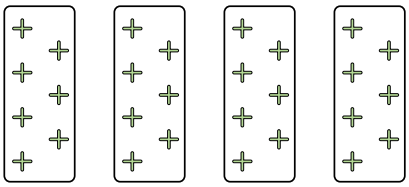

3)

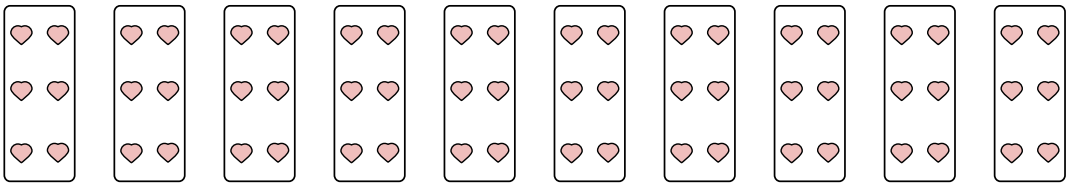

4)

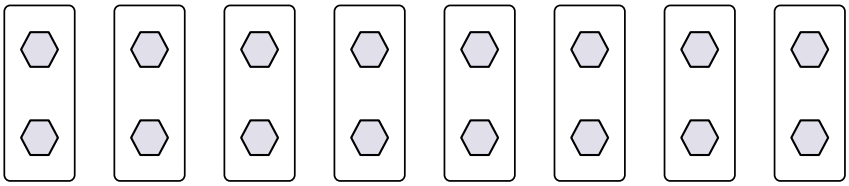

5)

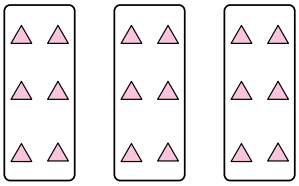

6)

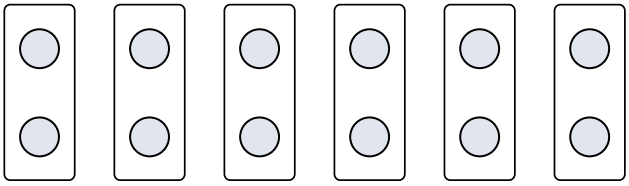

7)

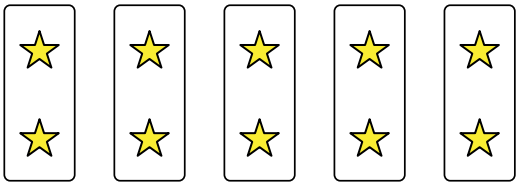

8)

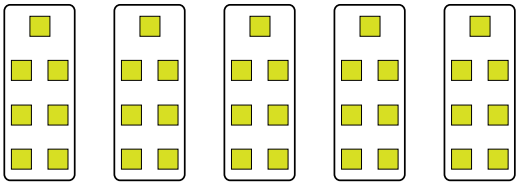

Respuestas

Ej. 10×10=100

1. _____
2. _____
3. _____
4. _____
5. _____
6. _____
7. _____
8. _____

1-8	88	75	63	50	38	25	13	0

Re-escribiendo Problemas de Multiplicación

Nombre: **Clave De Respuestas**

Expresar cada grupo como un problema de multiplicación.

Ej)

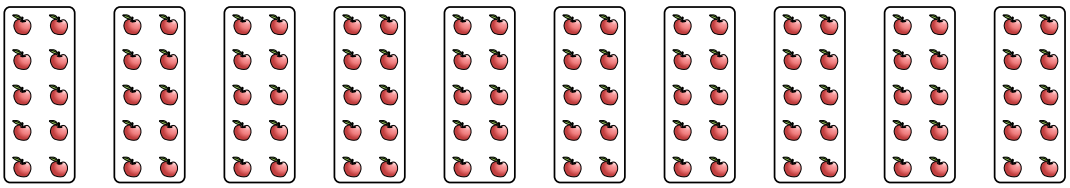

1)

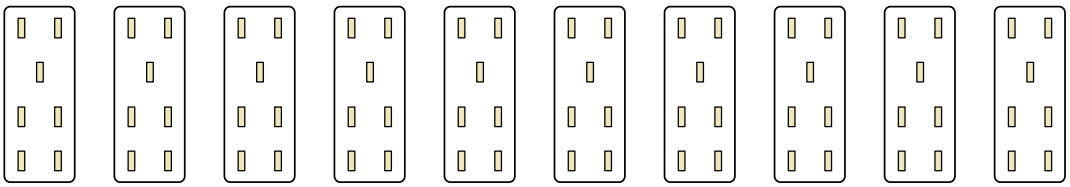

2)

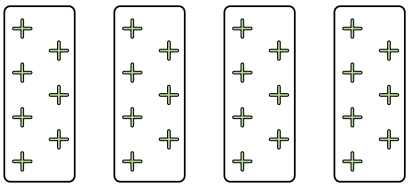

3)

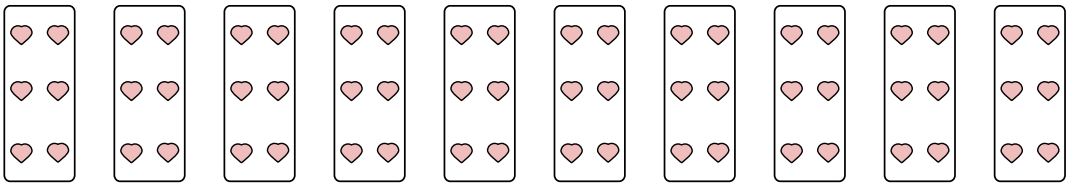

4)

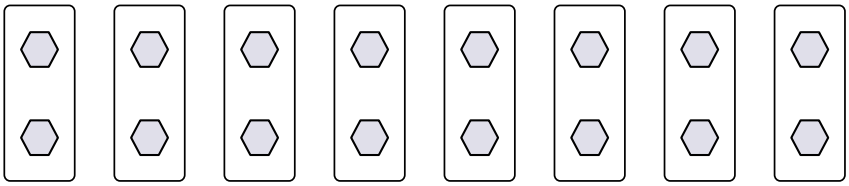

5)

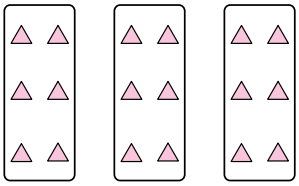

6)

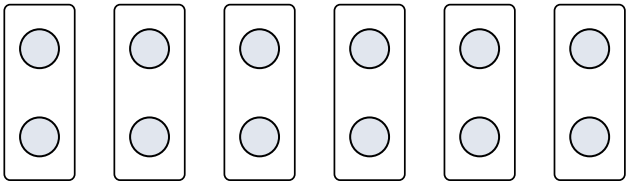

7)

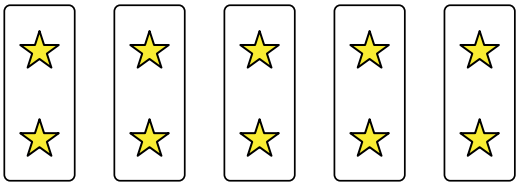

8)

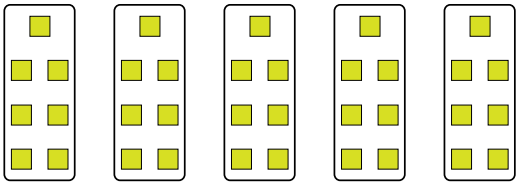

Respuestas

Ej. 10×10=100

1. 10×7=70
2. 4×7=28
3. 10×6=60
4. 8×2=16
5. 3×6=18
6. 6×2=12
7. 5×2=10
8. 5×7=35

1-8	88	75	63	50	38	25	13	0