Identificando Figuras Regulares e Irregulares Nombre:

Determinar si la figura mostrada es una forma regular o irregular.

1)

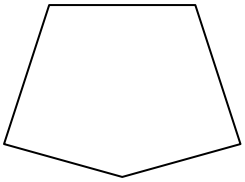

2)

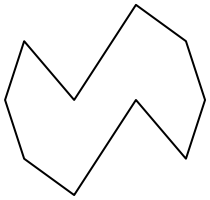

3)

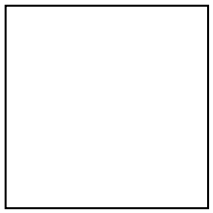

4)

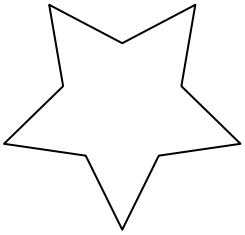

5)

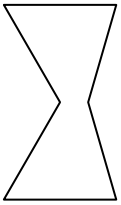

6)

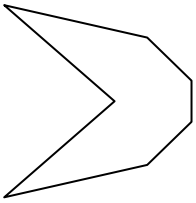

7)

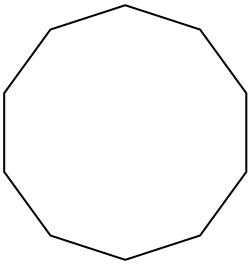

8)

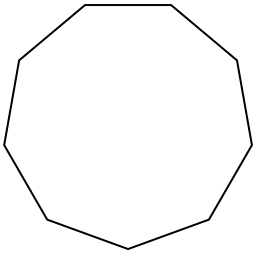

9)

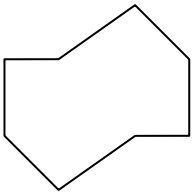

10)

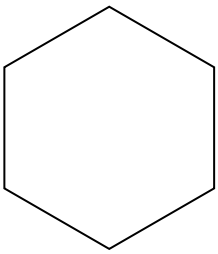

11)

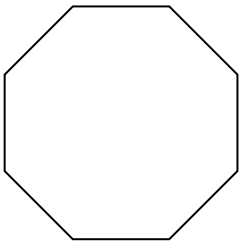

12)

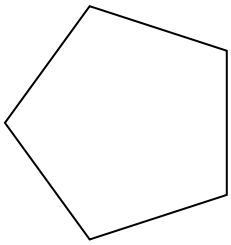

13)

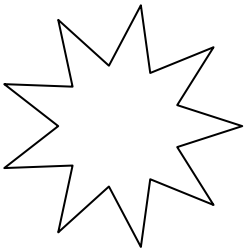

14)

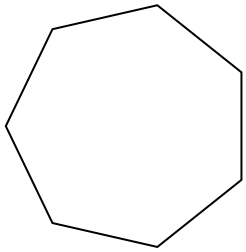

15)

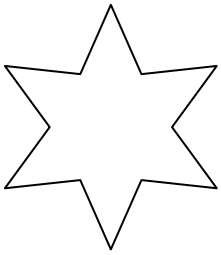

Respuestas

1. _____
2. _____
3. _____
4. _____
5. _____
6. _____
7. _____
8. _____
9. _____
10. _____
11. _____
12. _____
13. _____
14. _____
15. _____

1-10	93	87	80	73	67	60	53	47	40	33
11-15	27	20	13	7	0					

Identificando Figuras Regulares e Irregulares

Nombre: **Clave De Respuestas**

Determinar si la figura mostrada es una forma regular o irregular.

1)

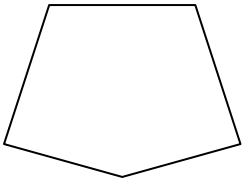

2)

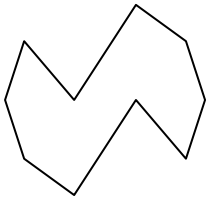

3)

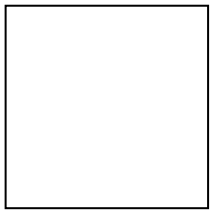

4)

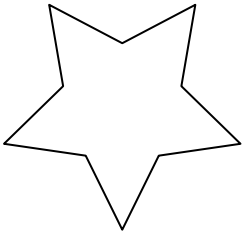

5)

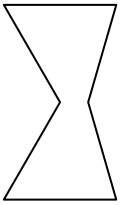

6)

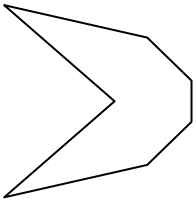

7)

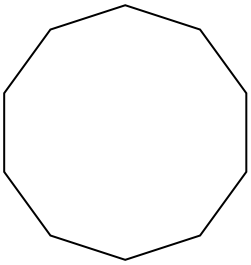

8)

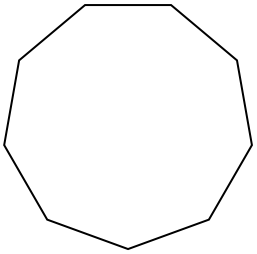

9)

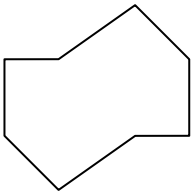

10)

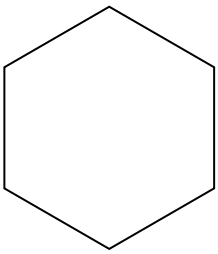

11)

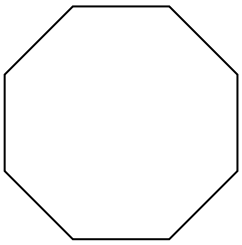

12)

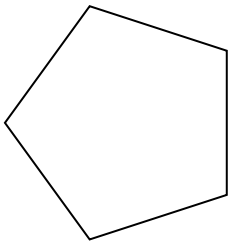

13)

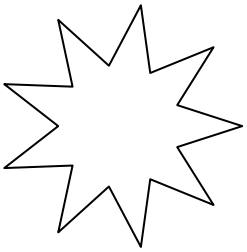

14)

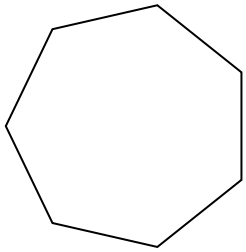

15)

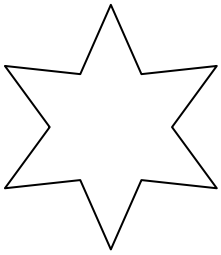

Respuestas

1. Irregulare
2. Irregulare
3. Regulare
4. Irregulare
5. Irregulare
6. Irregulare
7. Regulare
8. Regulare
9. Irregulare
10. Regulare
11. Regulare
12. Regulare
13. Irregulare
14. Regulare
15. Irregulare

1-10	93	87	80	73	67	60	53	47	40	33
11-15	27	20	13	7	0					