Dibuje la manecilla de las horas y los minutos en el reloj para que represente la hora mostrada.

1) 2:00

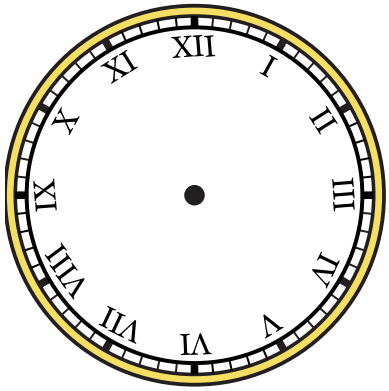

2) 2:30

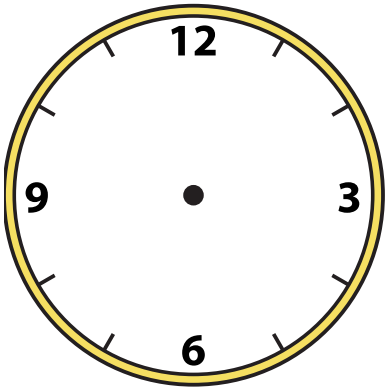

3) 8:15

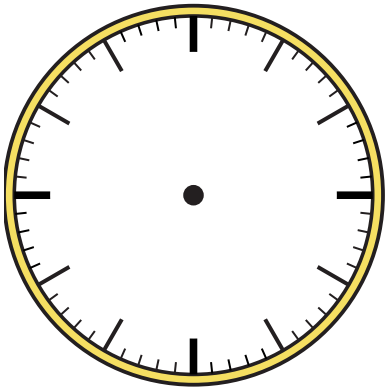

4) 4:30

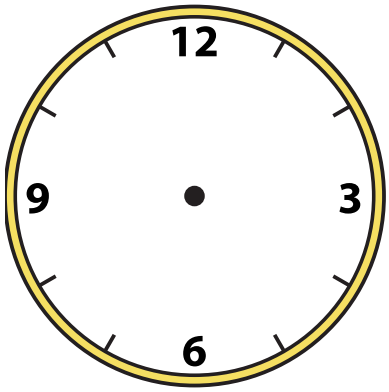

5)

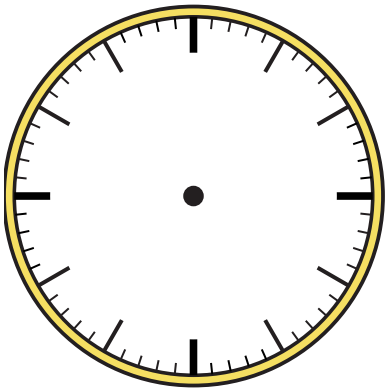

10:45

6)

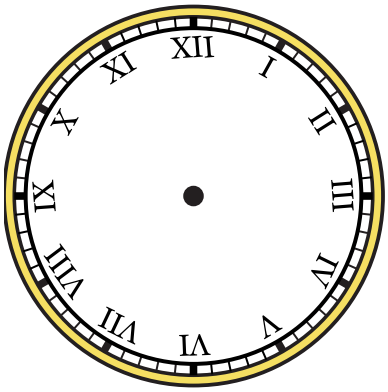

11:00

7) 4:00

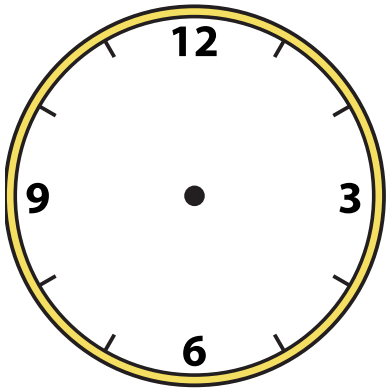

8) 5:15

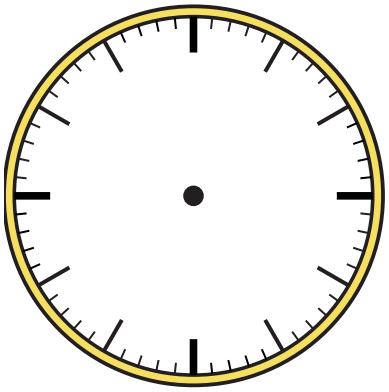

9)

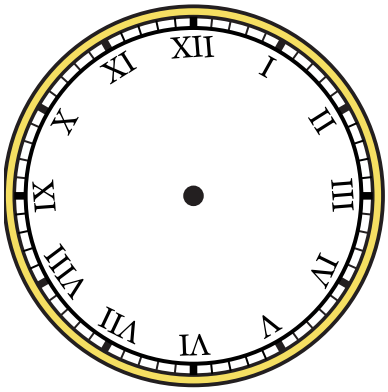

12:30

1-9	89	78	67	56	44	33	22	11	0

Dibuje la manecilla de las horas y los minutos en el reloj para que represente la hora mostrada.

1) 2:00

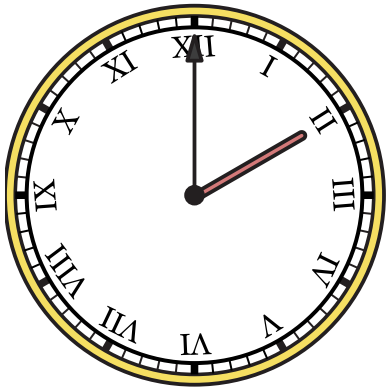

2) 2:30

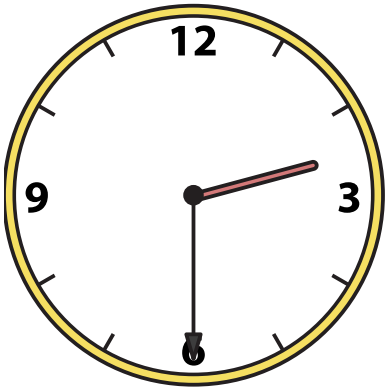

3) 8:15

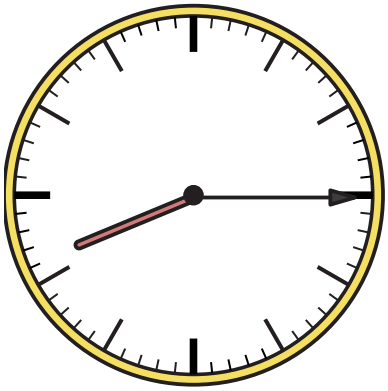

4) 4:30

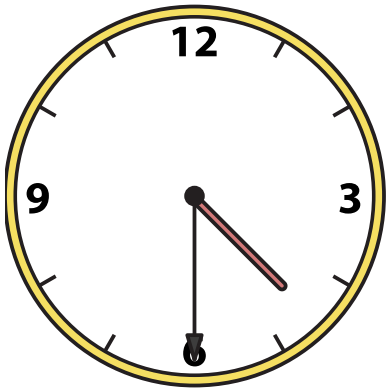

5)

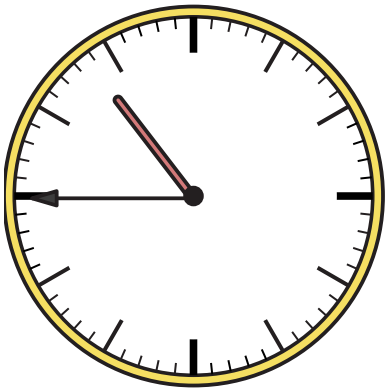

10:45

6)

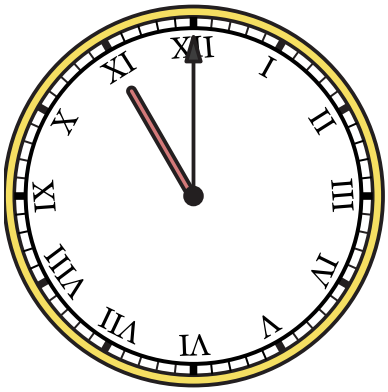

11:00

7) 4:00

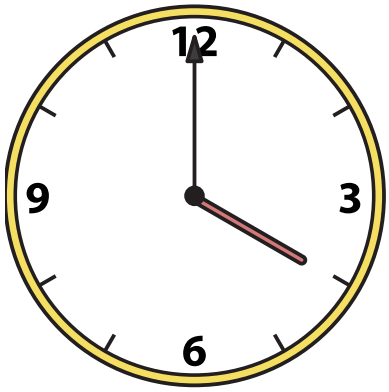

8) 5:15

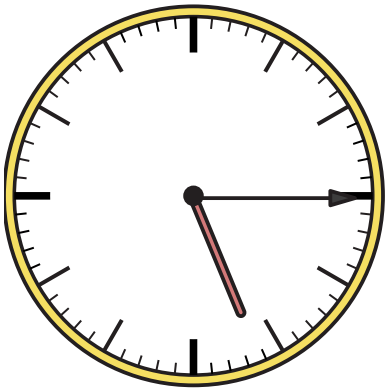

9)

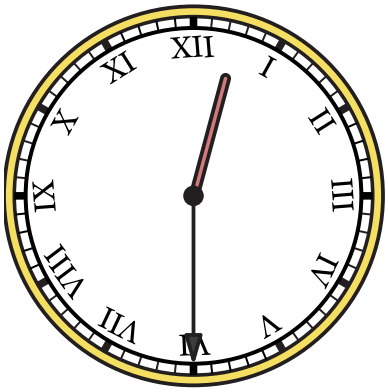

12:30

1-9	89	78	67	56	44	33	22	11	0