Encontrando el valor con bloque de Valor posicional Nombre:

Contar el número total de pequeños bloques.

1) 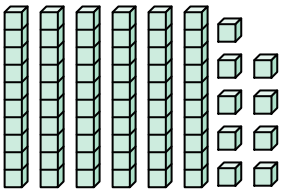

2) 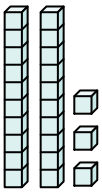

3) 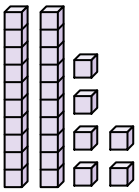

4) 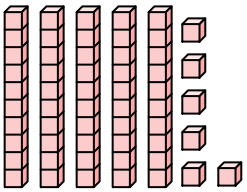

5) 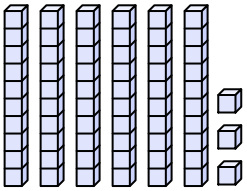

6) 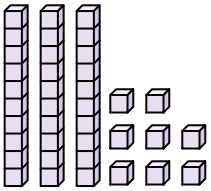

7) 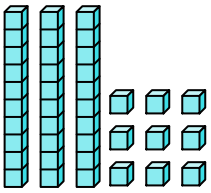

8) 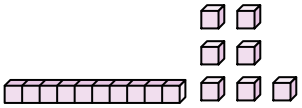

9) 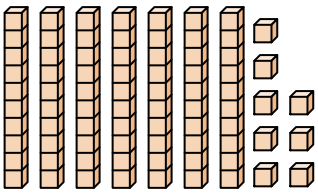

10) 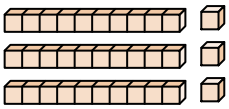

11) 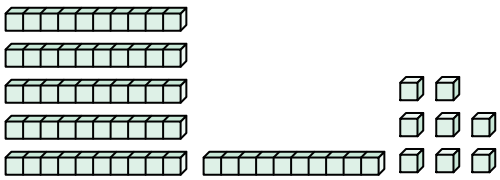

12) 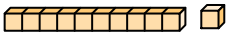

Respuestas

1. _____
2. _____
3. _____
4. _____
5. _____
6. _____
7. _____
8. _____
9. _____
10. _____
11. _____
12. _____

1-10	92	83	75	67	58	50	42	33	25	17
11-12	8	0								

Encontrando el valor con bloque de Valor posicional Nombre: **Clave De Respuestas**

Contar el número total de pequeños bloques.

1) 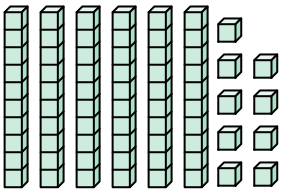

2) 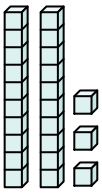

3) 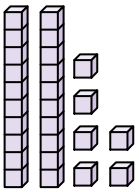

4) 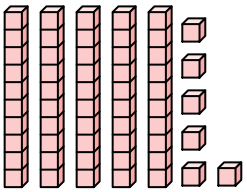

5) 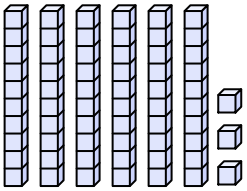

6) 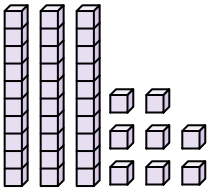

7) 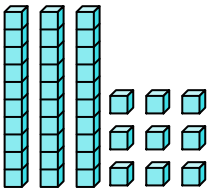

8) 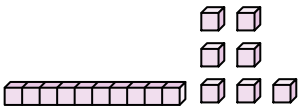

9) 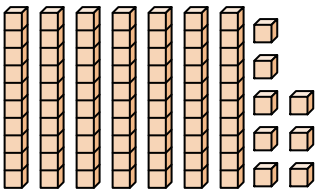

10) 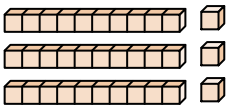

11) 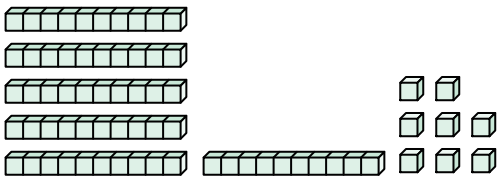

12) 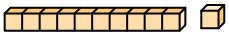

Respuestas

1. **69**
2. **23**
3. **26**
4. **56**
5. **63**
6. **38**
7. **39**
8. **17**
9. **78**
10. **33**
11. **68**
12. **11**

1-10	92	83	75	67	58	50	42	33	25	17
11-12	8	0								

Encontrando el valor con bloque de Valor posicional Nombre:

Contar el número total de pequeños bloques.

23	26	39	17	69
63	56	78	38	33

1)

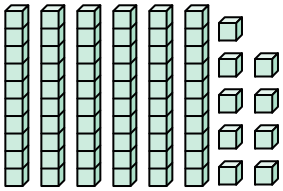

2)

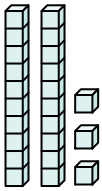

3)

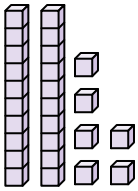

4)

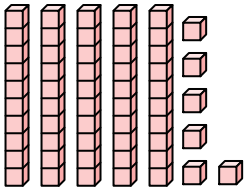

5)

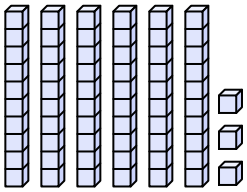

6)

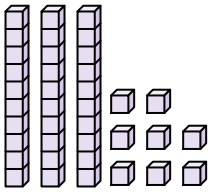

7)

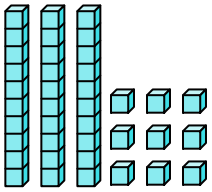

8)

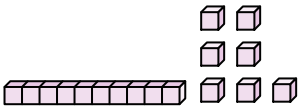

9)

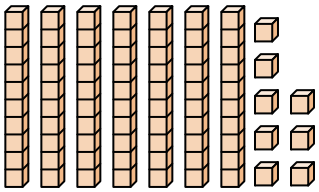

10)

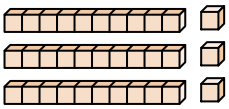

Respuestas

1. _____
2. _____
3. _____
4. _____
5. _____
6. _____
7. _____
8. _____
9. _____
10. _____

1-10	90	80	70	60	50	40	30	20	10	0