Llenando Rectas Numéricas Nombre:

Llenar los espacios vaciós en la recta numérica. Cada recta numérica se incrementa de a 1.

1)

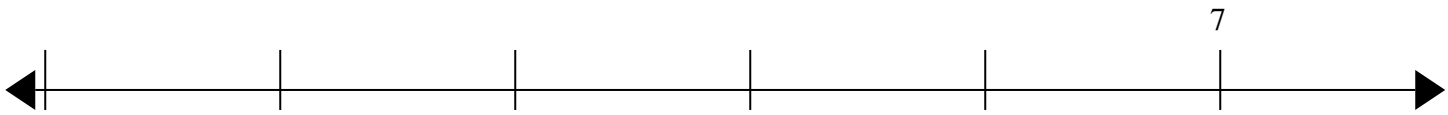

2)

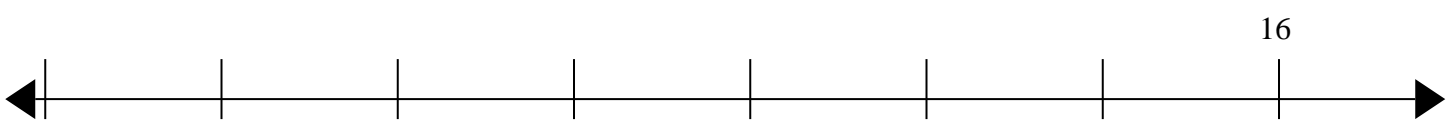

3)

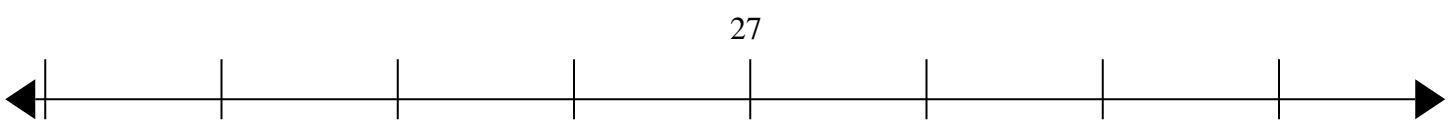

4)

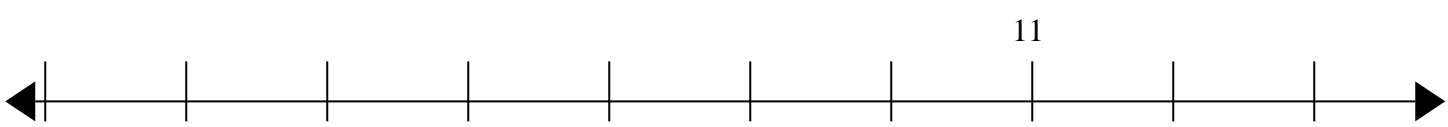

5)

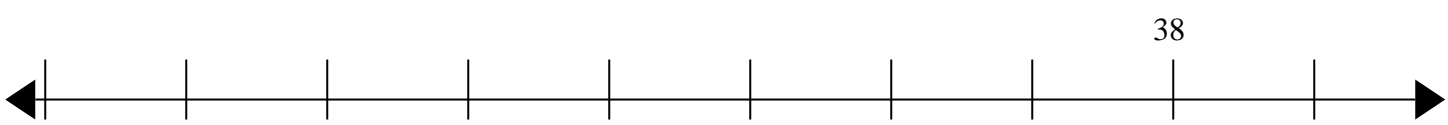

6)

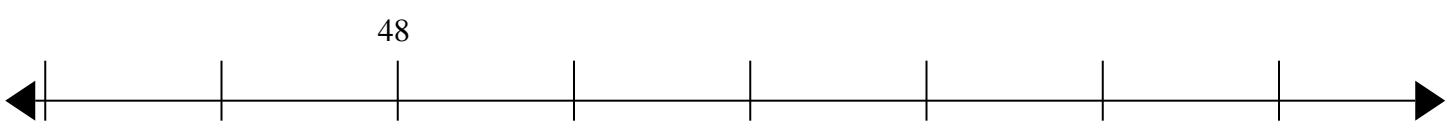

7)

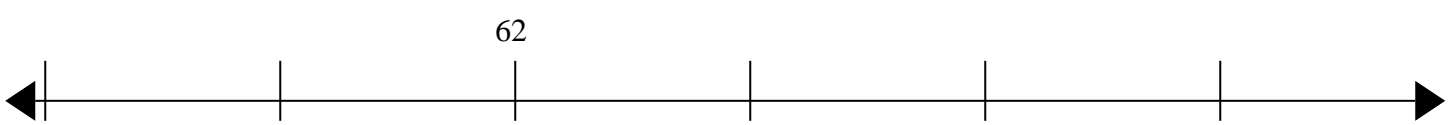

8)

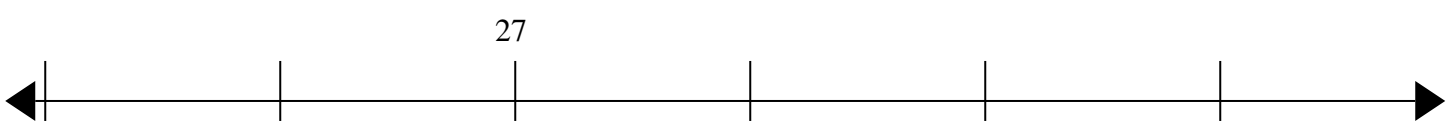

9)

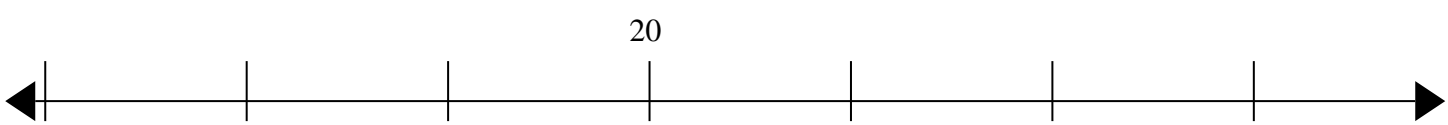

10)

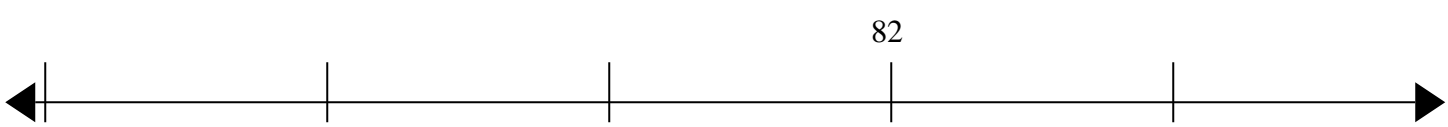

1-10	90	80	70	60	50	40	30	20	10	0

Llenando Rectas Numéricas

Nombre: **Clave De Respuestas**

Llenar los espacios vaciós en la recta numérica. Cada recta numérica se incrementa de a 1.

1) 2 3 4 5 6 7

2) 9 10 11 12 13 14 15 16

3) 23 24 25 26 27 28 29 30

4) 4 5 6 7 8 9 10 11 12 13

5) 30 31 32 33 34 35 36 37 38 39

6) 46 47 48 49 50 51 52 53

7) 60 61 62 63 64 65

8) 25 26 27 28 29 30

9) 17 18 19 20 21 22 23

10) 79 80 81 82 83

1-10	90	80	70	60	50	40	30	20	10	0