Llenando Rectas Numéricas Nombre:

Llenar los espacios vaciós en la recta numérica. Cada recta numérica se incrementa de a 1.

1)

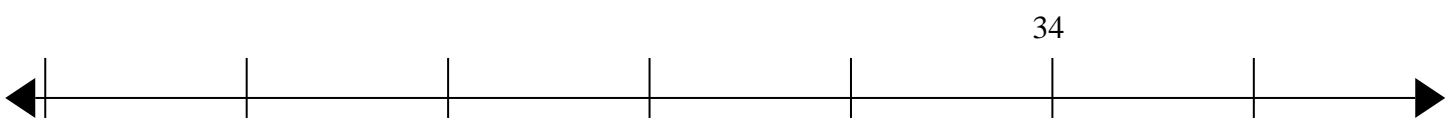

2)

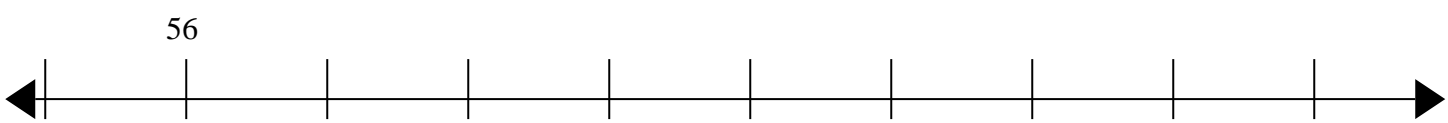

3)

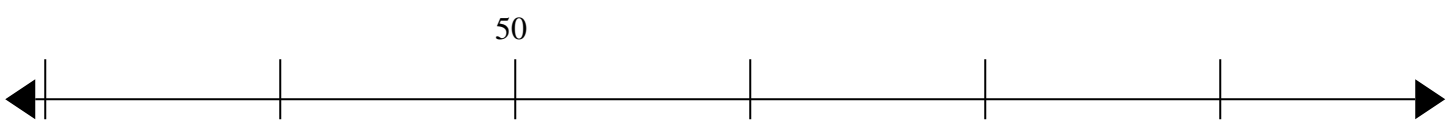

4)

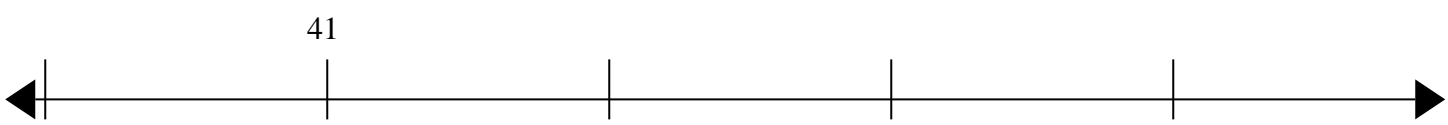

5)

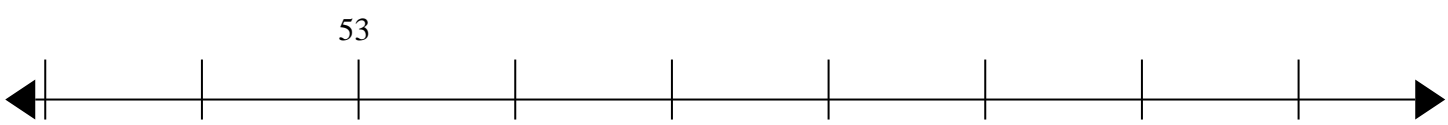

6)

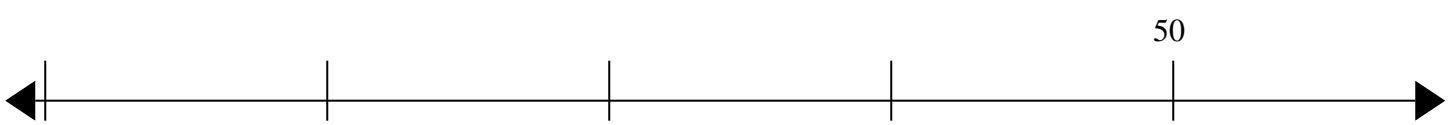

7)

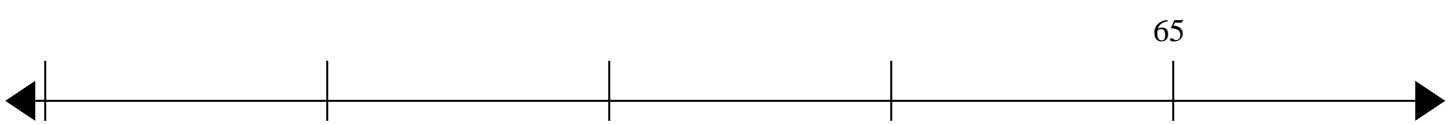

8)

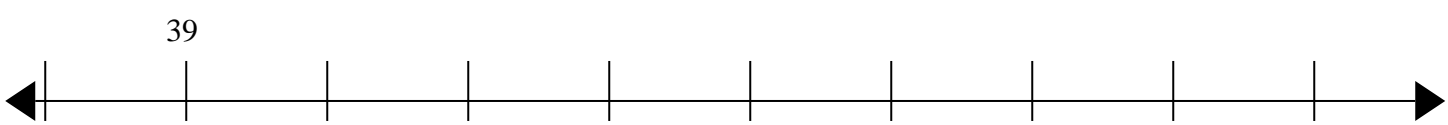

9)

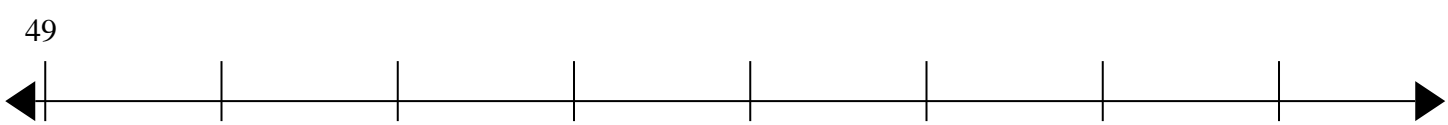

10)

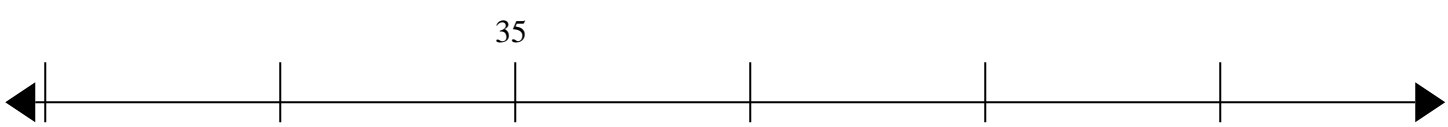

1-10	90	80	70	60	50	40	30	20	10	0

Llenar los espacios vaciós en la recta numérica. Cada recta numérica se incrementa de a 1.

1) 29 30 31 32 33 34 35

2) 55 56 57 58 59 60 61 62 63 64

3) 48 49 50 51 52 53

4) 40 41 42 43 44

5) 51 52 53 54 55 56 57 58 59

6) 46 47 48 49 50

7) 61 62 63 64 65

8) 38 39 40 41 42 43 44 45 46 47

9) 49 50 51 52 53 54 55 56

10) 33 34 35 36 37 38

1-10	90	80	70	60	50	40	30	20	10	0