Llenando Rectas Numéricas Nombre:

Llenar los espacios vaciós en la recta numérica. Cada recta numérica se incrementa de a 1.

1)

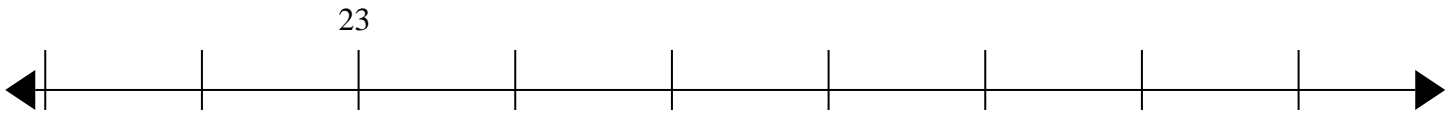

2)

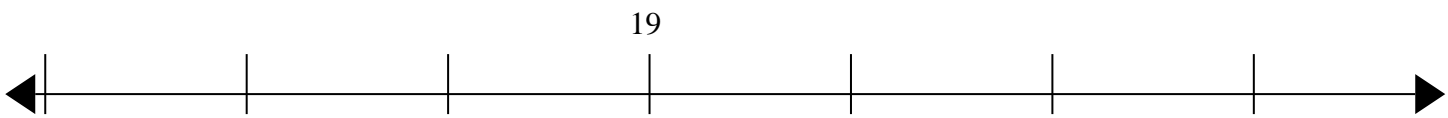

3)

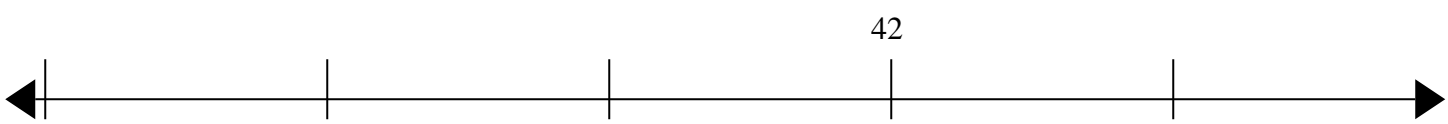

4)

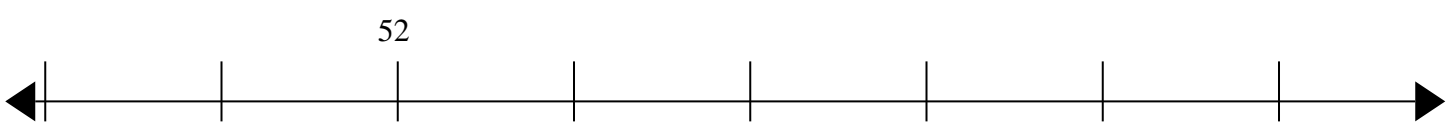

5)

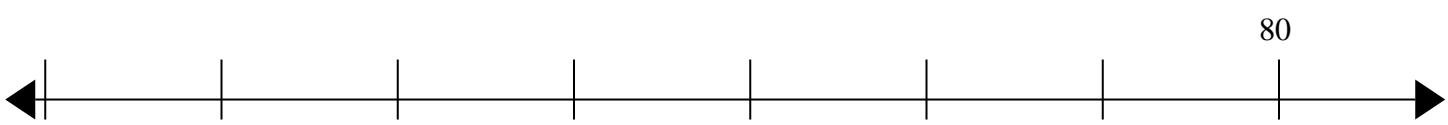

6)

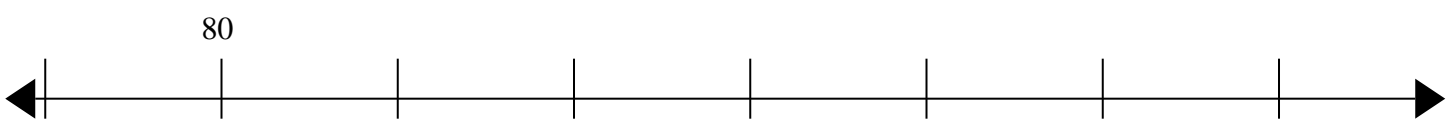

7)

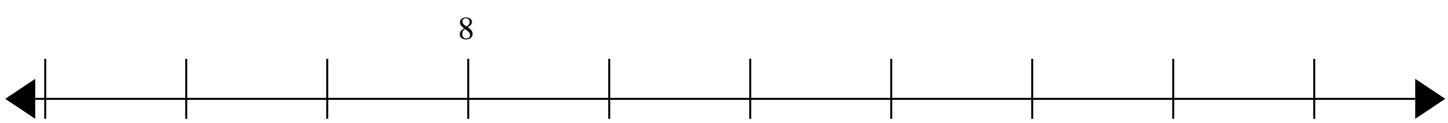

8)

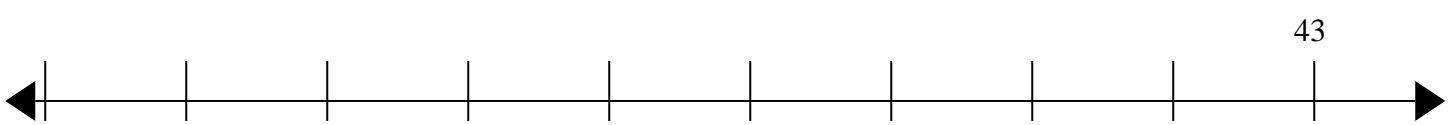

9)

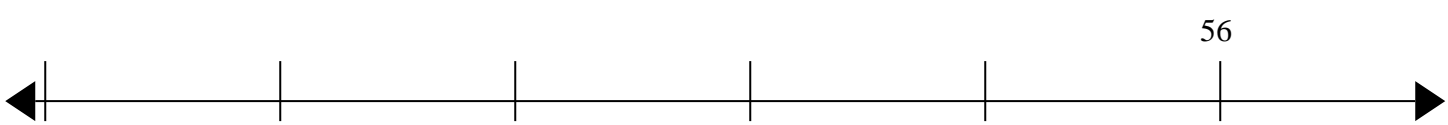

10)

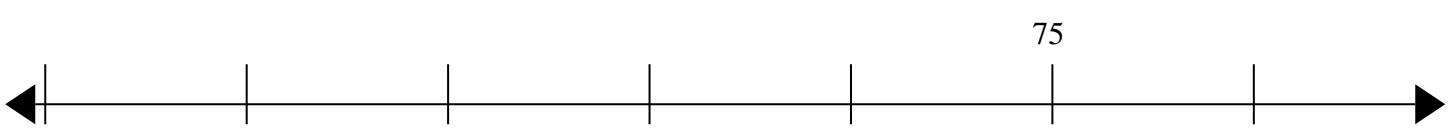

1-10	90	80	70	60	50	40	30	20	10	0

Llenar los espacios vaciós en la recta numérica. Cada recta numérica se incrementa de a 1.

1) 21 22 23 24 25 26 27 28 29

2) 16 17 18 19 20 21 22

3) 39 40 41 42 43

4) 50 51 52 53 54 55 56 57

5) 73 74 75 76 77 78 79 80

6) 79 80 81 82 83 84 85 86

7) 5 6 7 8 9 10 11 12 13 14

8) 34 35 36 37 38 39 40 41 42 43

9) 51 52 53 54 55 56

10) 70 71 72 73 74 75 76

1-10	90	80	70	60	50	40	30	20	10	0