Escribiendo desigualdades desde una recta númerica Nombre:

Escribe una inigualdad para expresar la línea de número.

Ej) -150 -145 -140 -135 -130 -125 -120 -115 -110 -105 -100 -95 -90

X

1) -130 -125 -120 -115 -110 -105 -100 -95 -90 -85 -80 -75 -70 -65

X

2) -130 -120 -110 -100 -90 -80 -70 -60 -50 -40 -30 -20 -10

X

3) 20 25 30 35 40 45 50 55 60 65 70

X

4) -35 -30 -25 -20 -15 -10 -5 0 5 10 15 20 25

X

5) 70 80 90 100 110 120 130 140 150 160 170 180 190 200

X

6) -75 -70 -65 -60 -55 -50 -45 -40 -35 -30 -25 -20 -15 -10

X

7) -15 -14 -13 -12 -11 -10 -9 -8 -7 -6 -5 -4 -3 -2

X

8) 25 30 35 40 45 50 55 60 65 70 75 80 85 90

X

9) 50 60 70 80 90 100 110 120 130 140 150 160 170 180

X

10) -50 -45 -40 -35 -30 -25 -20 -15 -10 -5 0 5 10 15

X

11) -70 -60 -50 -40 -30 -20 -10 0 10 20 30

X

12) -230 -220 -210 -200 -190 -180 -170 -160 -150 -140 -130 -120 -110

X

13) 4 5 6 7 8 9 10 11 12 13 14

X

Respuestas

Ej. $X \leq -125$

1. _____
2. _____
3. _____
4. _____
5. _____
6. _____
7. _____
8. _____
9. _____
10. _____
11. _____
12. _____
13. _____

1-10	92	85	77	69	62	54	46	38	31	23
11-13	15	8	0							

Escribiendo desigualdades desde una recta númerica Nombre: **Clave De Respuestas**

Escribe una inigualdad para expresar la línea de número.

Ej)

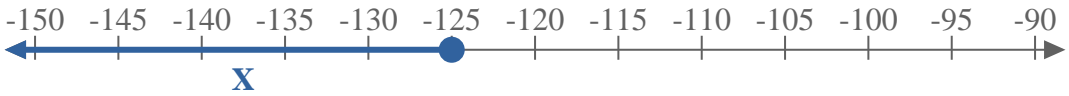

1)

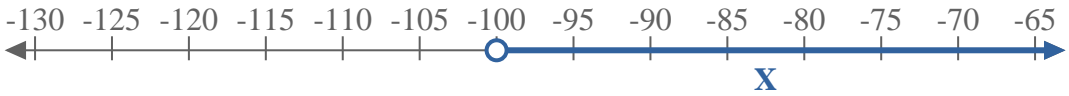

2)

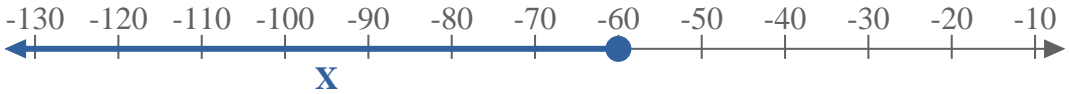

3)

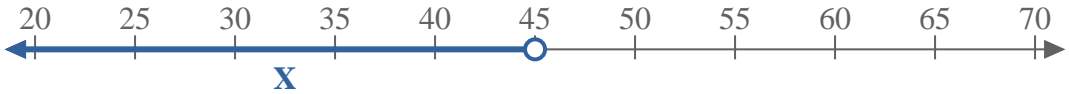

4)

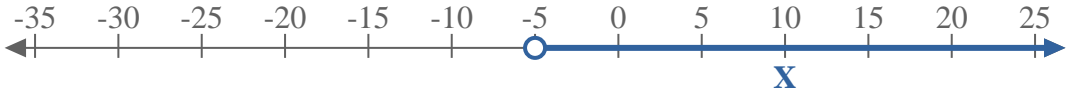

5)

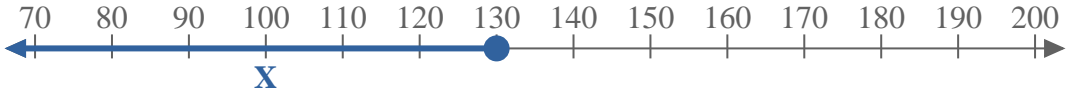

6)

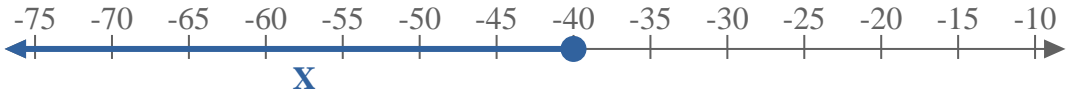

7)

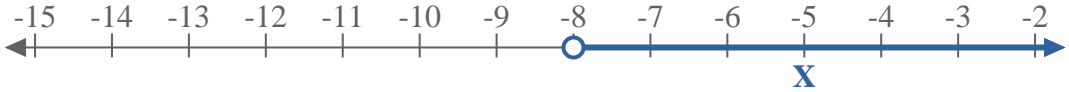

8)

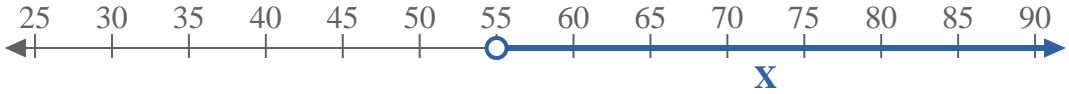

9)

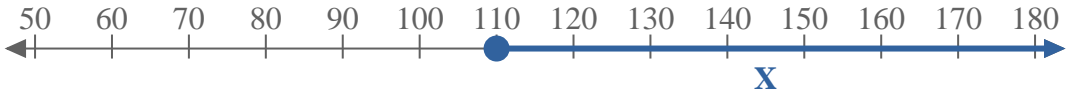

10)

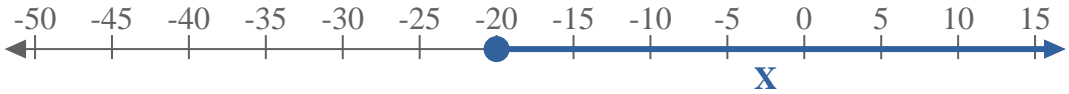

11)

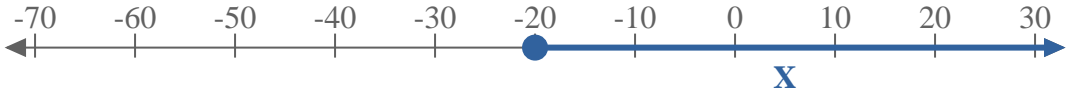

12)

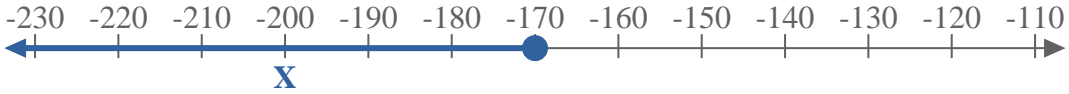

13)

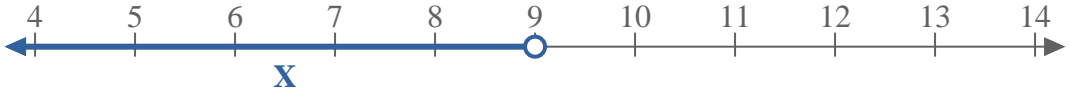

Respuestas

Ej.	$X \leq -125$
1.	$X > -100$
2.	$X \leq -60$
3.	$X < 45$
4.	$X > -5$
5.	$X \leq 130$
6.	$X \leq -40$
7.	$X > -8$
8.	$X > 55$
9.	$X \geq 110$
10.	$X \geq -20$
11.	$X \geq -20$
12.	$X \leq -170$
13.	$X < 9$

1-10	92	85	77	69	62	54	46	38	31	23
11-13	15	8	0							